HWA CHONG INSTITUTION
JC2 Preliminary Examinations
Higher 2

CANDIDATE NAME		**CT GROUP**	
CENTRE NUMBER		**INDEX NUMBER**	

GEOGRAPHY 9730/01

Paper 1 Physical Geography **31 August 2015**

INSERT **3 hours**

READ THESE INSTRUCTIONS FIRST

This Insert contains all the figures referred to in the questions.

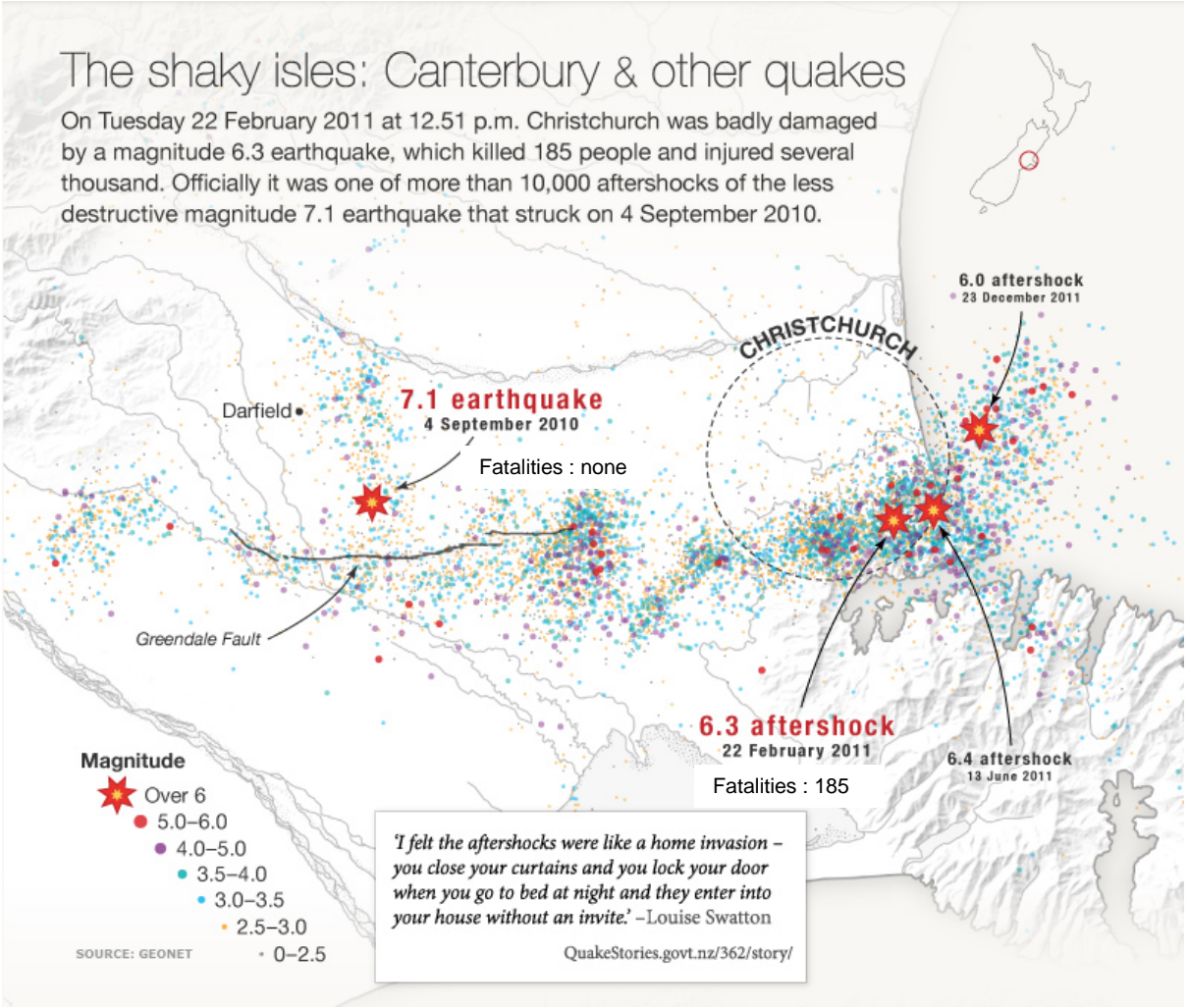

Fig. 1A for Question 1

The 2010-2011 earthquakes in New Zealand

Source : http://www.mch.govt.nz/perspectives/earthquakes/

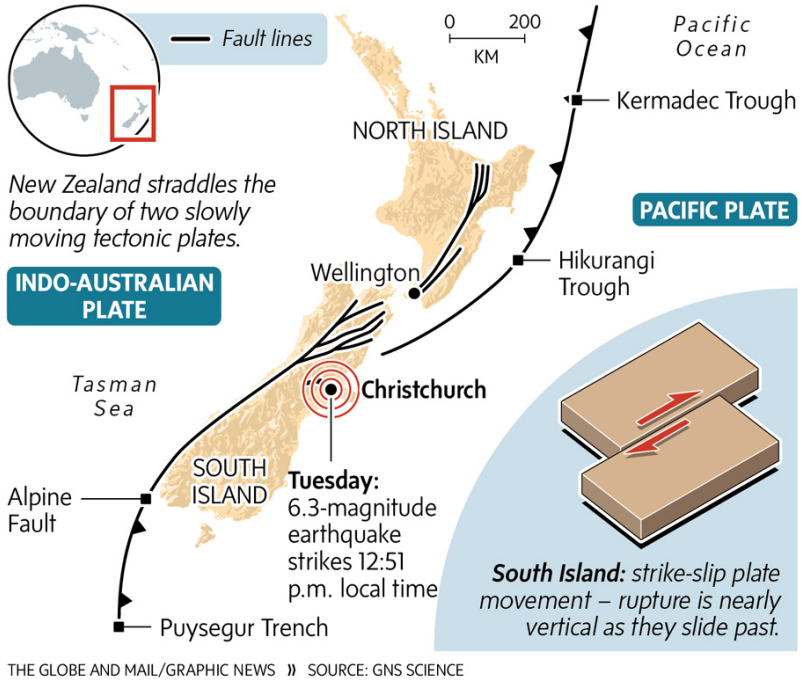

Fig. 1B for Question 1

Plate boundary in New Zealand and location of Christchurch

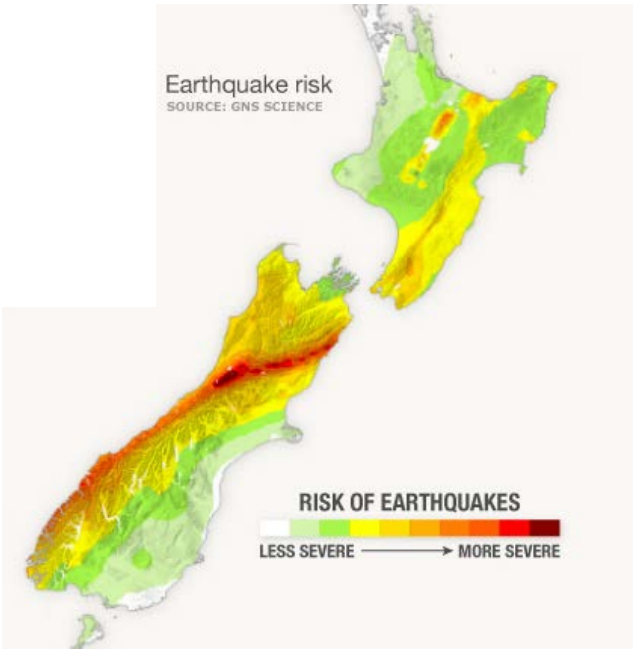

Fig. 1C for Question 1

Maps showing active faults and earthquake risk in New Zealand

Source : http://www.mch.govt.nz/perspectives/earthquakes/

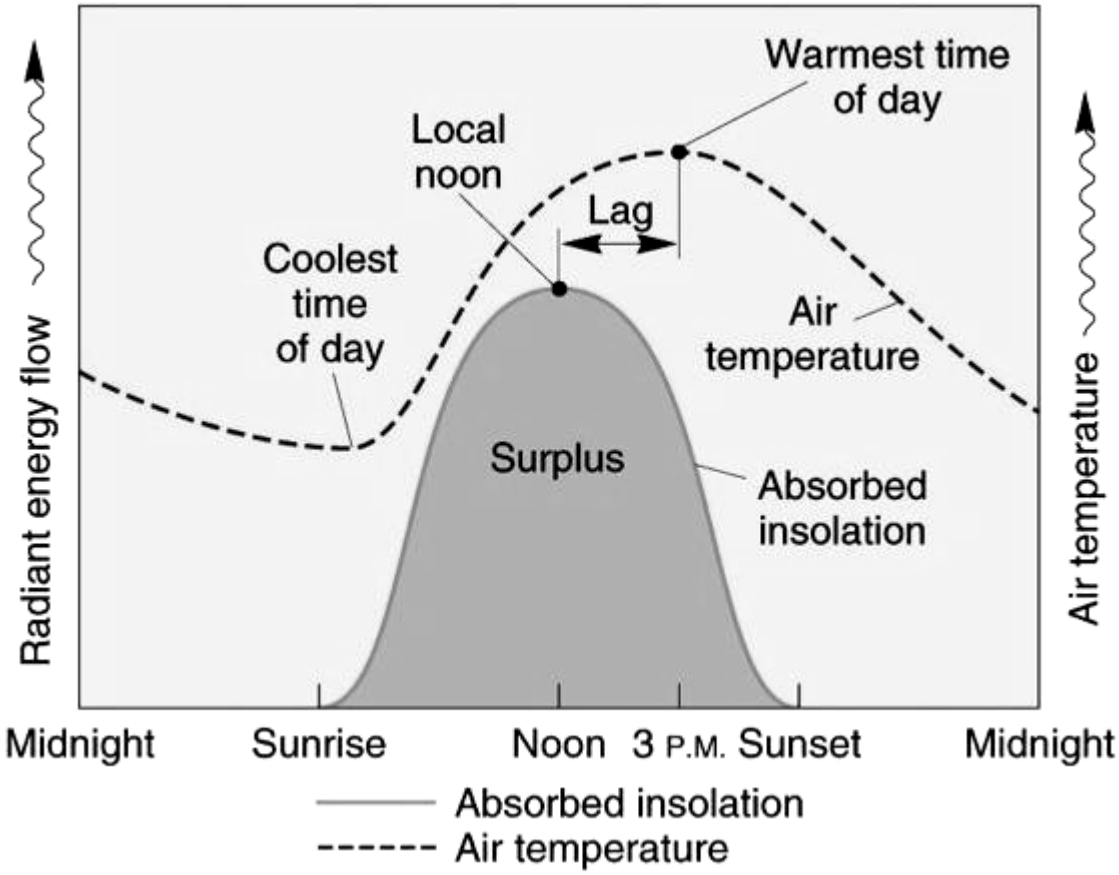

Fig. 2 for Question 2

Variations and temperature and insolation levels in one day

Source : www.studyblue.com

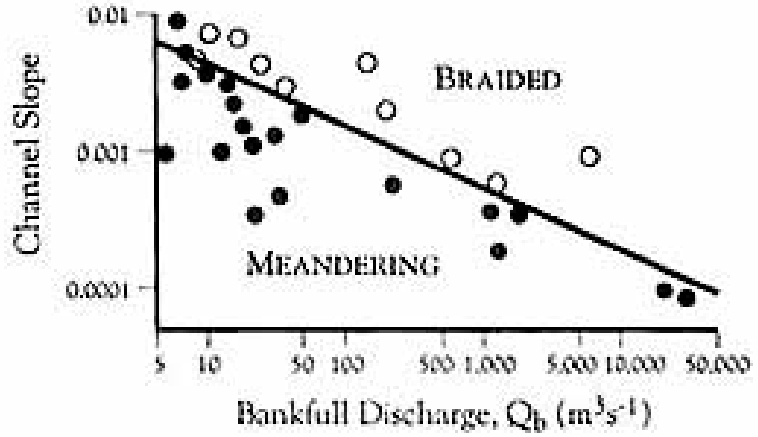

Fig. 3A for Question 3

Relationship between channel slope and bankfull discharge

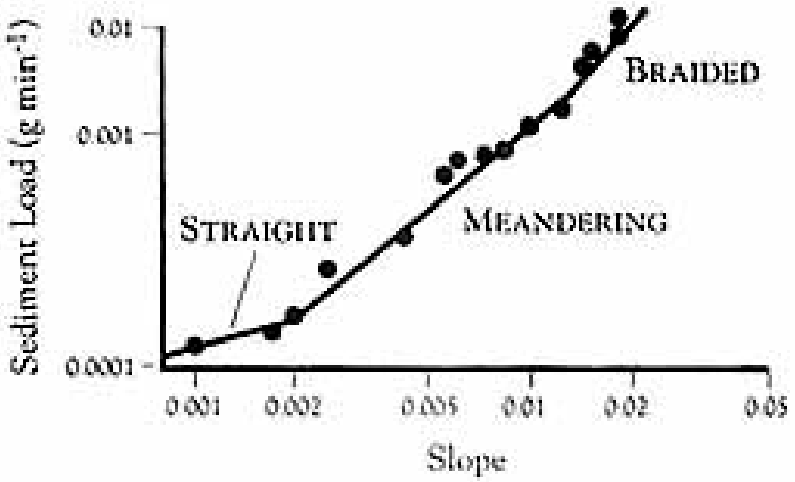

Fig. 3B for Question 3

Relationship between sediment load and slope

Source : www.ucpress.edu

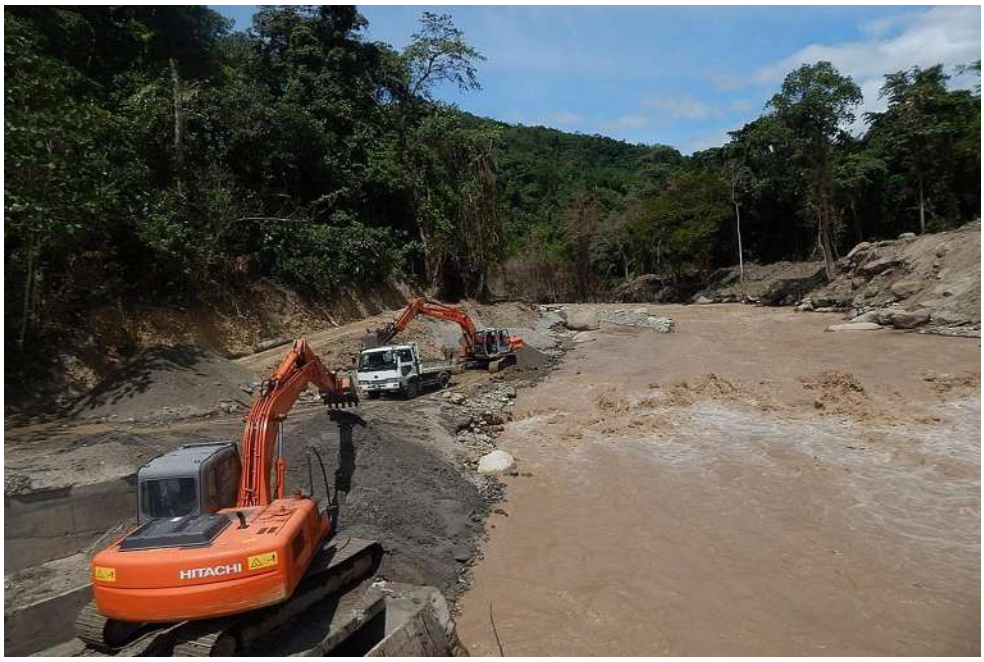

Fig. 4 for Question 4

Heavily silted river in Sabah, East Malaysia

Sabah river chokes on mudflow

Workers clearing the silt after heavy mudflow into a water intake point in Sabah's Sungai Liwagu forced it to shut down. Heavy mudflows from Mount Kinabalu continue to torment villagers, two months after an earthquake that killed 18 people on 5th June 2015. The mudflows, responsible for flash floods and mudslides, are also choking rivers in the Malaysian state.