Class	Adm No

Candidate Name: _____

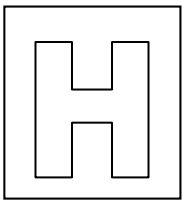

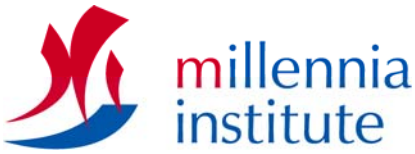

2018 Preliminary Examinations
Pre-University 3

H2 CHEMISTRY **9729/01**

Paper 1 Multiple Choice **21 Sept 2018**

1 hour

Additional materials: Multiple Choice Answer Sheet
Data Booklet

READ THESE INSTRUCTIONS FIRST

Do not turn over this question paper until you are told to do so
Write in soft pencil.
Do not use staples, paper clips, glue or correction fluid.
Write your name, class and admission number in the spaces provided at the top of this page and on the Multiple Choice Answer Sheet provided.

There are **thirty** questions on this paper. Answer **ALL** questions. For each question there are four possible answers **A**, **B**, **C** and **D**.
Choose the **one** you consider correct and record your choice in **soft pencil** on the Multiple Choice Answer Sheet provided.

Read the instructions on the Multiple Choice Answer Sheet very carefully.

Each correct answer will score one mark. A mark will not be deducted for a wrong answer.
Any rough working should be done in this question paper.
The use of an approved scientific calculator is expected, where appropriate.

FOR EXAMINER'S USE	
TOTAL (30 marks)	

This question paper consists of **11** printed pages and **1** blank page.

1 *Use of the Data Booklet is relevant to this question.*

Which sample of gas below contains the same number of particles as 19.0 g of fluorine gas?

1 2.0 g of helium gas
2 10.1 g of neon gas
3 17.0 g of ammonia gas

A 1 only
B 3 only
C 1 and 2 only
D 1, 2 and 3

2 Arsenic in the form of arsenic trioxide, As_2O_3, was used in the past as rat poison. To test for the presence of As_2O_3, 1.0 g sample containing some As_2O_3 is dissolved and excess H_2S is then added to the solution. 0.492 g of As_2S_3 is precipitated as a result. The equation for the reaction is given below:

$$As_2O_3 + 3H_2S \longrightarrow As_2S_3 + 3H_2O$$

What is the percentage by mass of arsenic in the original sample?

A 15.9%
B 29.0%
C 39.5%
D 86.5%

3 *Use of the Data Booklet is relevant to this question.*

Tin(II) ions can be used as a reducing agent. What volume of 0.025 mol dm^{-3} of tin(II) ions is needed to completely reduce 5×10^{-4} mol of potassium manganate(VII)?

A 8.00 cm^3
B 16.0 cm^3
C 25.0 cm^3
D 50.0 cm^3

4

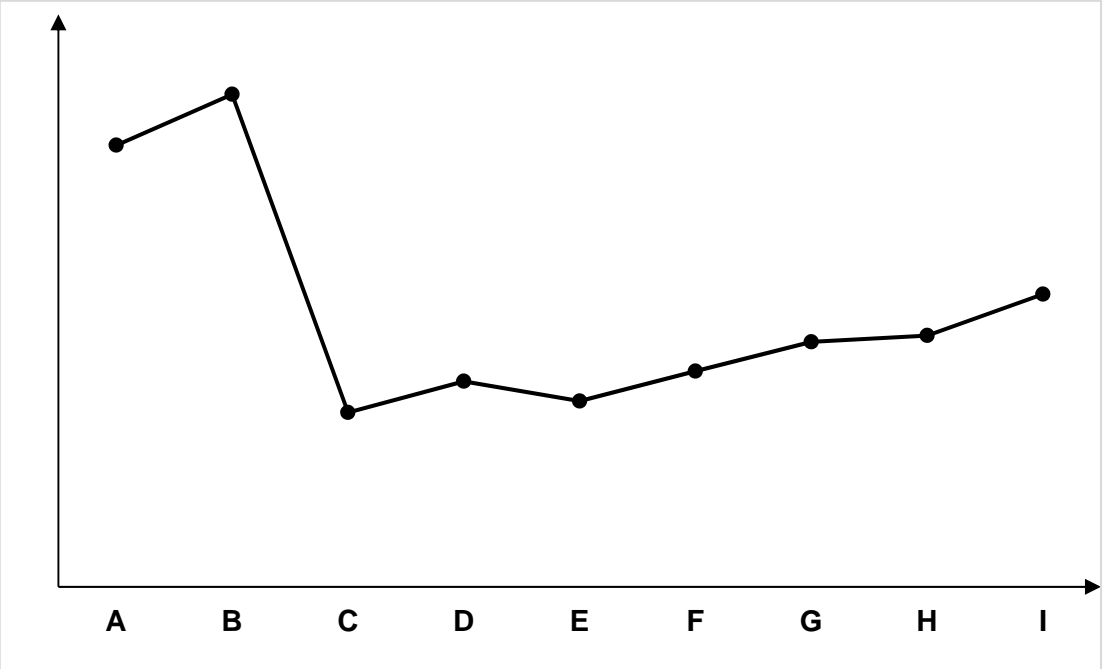

The graph below shows the 3rd ionisation energies of elements **A** to **I**, which are consecutive elements with atomic number less than 20.

Third ionisation energy

Which of the following statements is correct?

A The 3rd ionisation energy of **B** is the highest as it is the removal of an inner shell electron.

B Element **A** is a noble gas.

C Element **E** has a lower 3rd ionisation energy than element **D** because of inter-electronic repulsion from the paired 2p electrons.

D Element **G** has a higher 3rd ionisation energy than element **F** because of higher shielding effect.

5 A sample of $^{9}Be2^{+}$ ions are passed through some charged electrical plates. The angle of deflection of the $^{9}Be2^{+}$ ions is 12.0°.

Another sample of doubly charged **X** ions are also passed through the same electrical plates and deflected at an angle of -6.75°. What is the mass number of **X**?

A 4

B 8

C 10

D 16

6 Which of the following statements is true about graphite and diamond?

1 Only covalent bonds are present in the structures for both graphite and diamond.

2 The bond angle about the C-C-C is 109.5° for both graphite and diamond.

3 C-C covalent bonds in diamond are longer than the C-C covalent bonds in graphite

A 1 only

B 3 only

C 1 and 2 only

D 1 and 3 only

7 In which set of species do all three compounds have the same shape?

A CO_2, NO_2, SO_2

B BF_3, $AlCl_3$, PBr_3

C CH_4, SiH_4, GeH_4

D BeF_2, CO_2, H_2S

8 2.90 g of potassium fluoride was dissolved in 100 g of water. The temperature rise measured was 5.1°C. If the enthalpy change of hydration of K^+ and F^- are -320 kJ mol^{-1} and -524 kJ mol^{-1} respectively, what is the lattice energy of potassium fluoride?
Assume that specific heat capacity of water is 4.2 J g^{-1} K^{-1}.

A - 801 kJ mol^{-1} **B** - 887 kJ mol^{-1} **C** + 801 kJ mol^{--1} **D** + 887 kJ mol^{-1}

9 Which of the following reactions has a positive entropy change?

A $2SO_2(g) + O_2(g) \longrightarrow 2SO_3(g)$

B $CO_2(g) + C(s) \longrightarrow 2CO(g)$

C $Fe(s) + S(s) \longrightarrow FeS(s)$

D $C_2H_4(g) + H_2(g) \longrightarrow C_2H_6(g)$

10 At room temperature and pressure, which of the following gases has the greatest deviation from ideal gas behaviour?

A helium
B sulfur dioxide
C carbon dioxide
D methane

11 Which of the following is a conjugate acid-base pair?

A CO_2/CO_3^{2-}
B $HCl/NaOH$
C H_2O/OH^-
D H_2SO_4/SO_4^{2-}

12 **X**, **Y** and **Z** react together to give some products as shown.

$$\mathbf{X} + \mathbf{Y} + \mathbf{Z} \longrightarrow \text{products}$$

The rate equation of the reaction above can be written as rate = k[**X**][**Y**].

Which of the following graphs is correct of the reaction above?

A

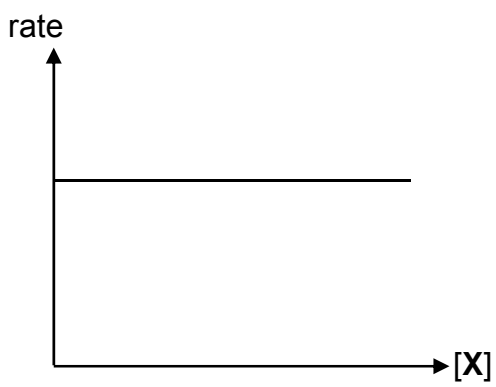

B

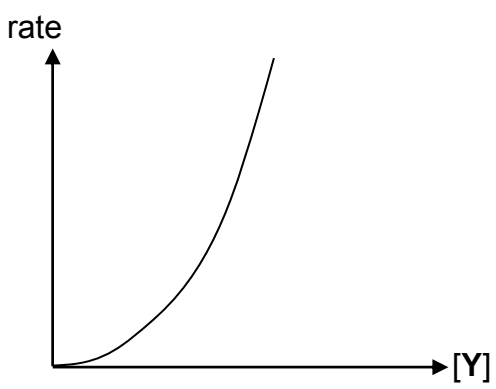

C

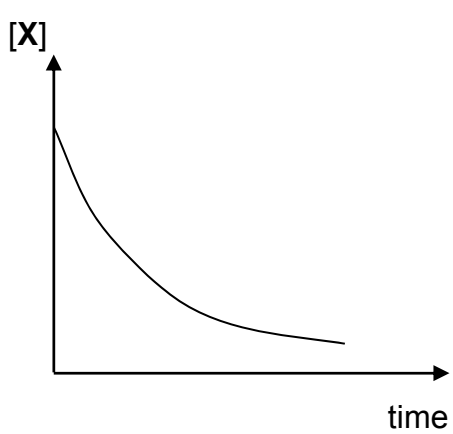

D

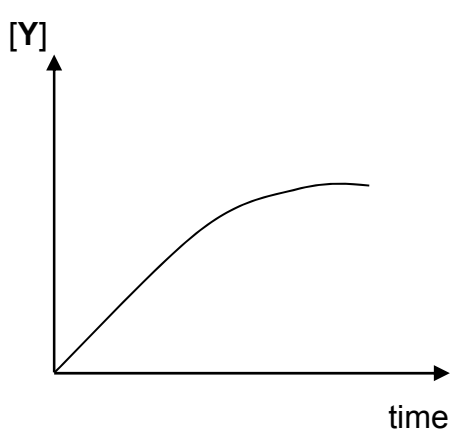

13 Which of the following statements is true about enzymes?

1 Enzymes lose their catalytic properties at high temperatures.

2 They are specific towards particular substrates.

3 They help to break down larger molecules into smaller ones.

A 1 and 2 only

B 2 and 3 only

C 1 only

D 3 only

14 Consider the following reaction:

$$CO(g) + 2H_2(g) \rightleftharpoons CH_3OH(g) \qquad \Delta H = -92\ kJ\ mol^{-1}$$

Which of the following statements is correct about the above reaction?

A The equilibrium constant increases as a catalyst is added.

B When more hydrogen gas is added to the system, the equilibrium position shifts left.

C When temperature increases, the yield of the product increases.

D When pressure increases, the yield of the product increases.

15 A mixture of powdered coal and steam at a pressure of 1 atm and a temperature of 1300 °C was allowed to reach equilibrium as shown in the equation below.

$$H_2O(g) + C(s) \rightleftharpoons H_2(g) + CO(g)$$

It was found that the total pressure had increased to 1.9 atm but the remaining steam had a partial pressure of only 0.1 atm.

Which of the following shows the partial pressure of carbon monoxide and the value of K_p for this equilibrium?

	Partial pressure of CO / atm	K_p
A	0.9	8.1
B	0.9	32.4
C	1.8	8.1
D	1.8	32.4

16 Sparingly soluble Ag_2SO_4 dissociates in aqueous solution according to the following equation.

$$Ag_2SO_4(s) \rightleftharpoons 2Ag^+(aq) + SO_4^{2-}(aq)$$

Given that the solubility product of Ag_2SO_4 is ***S***, what is the concentration of $[Ag^+]$ in a saturated solution of Ag_2SO_4?

A $\left(\frac{S}{4}\right)^{\frac{1}{3}}$

B $\sqrt{S}$

C $\left(\frac{S}{2}\right)^{\frac{1}{3}}$

D $(2S)^{\frac{1}{3}}$

17 Which of the following statements is true about aluminium chloride?

1 It forms an acidic solution in water.

2 It conducts electricity in the solid state.

3 It can dimerise through dative bonding.

A **3** only

B **1** and **2** only

C **1** and **3** only

D **1**, **2** and **3**

18 Group 2 nitrates decompose in this manner: $\mathbf{M}(NO_3)_2 \longrightarrow \mathbf{M}O(s) + 2NO_2(g) + ½O_2(g)$ and require more energy for decomposition down the group. Which factor best explains this trend?

A electronegativity of group 2 metals

B stability of group 2 oxides

C ionic radii of group 2 metal ions

D lattice energy of group 2 nitrates

19 *The use of Data Booklet is relevant to this question.*

What will be observed when a few drops of acidified aqueous hydrogen peroxide are added to an excess of aqueous potassium iodide?

A The solution remains colourless and no effervescence occurs.
B The solution turns brown and no effervescence occurs.
C The solution remains colourless and effervescence occurs.
D The solution turns brown and effervescence occurs.

20 *Use of the Data Booklet is relevant to this question.*

A solution of tin(II) ions is mixed with dichromate(VI) ions. A green solution was observed. What is the standard cell potential of the reaction?

A -1.18V
B -1.48V
C 1.18V
D 1.48V

21 American pennies are made of copper-coated zinc. Each penny is coated with 0.0625 g of copper metal. How much time is needed to plate one uncoated zinc penny when the penny is placed in a 0.5 mol dm^{-3} solution of $CuSO_4$ with a current of 0.25 A?

A 380 seconds
B 760 seconds
C 380 hours
D 760 hours

22 Which of the following cannot act as a ligand to form complexes?

A H_2O
B OH^-
C AlH_3
D HCl

23

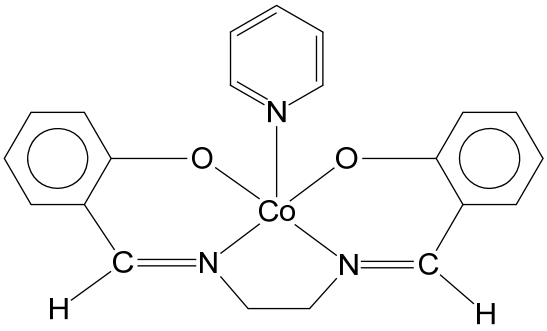

The following cobalt complex is known to be the functional model for biological oxygen carrier.

What is the electronic configuration of the cobalt cation in the above complex?

A $[Ar]3d^4$ **B** $[Ar]3d^7$ **C** $[Ar]3d^5 4s^2$ **D** $[Ar]3d^7 4s^2$

24 A solution containing copper(II) sulfate was subjected to a few chemicals as shown in the reaction scheme below.

$$CuSO_4 \xrightarrow[\text{excess } NH_3(aq)]{\mathbf{I}} \mathbf{P} \xrightarrow[KCN(aq)]{\mathbf{II}} [Cu(CN)_6]^{4-}$$

Which of the following statements are correct about the reaction scheme?

1 CN^- is a stronger ligand than NH_3.

2 The copper in $CuSO_4$ is reduced.

3 Ligand exchange took place in both steps **I** and **II**.

A 1 only **B** 3 only

C 1 and 2 only **D** 1 and 3 only

25 What is the number of non-cyclic constitutional isomers that can be exhibited by $C_3H_4Br_2$?

A 2 **B** 3 **C** 4 **D** 5

26 Which of the following is a propagation step in the reaction of ethane with bromine in the presence of ultraviolet light?

A $CH_2BrCH_2\bullet + Br_2 \longrightarrow CH_2BrCH_2Br + Br\bullet$

B $\bullet CHBrCH_3 + HBr \longrightarrow \bullet CBr_2CH_3 + H_2$

C $CH_3CH_2\bullet + \bullet Br \longrightarrow CH_3CH_2Br$

D $CH_3CH_3 + Br\bullet \longrightarrow CH_3CH_2Br + H\bullet$

27

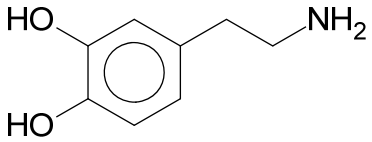

Dopamine is a neurotransmitter that is involved in addiction.

Dopamine

Which of the following statements is true about dopamine?

1 It will react with hot sodium hydroxide to produce ammonia.

2 One mole of dopamine will react with excess Na(s) to produce 2 moles of $H_2(g)$.

3 It can decolourise aqueous bromine.

A 2 only

B 3 only

C 1 and 2 only

D 2 and 3 only

28 Which of the following will give a positive reaction with both Tollens' reagent and aqueous alkaline iodine?

A

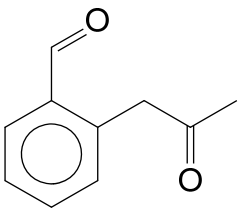

B

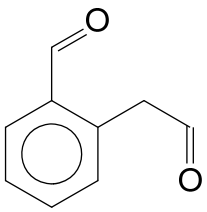

C

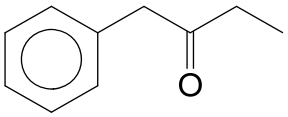

D

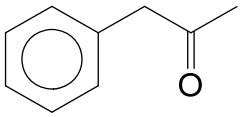

29 Phenol is weakly acidic and has a pK_a of 9.95. Which of the following substances, in the presence of water, has a higher pK_a than phenol?

A chloroethanoic acid
B ethanoyl chloride
C 4-chlorophenol
D ethanol

30 The following fragments were obtained when a polypeptide is hydrolysed.

phe-ser
ala-ala
ser-phe-gly
lys-asp
ala-lys
gly-ala

Given that the polypeptide chain is known to have 8 amino acids residues, which of the following could be the polypeptide?

A ser-phe-ala-ala-gly-ser-lys-asp
B phe-ser-phe-gly-ala-ala-lys-asp
C phe-ser-ala-gly-ala-ala-lys-asp
D ser-phe-phe-gly-ala-ala-lys-asp

END OF PAPER

BLANK PAGE