HWA CHONG INSTITUTION
JC2 Preliminary Examinations
Higher 2

CANDIDATE NAME		**CT GROUP**	
CENTRE NUMBER		**INDEX NUMBER**	

GEOGRAPHY 9730/02

Paper 2 Human Geography **3 September 2015**

INSERT **3 hours**

READ THESE INSTRUCTIONS FIRST

This Insert contains all the figures referred to in the questions.

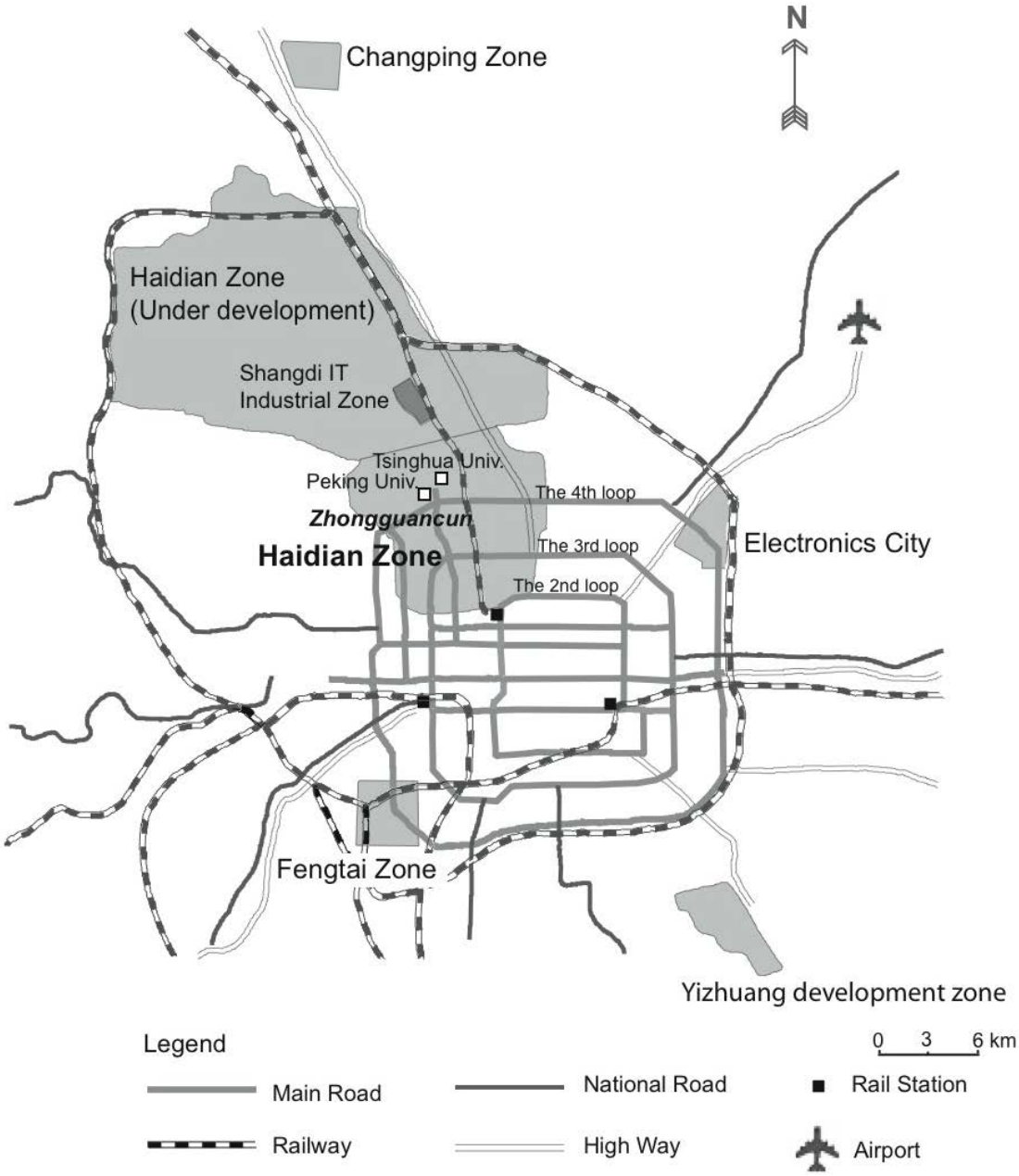

Fig. 1 for Question 1

Layout of Zhongguancun Science Park (Z Park) in northwest Beijing

Source: http://japanfocus.org/data/figure%201%201.jpg

[Turn over

Fig. 2 for Question 2
Total Fertility rates in selected states in India, 2012

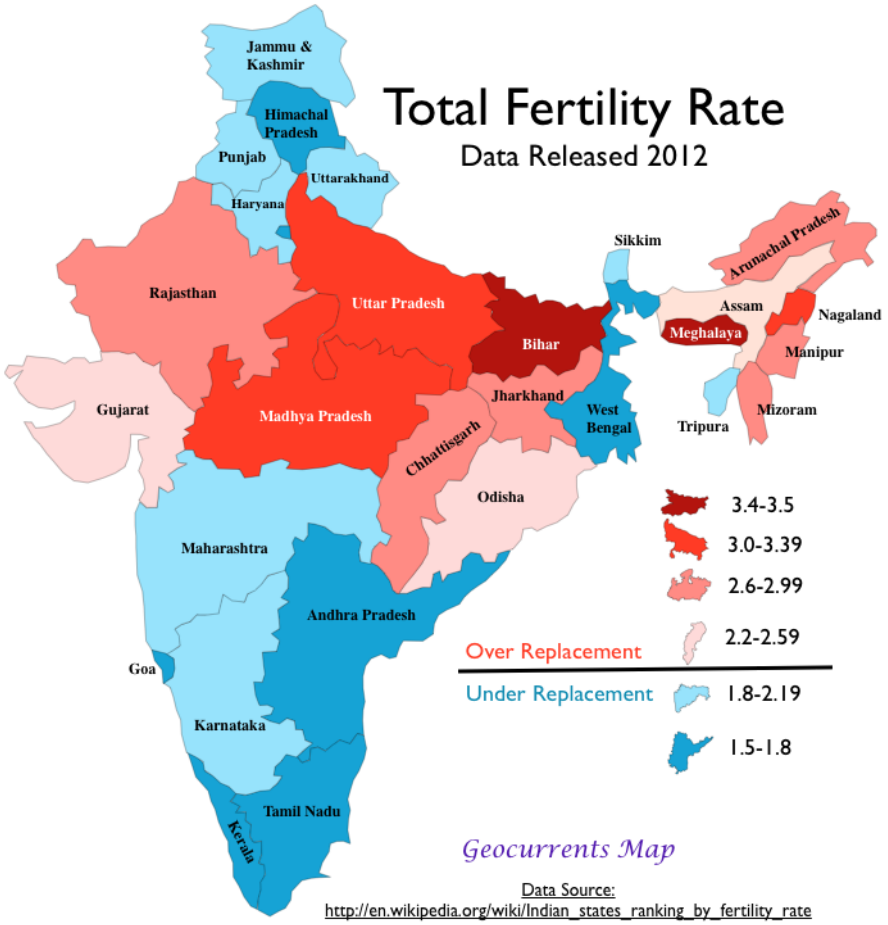

1	Chandigarh	1.3
2	Goa	1.5
3	Tamil Nadu	1.7
3	Kerala	1.7
3	Andhra Pradesh	1.7
3	West Bengal	1.7
3	Himachal Pradesh	1.7
3	Delhi	1.7
3	Punjab	1.8
4	Maharashtra	1.8
4	Sikkim	1.8
4	Karnataka	1.8
4	Jammu and Kashmir	1.8
5	Tripura	2.0
6	Haryana	2.1
6	Uttarakhand	2.1
7	Orisa	2.2
8	Assam	2.3
8	Gujarat	2.3
-	**INDIA**	**2.4**
9	Manipur	2.6
9	Chattisgarh	2.6
10	Mizoram	2.7
11	Arunachal Pradesh	2.8
11	Jharkhand	2.8
12	Rajasthan	2.9
13	Madhya Pradesh	3.0
14	Uttar Pradesh	3.3
14	Nagaland	3.3
15	Bihar	3.5
15	Meghalaya	3.5

[Turn over

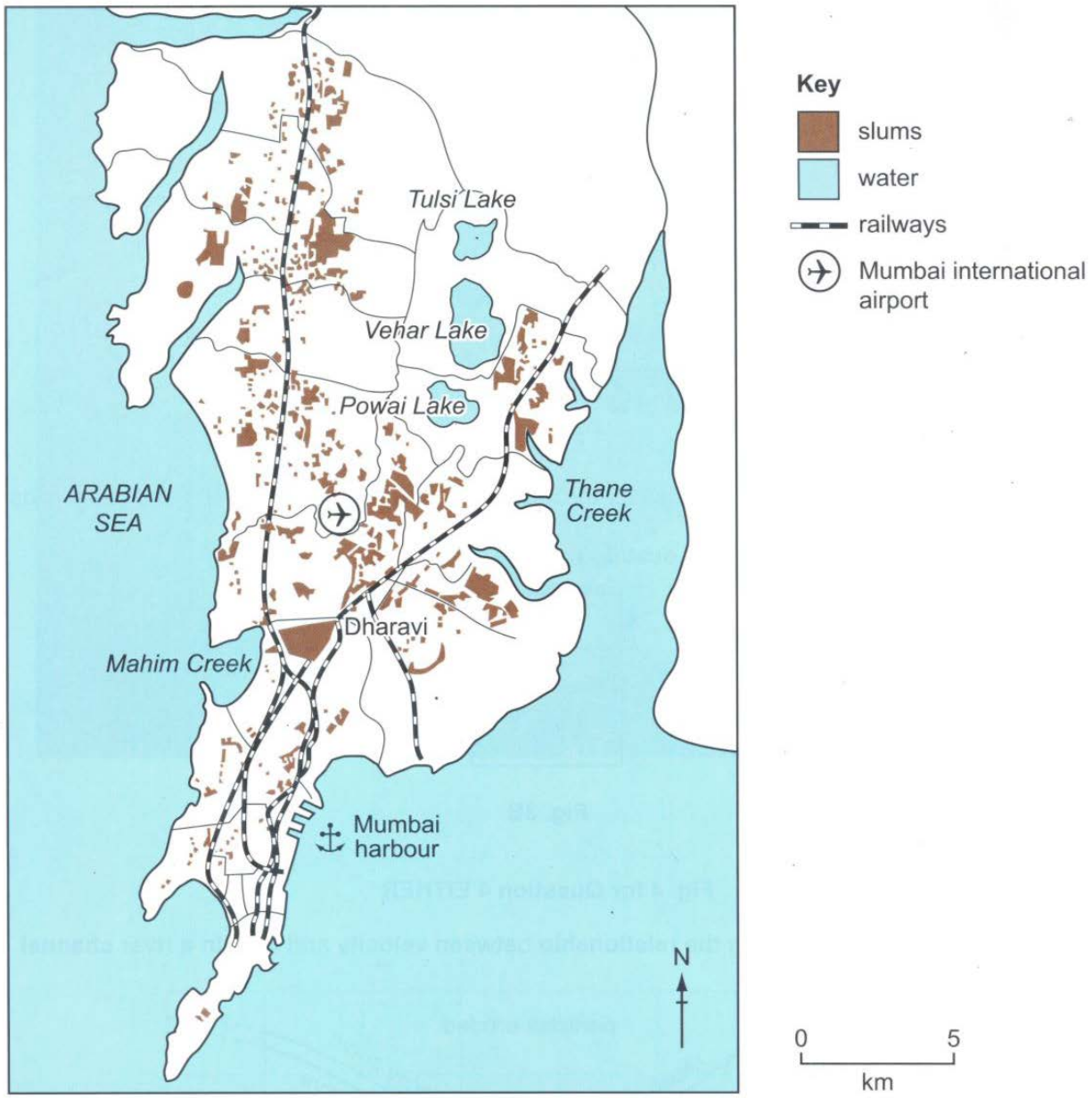

Fig. 3A for Question 3

The distribution of slums in Greater Mumbai, India, in 2008

[Turn over

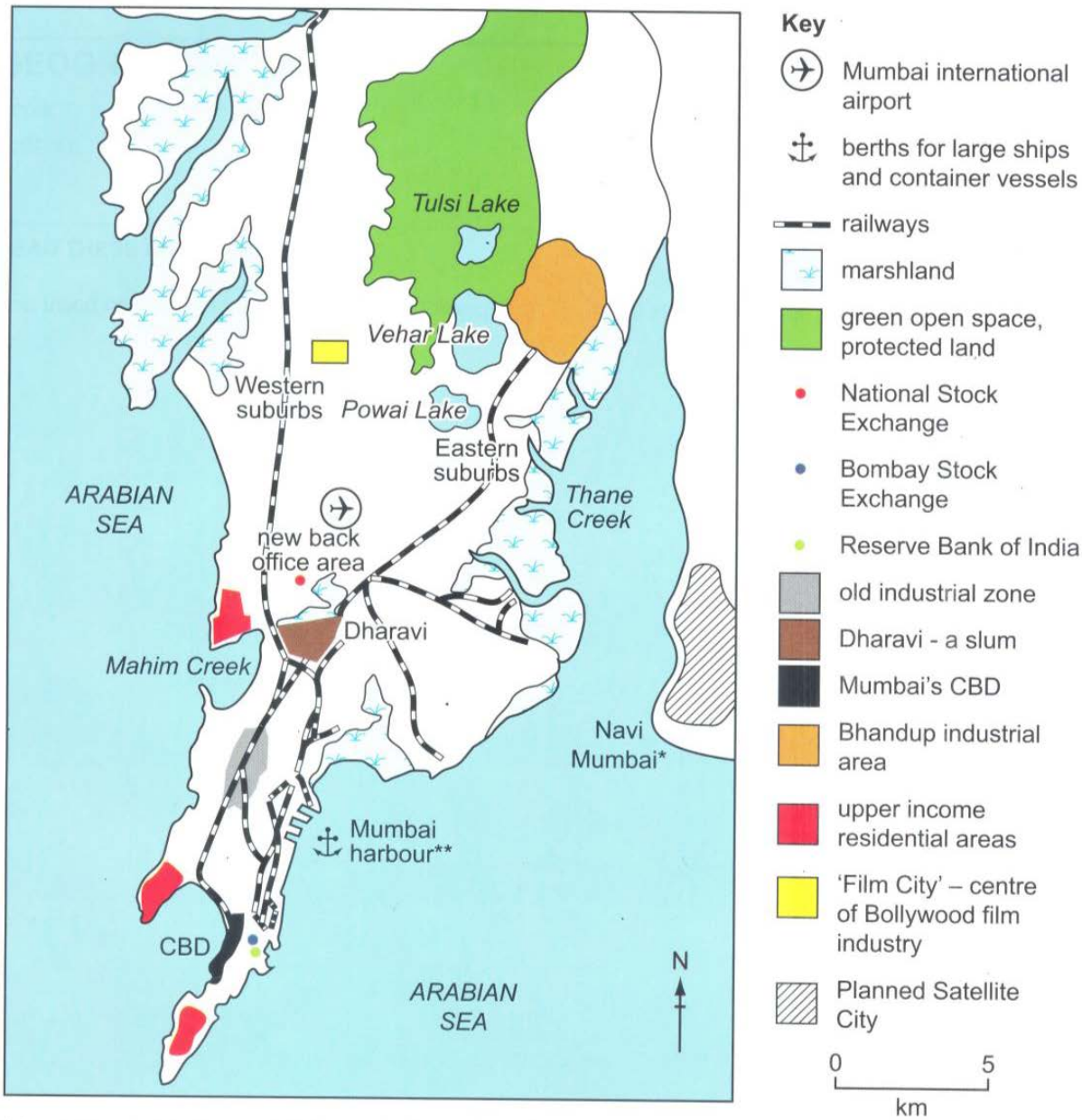

Fig. 3B for Question 3

The urban structure of Greater Mumbai, India

* Navi Mumbai is the world's largest planned settlement, and is home to a Special Economic Zone (SEZ) as well as several large "software parks" where computer and IT companies have offices.

** Mumbai harbour handles 70 % of India's maritime trade.

[Turn over

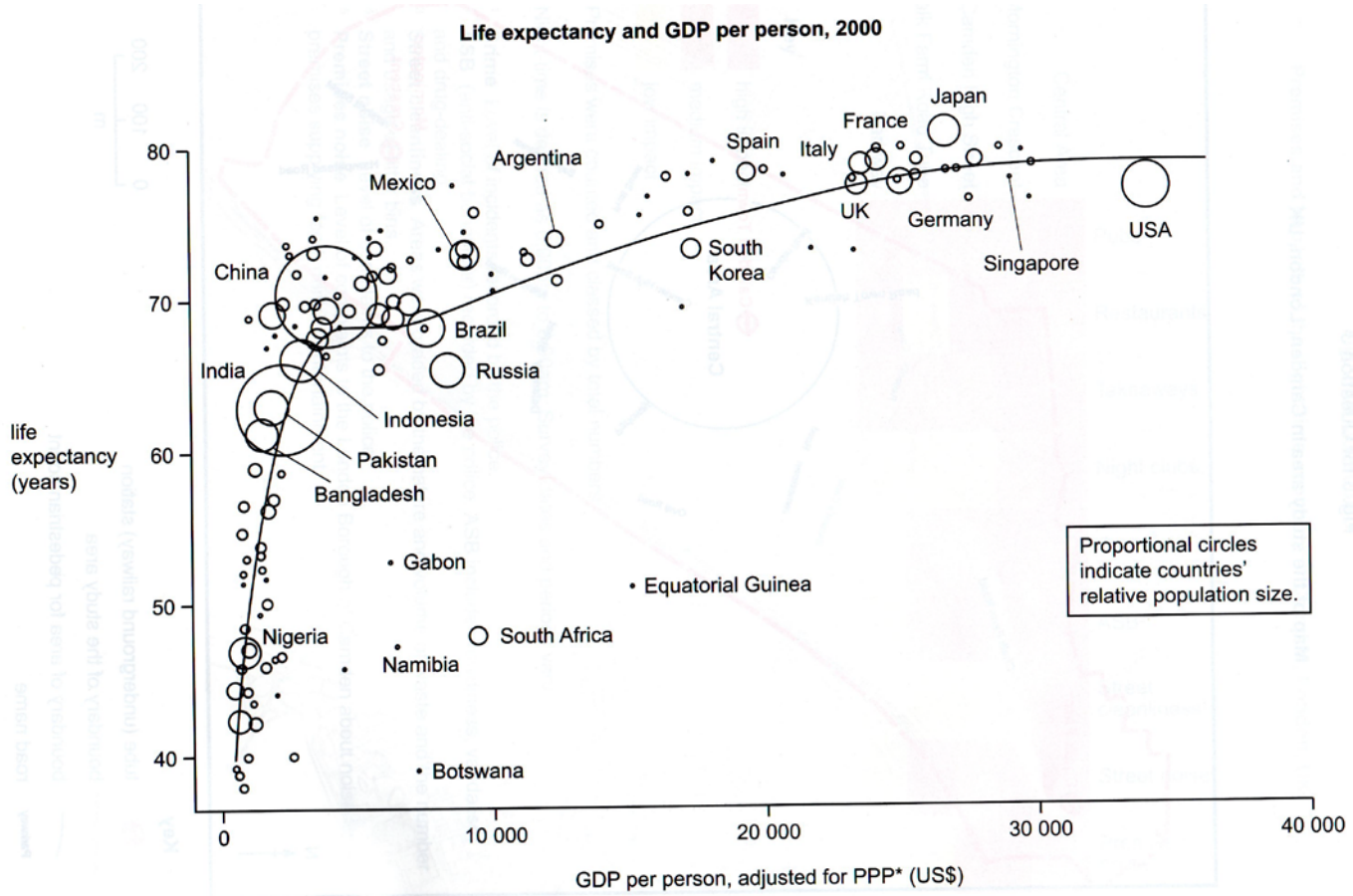

Fig. 4 for Question 4

Life expectancy and GDO per person, 2000

* purchasing power parity allows comparison between currencies in terms of what they can buy in their home countries