NANYANG JUNIOR COLLEGE
Year 2 Preliminary Examination

H2 GEOGRAPHY 9730/01

Physical Geography 15 Sept 2016

3 hours

INSERT

READ THESE INSTRUCTIONS FIRST

This INSERT contains the Figures and Photograph referred to in the questions.

Photograph A for Question 1

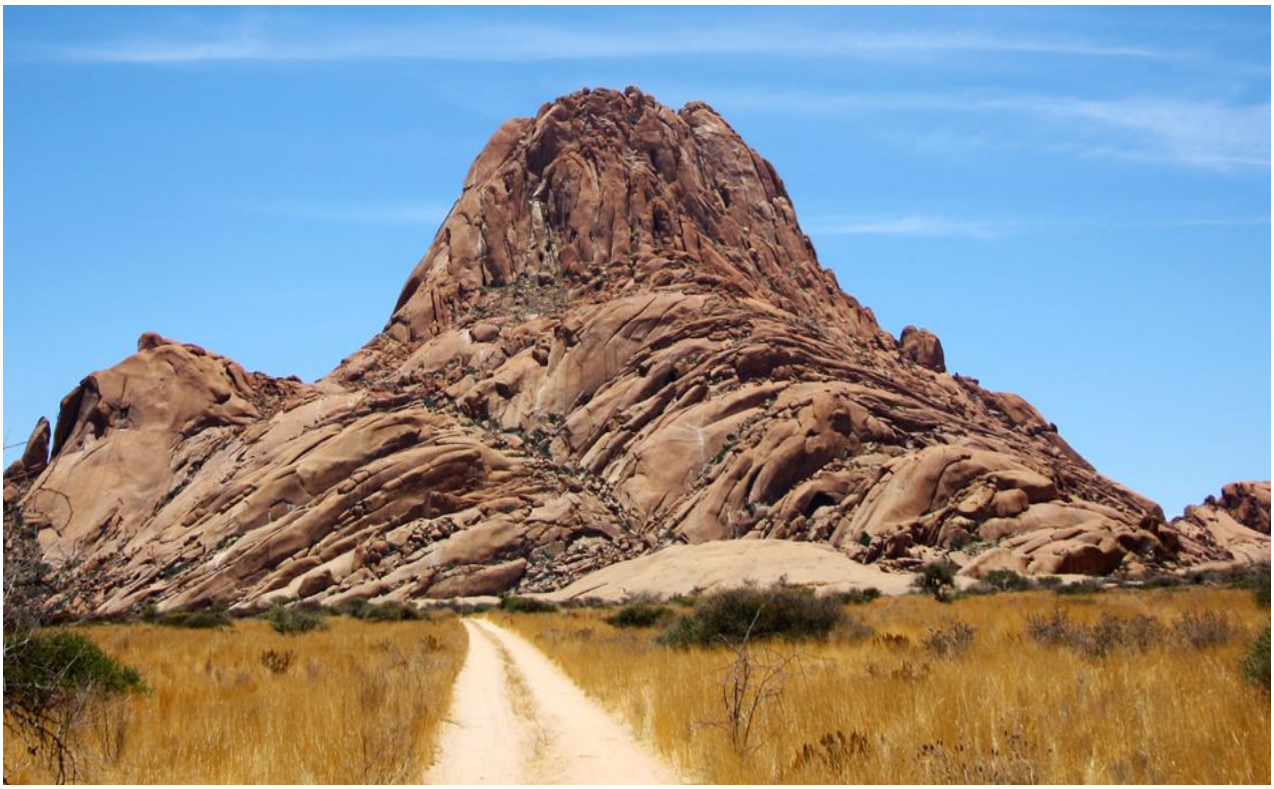

Spitzkoppe, a granitic landform in Namibia, Africa

Source: http://www.thousandwonders.net/Spitzkoppe

Fig. 1 for Question 2

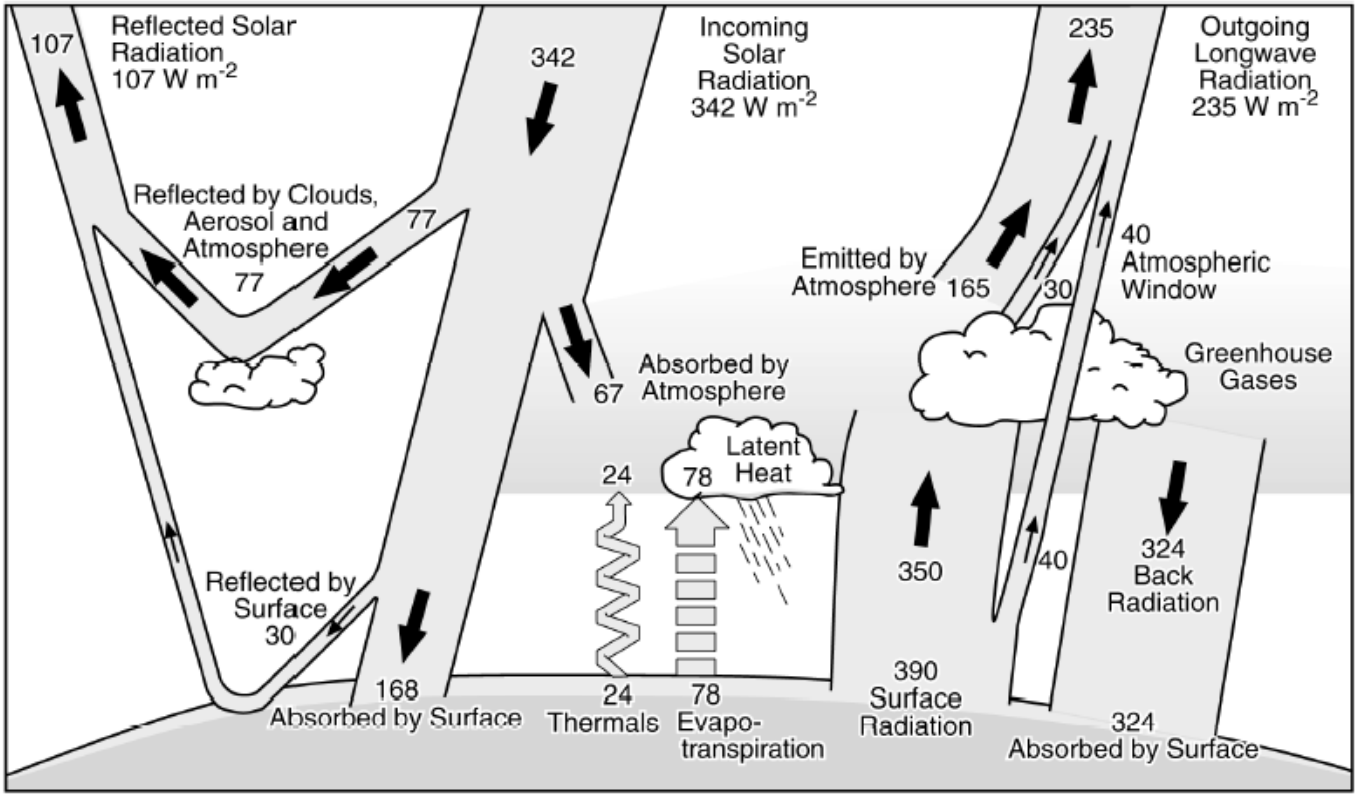

The Earth's Energy Balance

(numbers are in watts per square meter of Earth's surface)

source: Kiehl and Trenberth, 1997

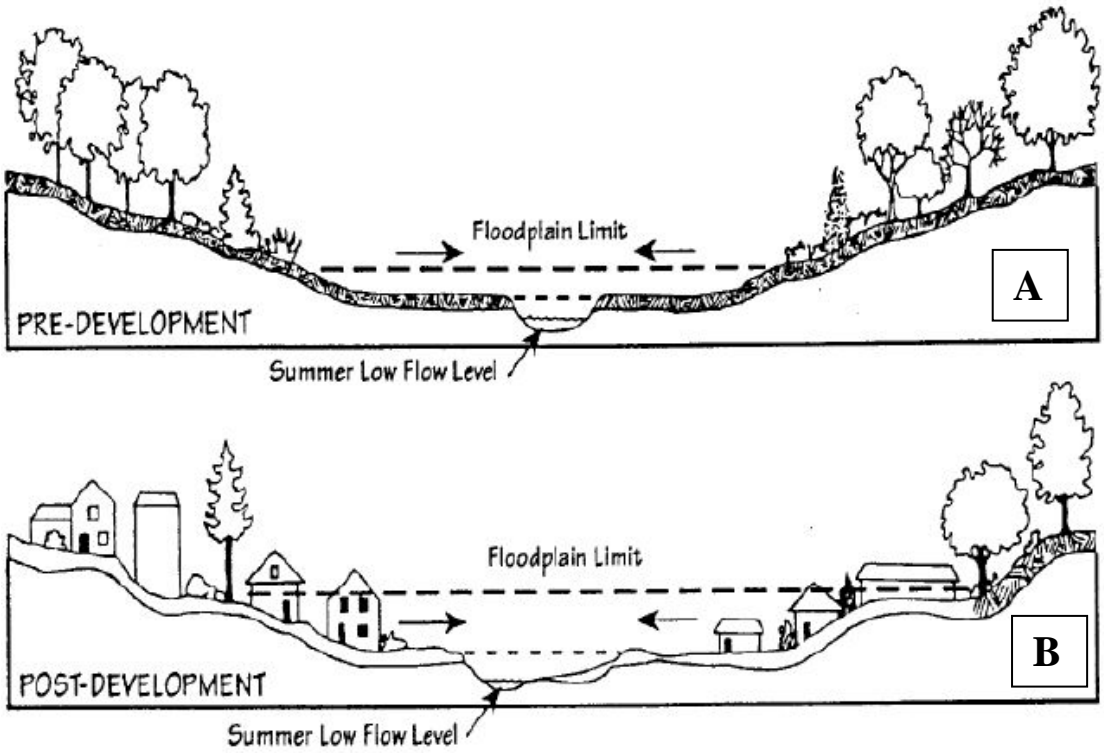

Fig. 2 for Question 3

Land use changes and its impact on permeability

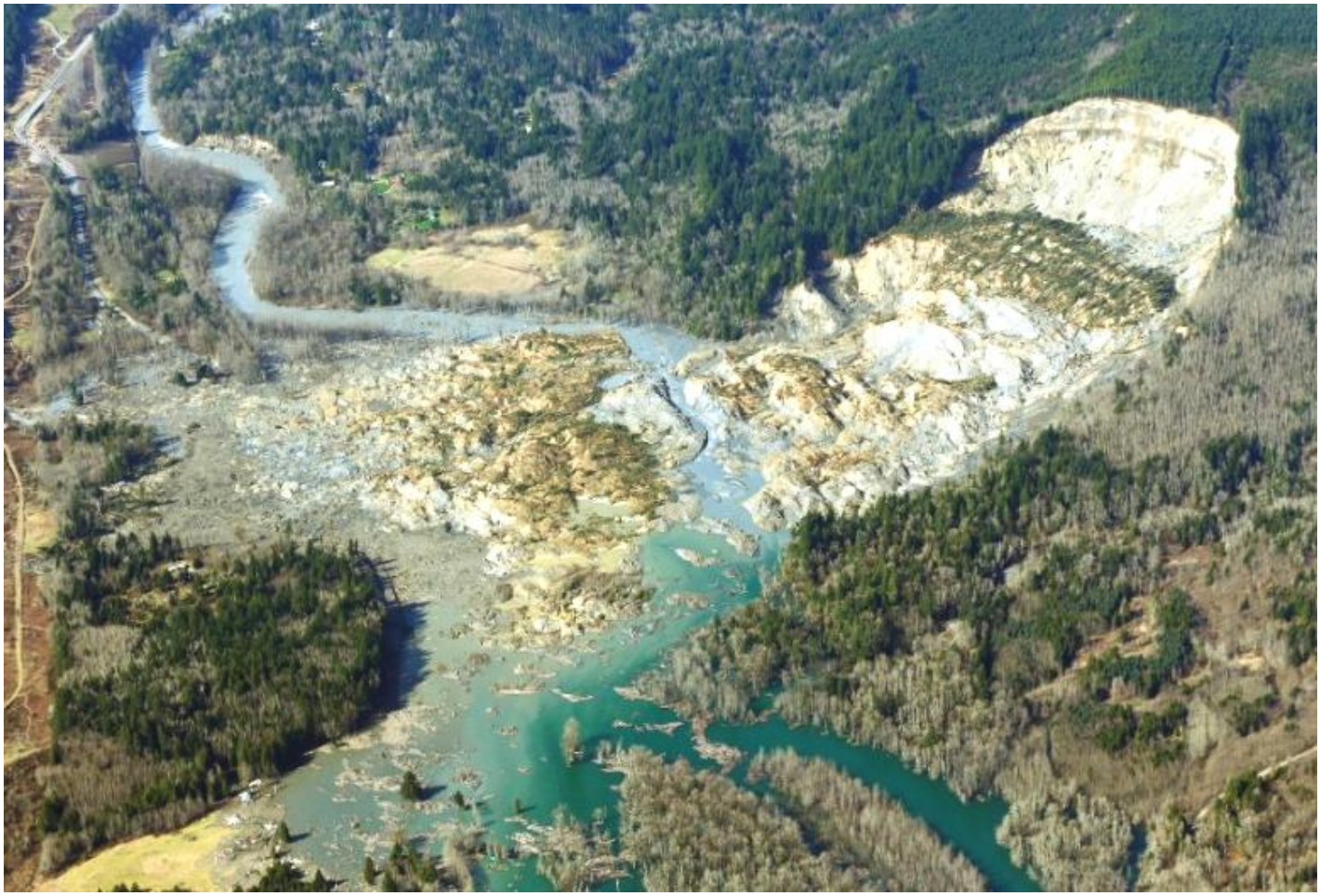

Photograph B for Question 4

Slope failure at Washington state over the Stillaguamish river

Source: http://edition.cnn.com/2014/03/23/us/washington