ANDERSON JUNIOR COLLEGE

JC2 H1 Geography
Preliminary Examination 2008

GEOGRAPHY **8812/ 01**
Higher 1

Paper 1

INSERT

Wednesday **10 September 2008** **1.00 pm – 4.00 pm** **3 hours**

READ THESE INSTRUCTIONS FIRST

This insert contains all the Figures referred to in the question paper.

This insert consists of 8 printed pages.

[Turn Over

Fig. 1 for Question 1

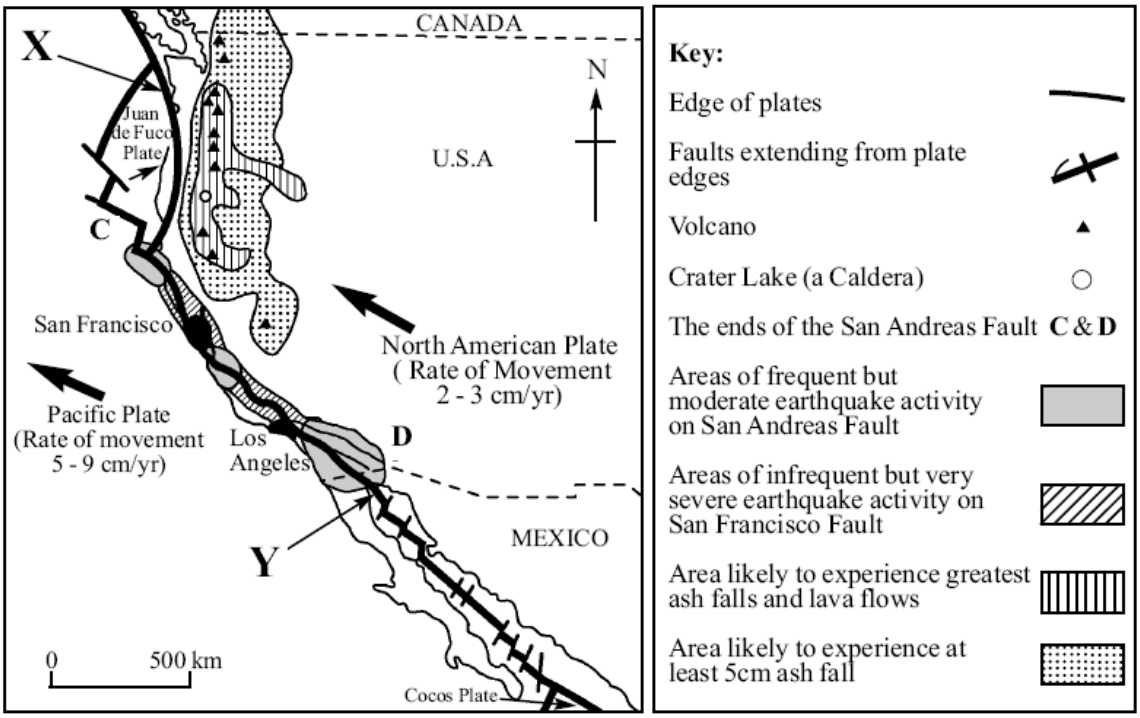

Fig. 2 for Question 2

Stages in the emergence of a newly industrializing economy

Map showing tectonic features in western USA

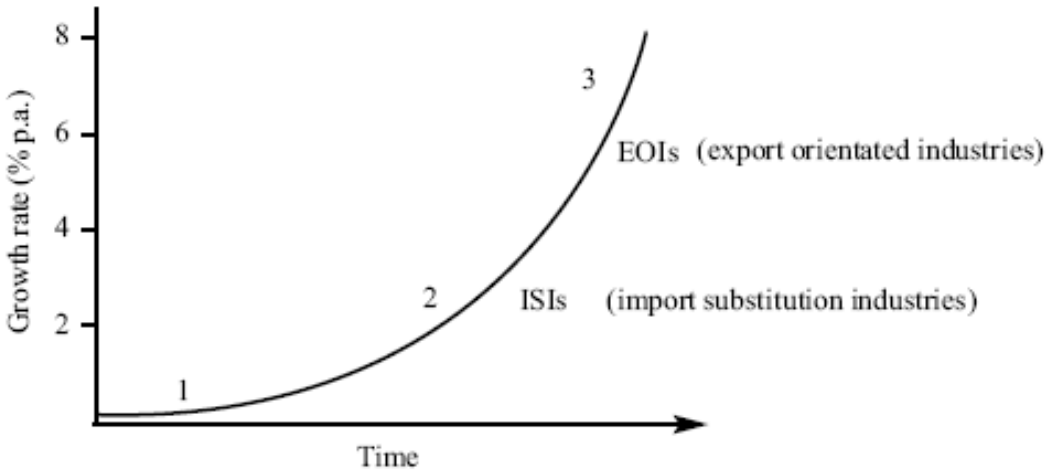

Fig. 3 for Question 3 EITHER

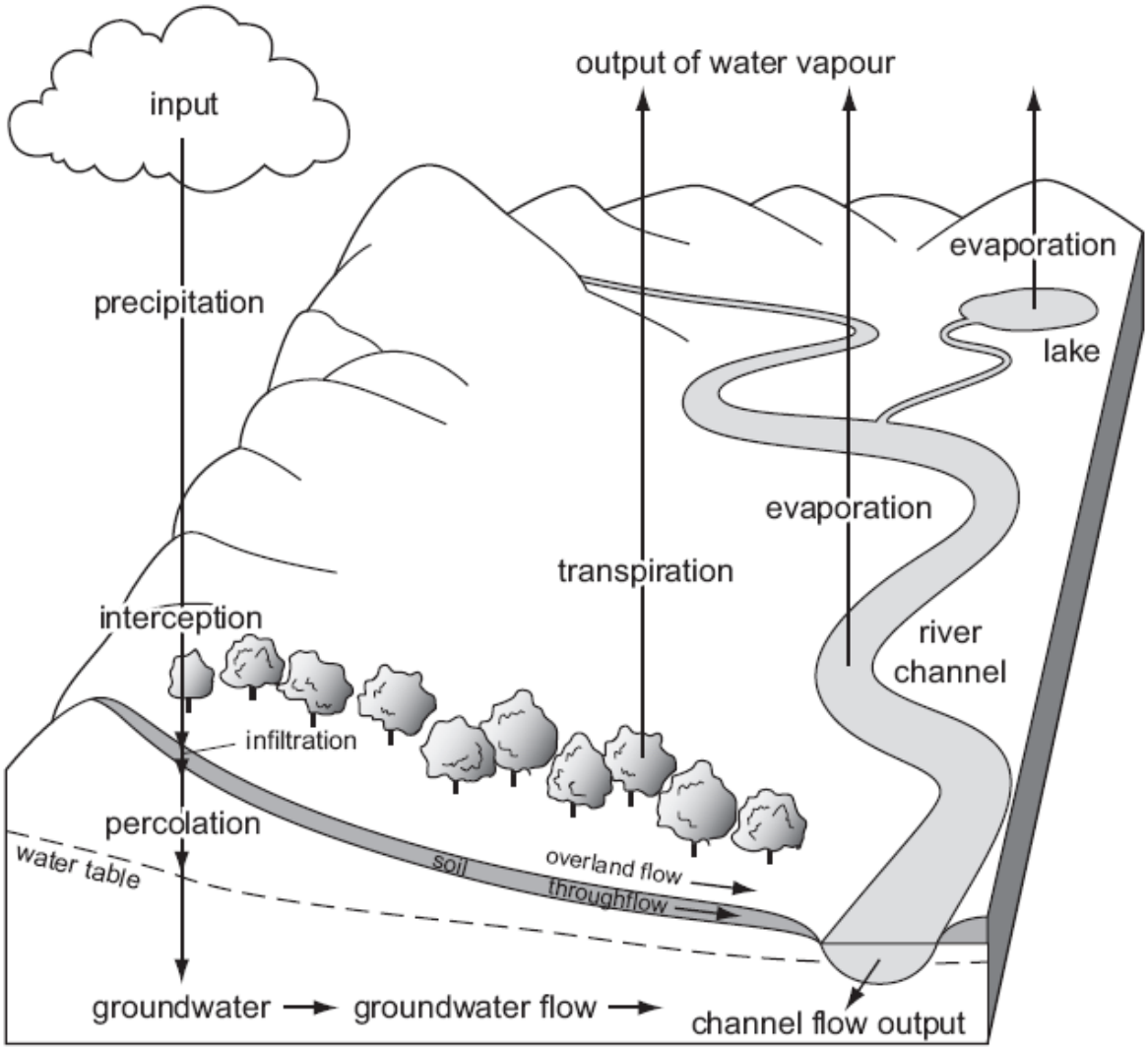

Fig. 4 for Question 3 OR

Main movements of people within and between settlements

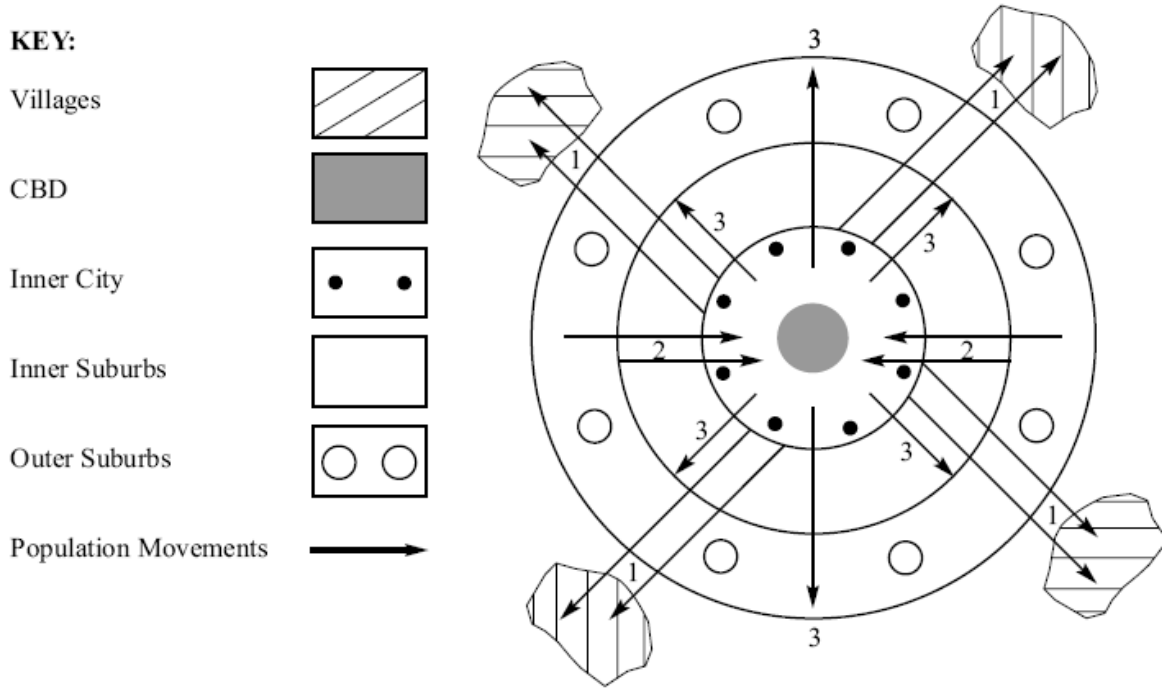

Fig. 5 for Question 4 EITHER

Hydrological processes in a drainage basin during a storm

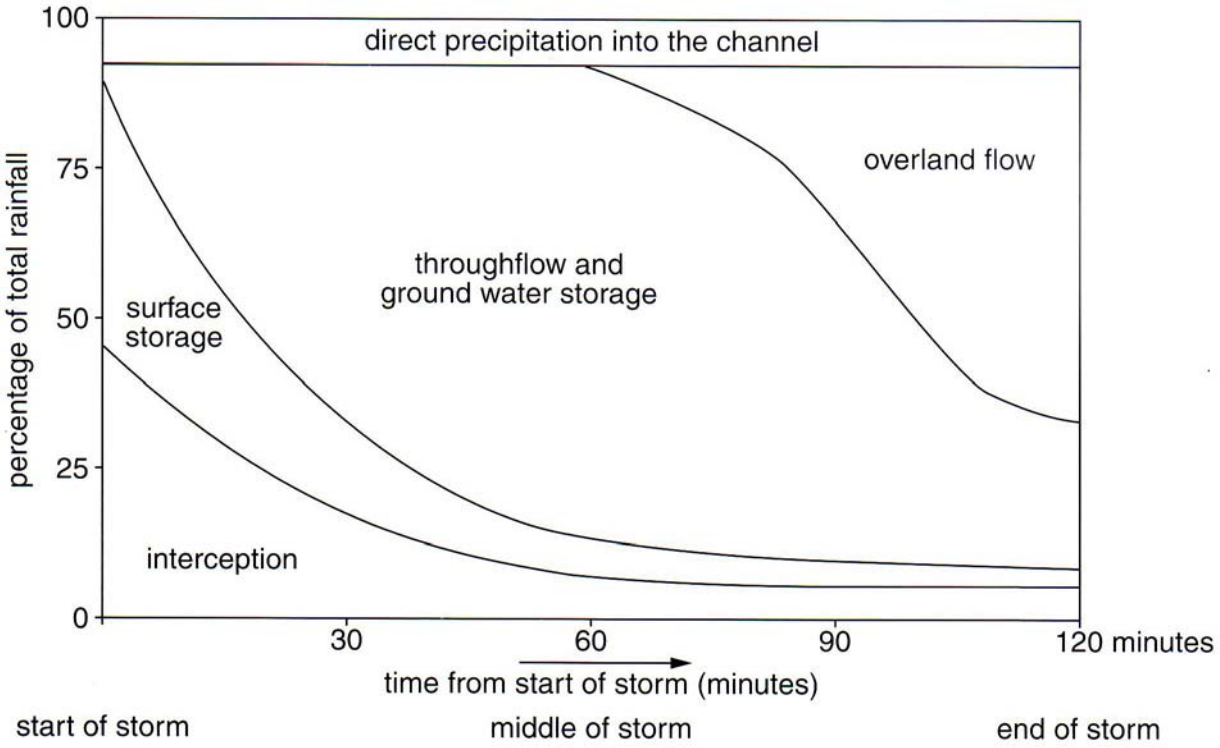

Table 1 for Question 4 OR

Percentage of total population which is urban, and GDP for selected countries

Country	Urban population* (%)	GDP per capita ($)
LDCs		
Bangladesh	18	280
Bolivia	61	909
Brazil	78	4510
China	29	582
Ethiopia	15	96
India	27	365
Nigeria	40	587
Peru	71	2497
DCs		
UK	89	18 913
USA	76	26 037

******Urban population is given as a percentage total of the whole population*

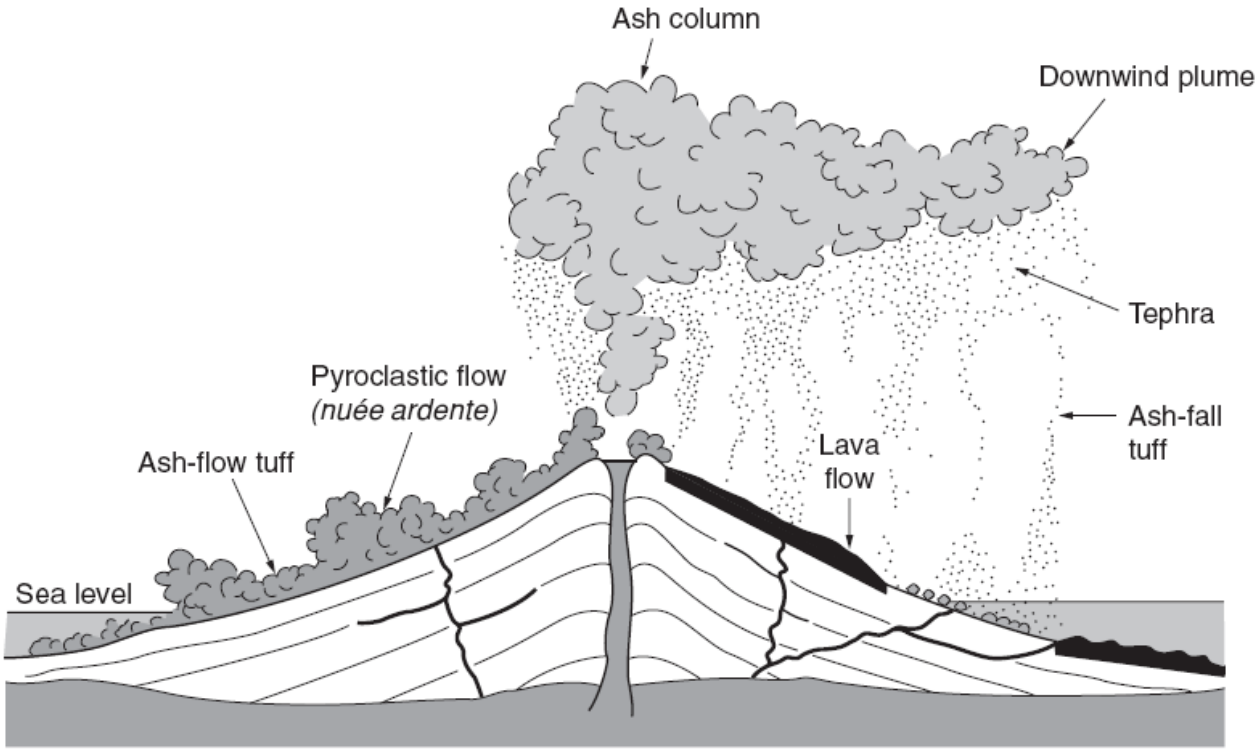

Fig. 6 for Question 5 Either

Material erupted from a volcano