**St Andrew's Junior College**
**Preliminary Examinations**
**Higher 2**

---

# GEOGRAPHY 9730/01

**Paper 1 Physical Geography** **14 September 2012**
**INSERT**

**3 hours**

---

**READ THESE INSTRUCTIONS FIRST**

**This insert contains all the Photograph and Figures referred to in the question paper.**

---

This document consists of **7** printed pages.

**[Turn over**

## Photograph A for Question 1

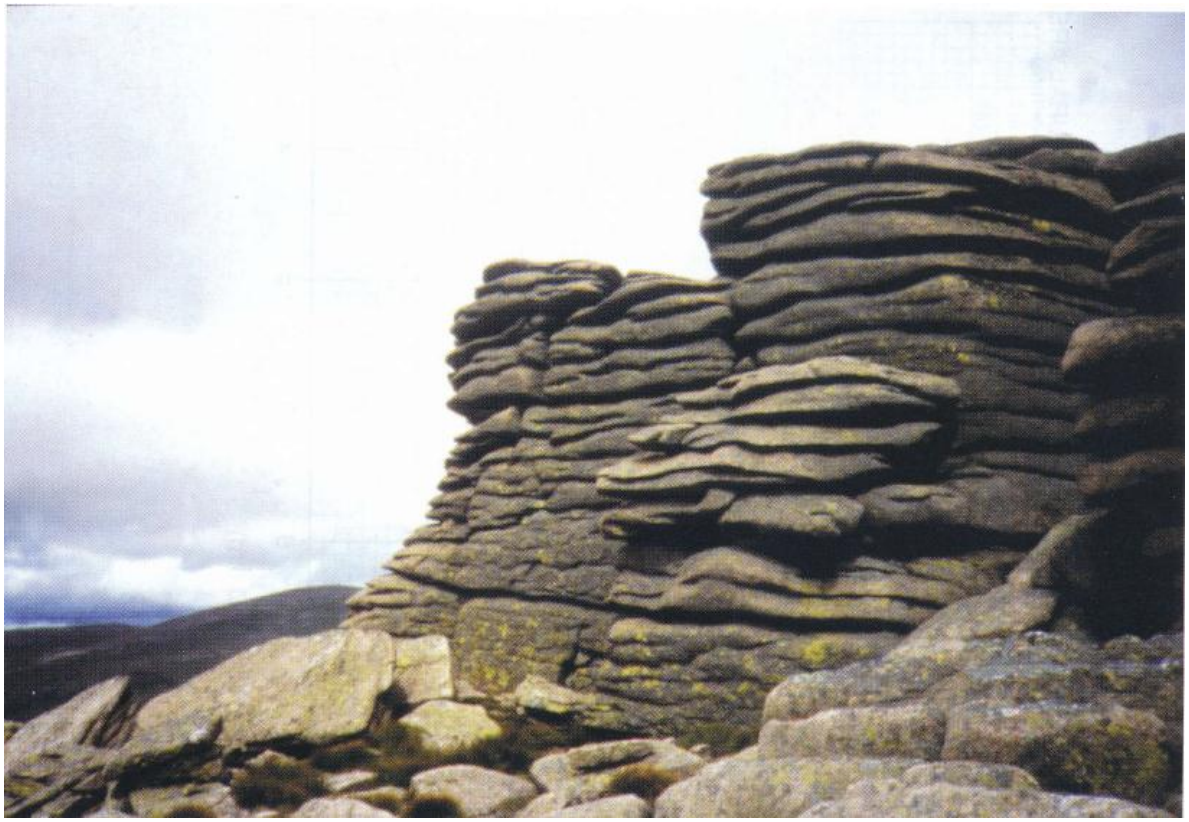

## Fig. 1 for Question 2

## A Granite Landform on Caingorm Plateau, Scotland

## Areas of Tropical Cyclones

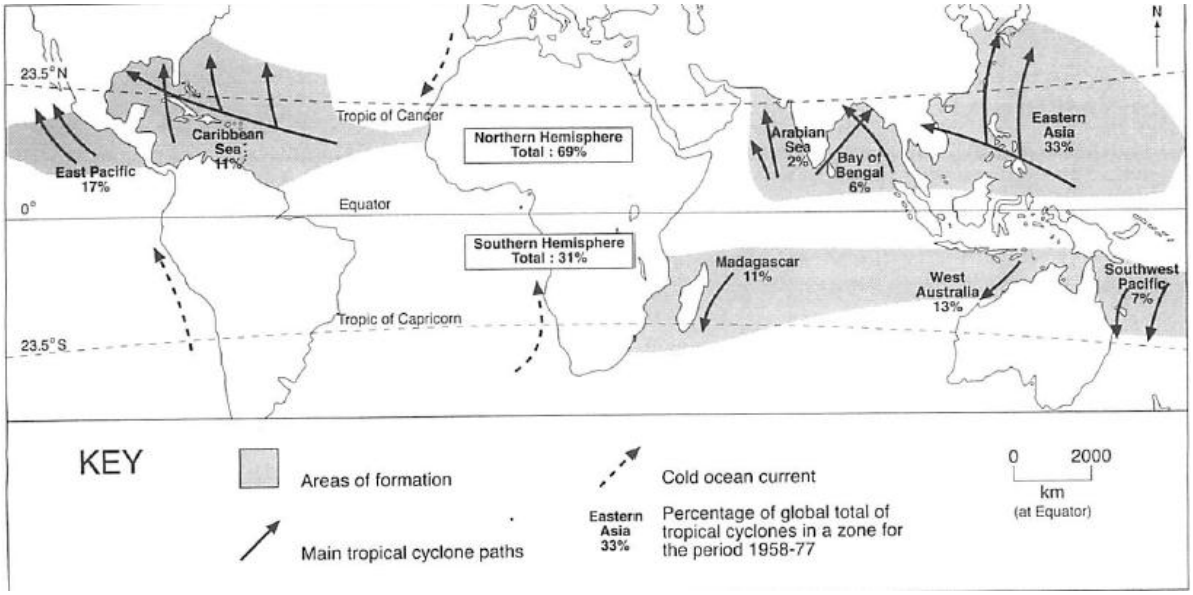

**Fig. 2 for Question 3**

**Precipitation and Run-off for a River Basin in Northern England**

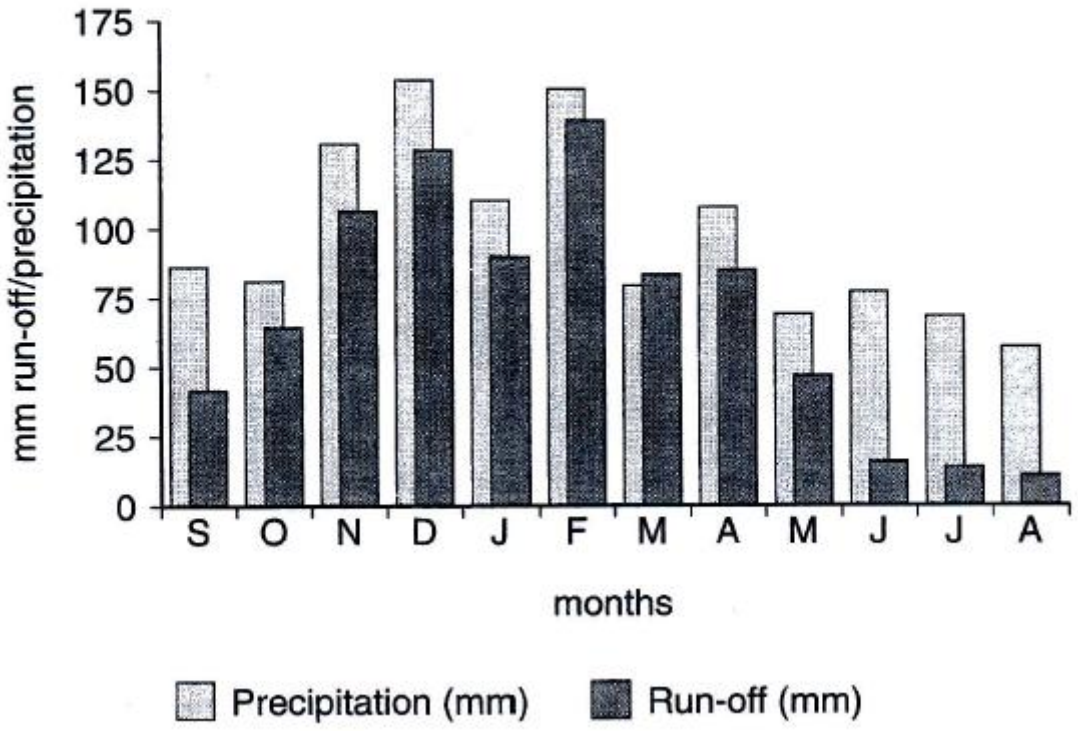

**Fig. 3A and 3B for Question 4**

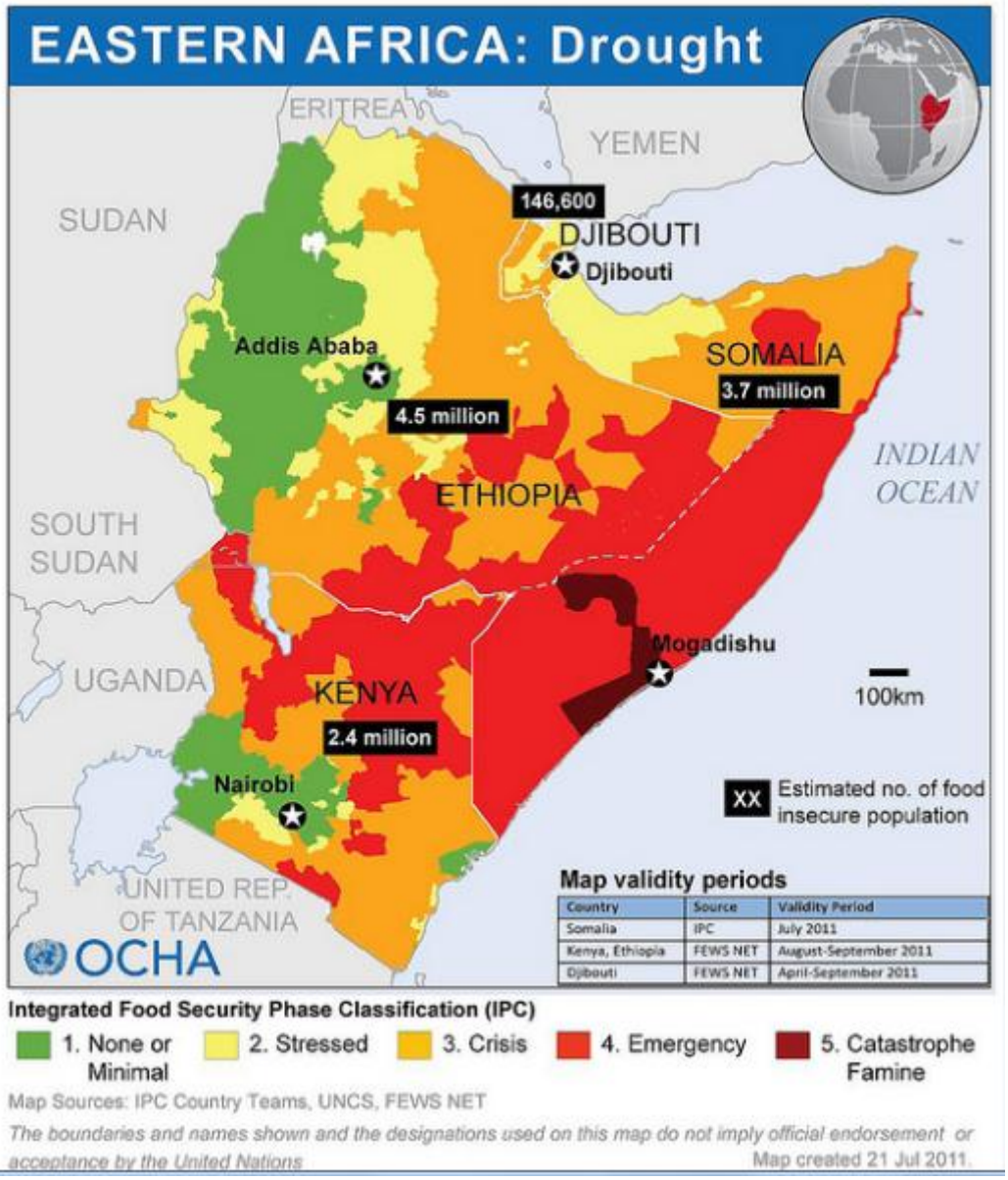


**Fig. 3A** **Integrated Food Security Phase Classification in Eastern Africa**

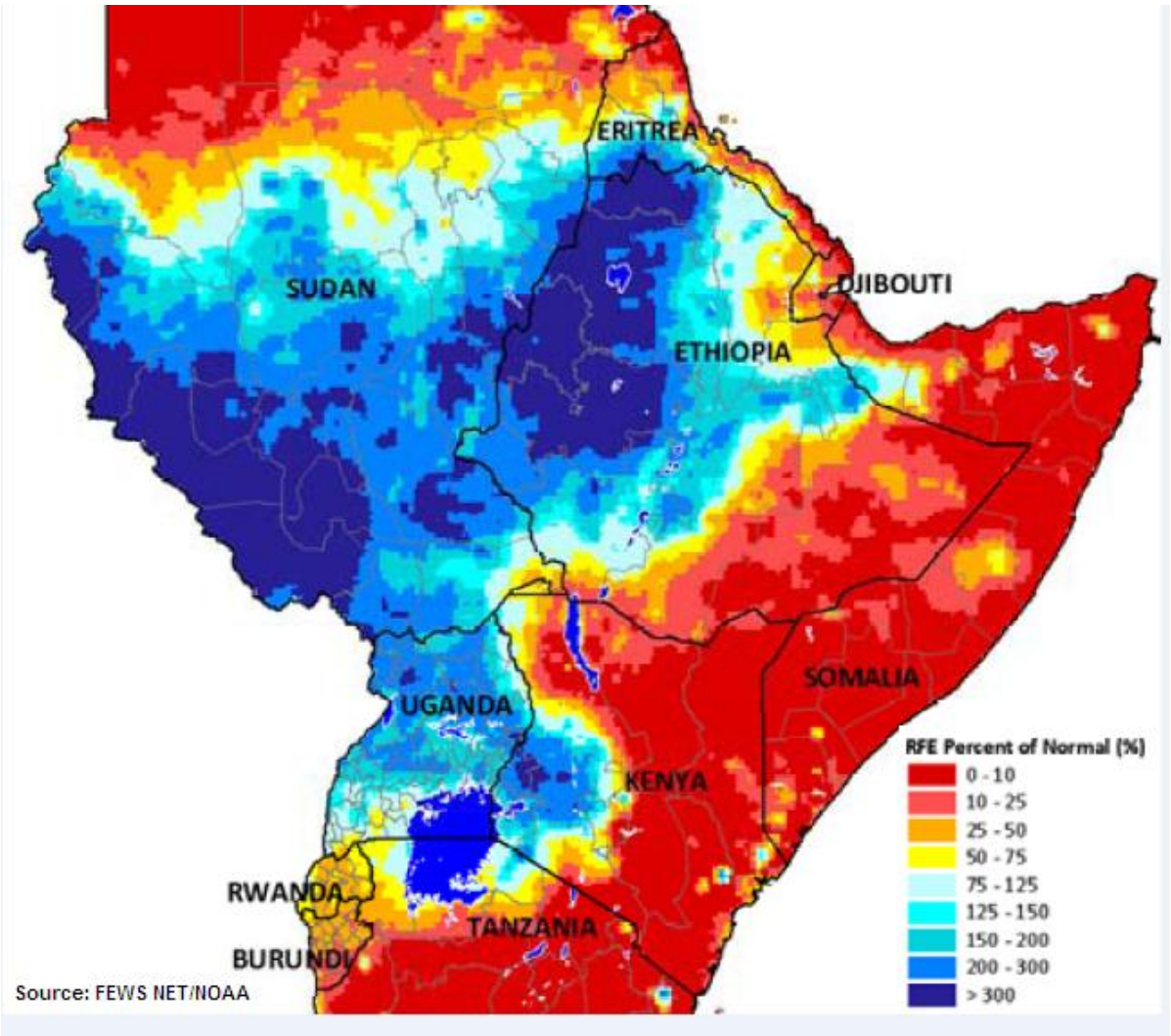


**Fig. 3B Rainfall Estimates (RFE) in Eastern Africa**

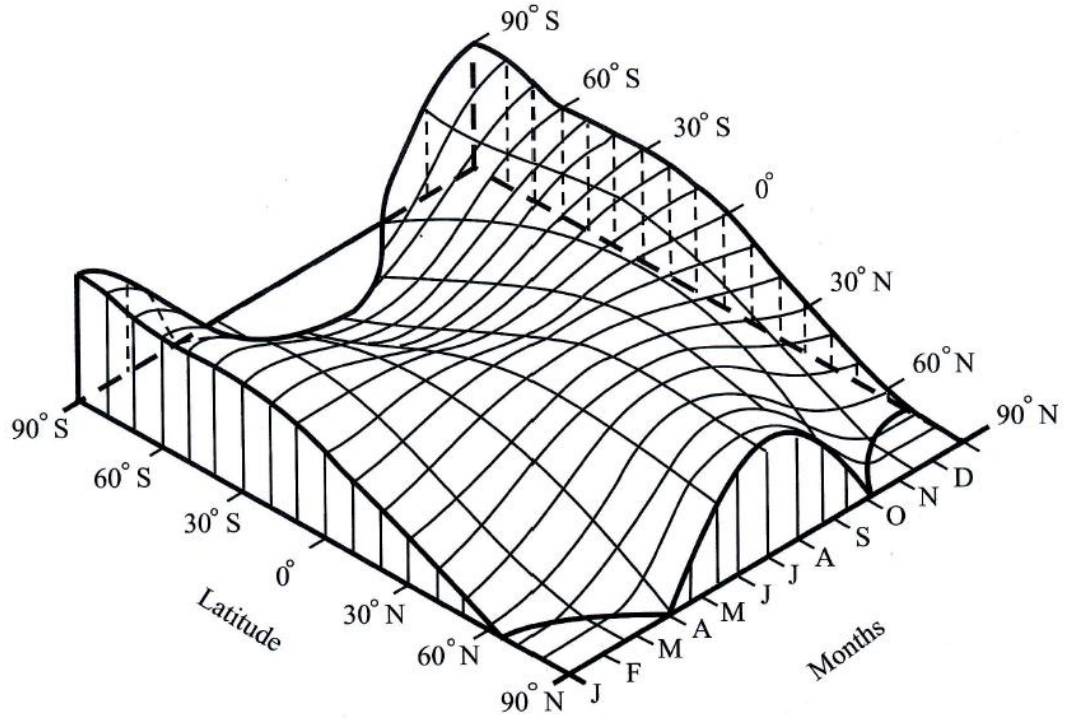

**Fig. 4 for Question 6**

**Variation in insolation across the earth's surface**