Raffles Institution

2023 Year 5 Promotional Examinations

Level: Year 5 | **H2 GEOGRAPHY** 9173 | Time: 2 hours 25 mins

Raffles Institution

READ THESE INSTRUCTIONS FIRST:

This Insert contains all the Resources referred to in the question paper.

INSERT

Resource1 for Question 1

Top clothing exporters by value (2021)

	Exporters	Value of exports ($bn)	Growth rate (2020-2021)	Market shares
1	China	176.1	24.4%	32.1%
2	European Union	151.0	19.8%	27.5%
3	Bangladesh	35.8	30.4%	6.5%
4	Vietnam	31.2	11.1%	5.7%
5	Turkey	18.7	22.0%	3.4%
6	India	16.2	24.5%	2.9%
7	Malaysia	14.5	46.8%	2.6%
8	Indonesia	9.4	23.9%	1.7%
9	Hong Kong	8.6	4.3%	1.6%
10	Pakistan	8.5	36.9%	1.5%

Resource 2 for Question 1

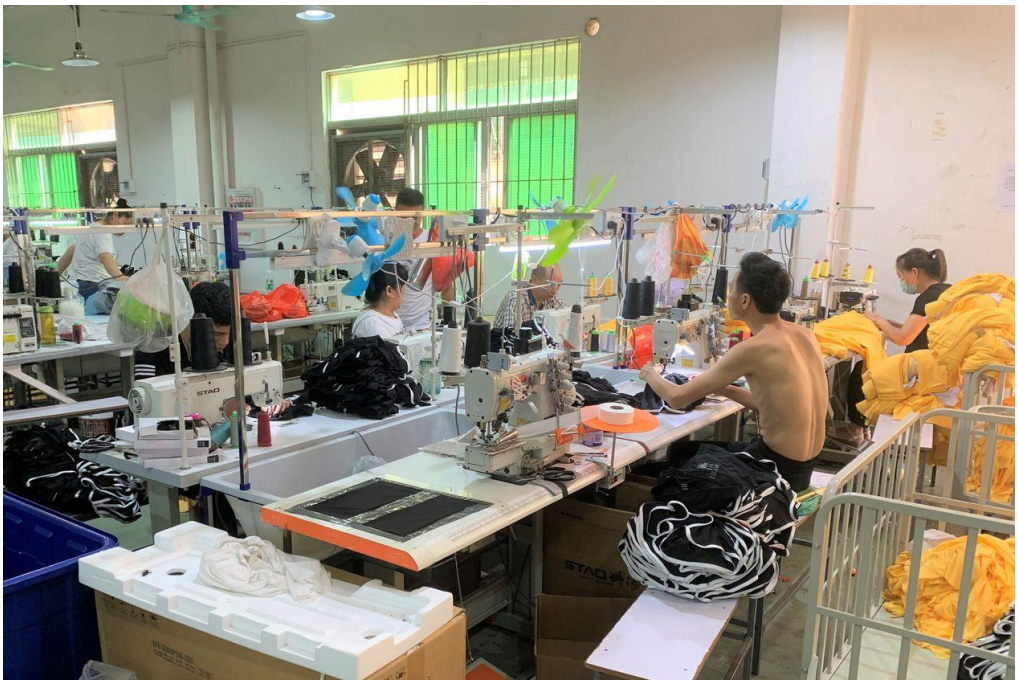

A clothing factory in China

Resource 3 for Question 1

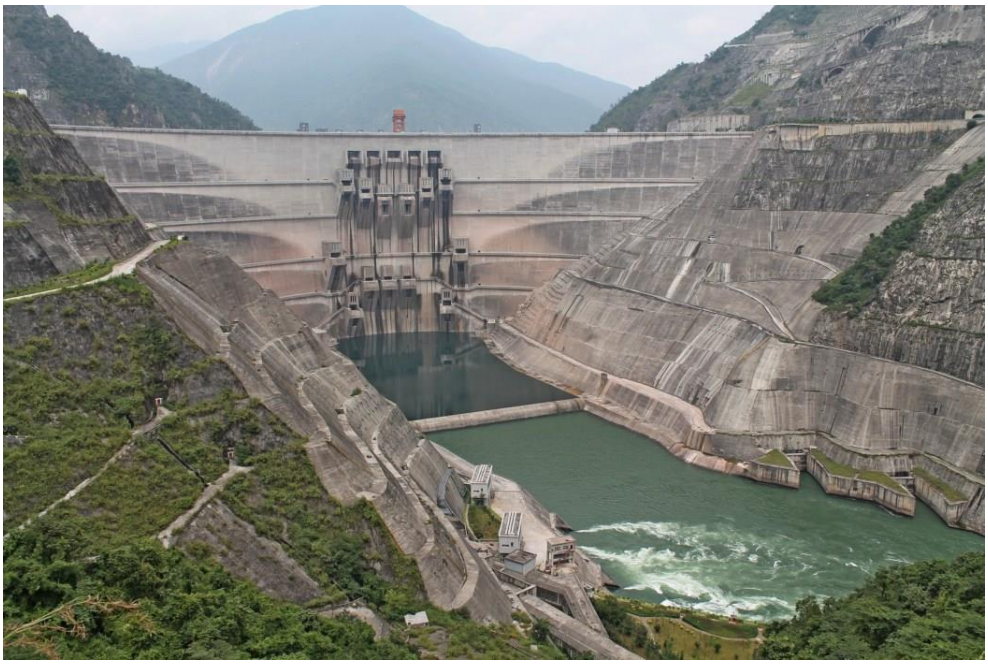

Xiaowan Dam, Lancang (upper Mekong) river, China.

Resource 4 for Question 1

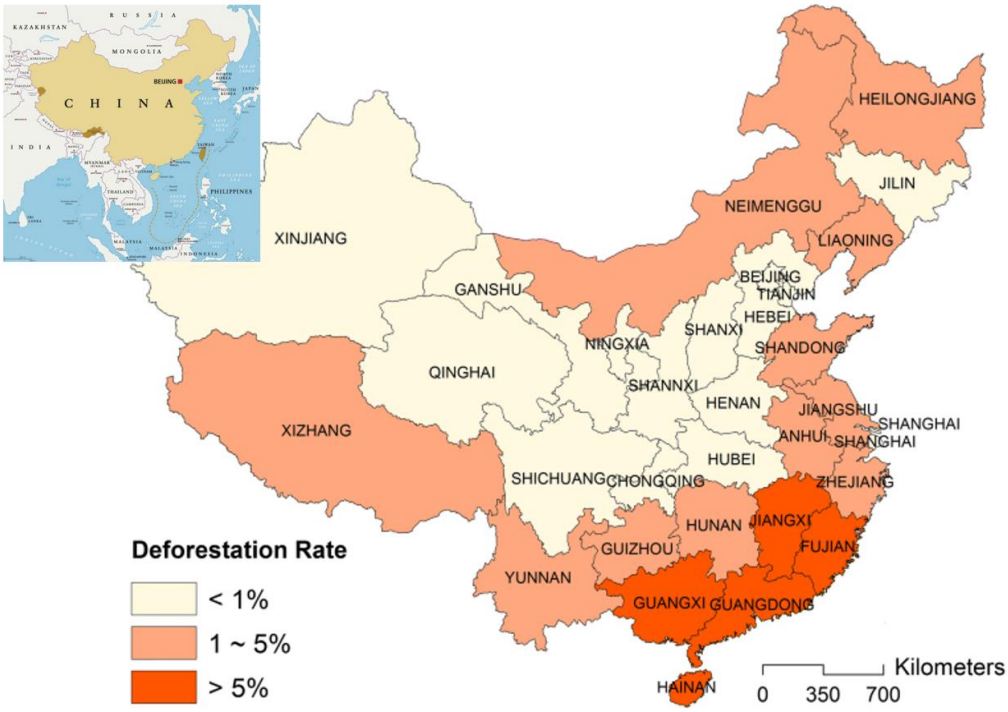

Deforestation rates in China, by province

Resource 5 for Question 2

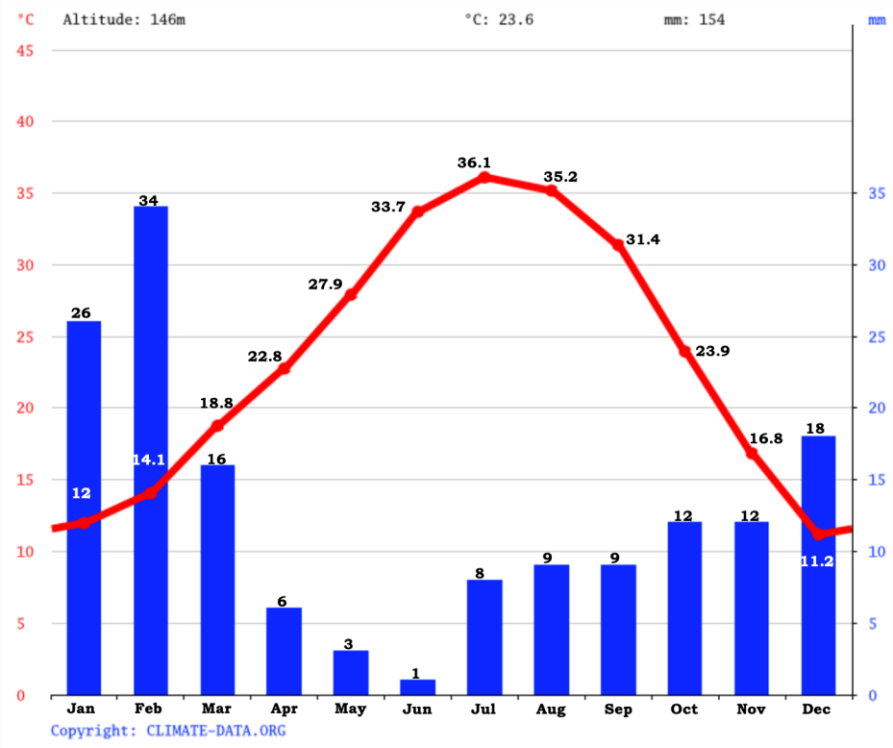

Climate Graph of the Mojave Desert

Resource 6 for Question 2

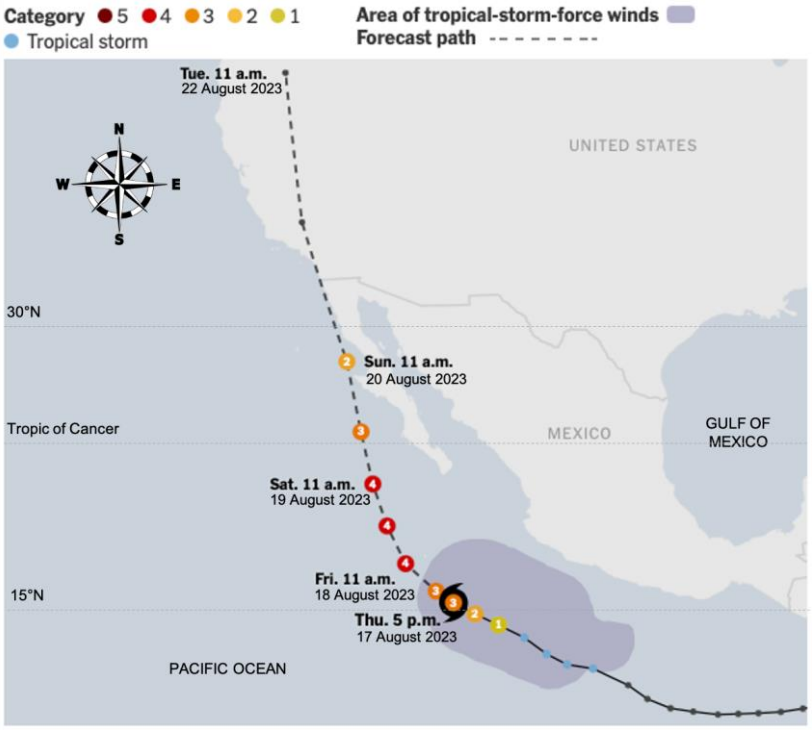

Forecasted Track of Hurricane Hilary on 17 August 2023.

Resource 7 for Question 2

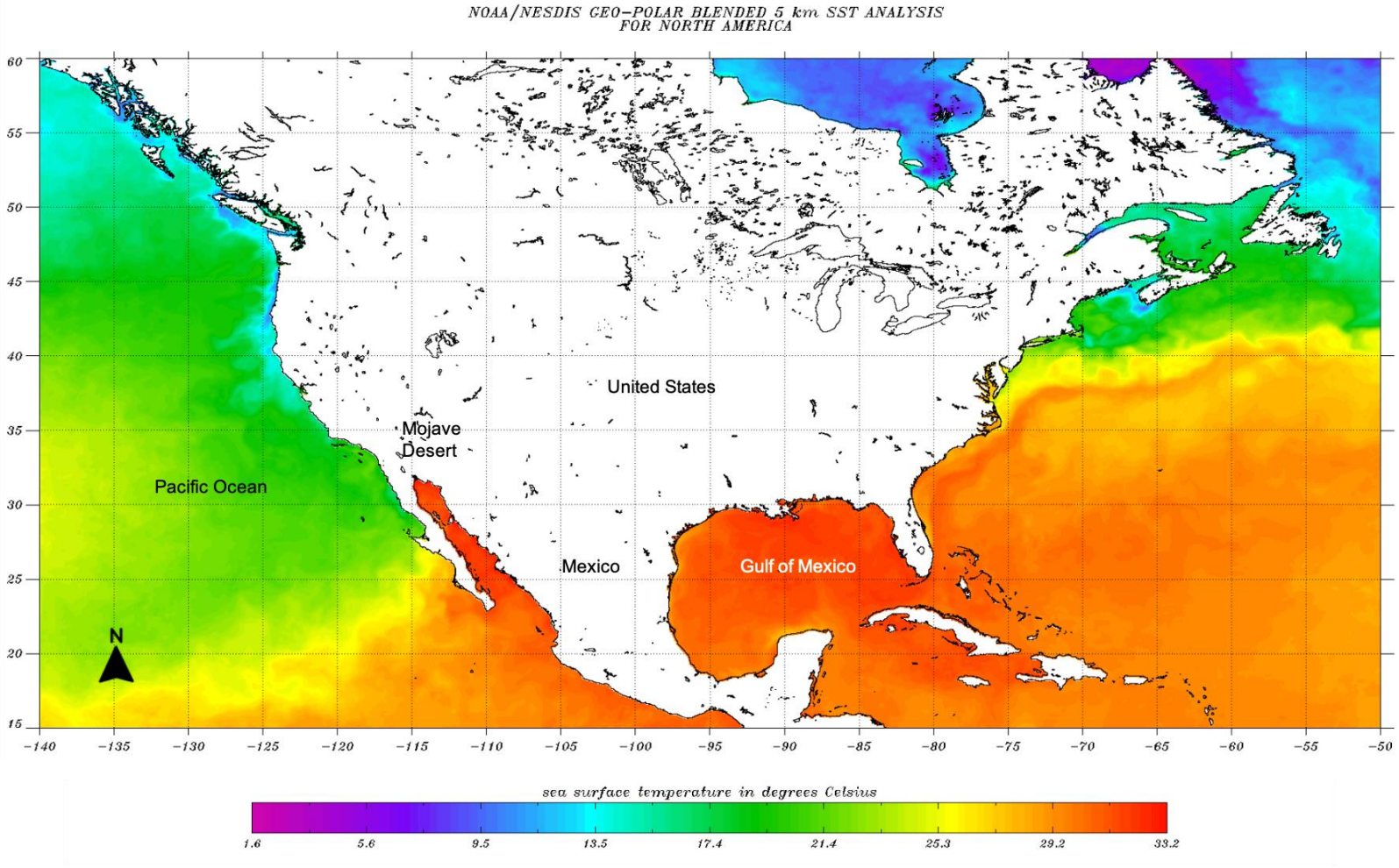

Average Sea Surface Temperature of the Pacific Ocean between 17 August 2023 and 22 August 2023

Resource 8 for Question 2

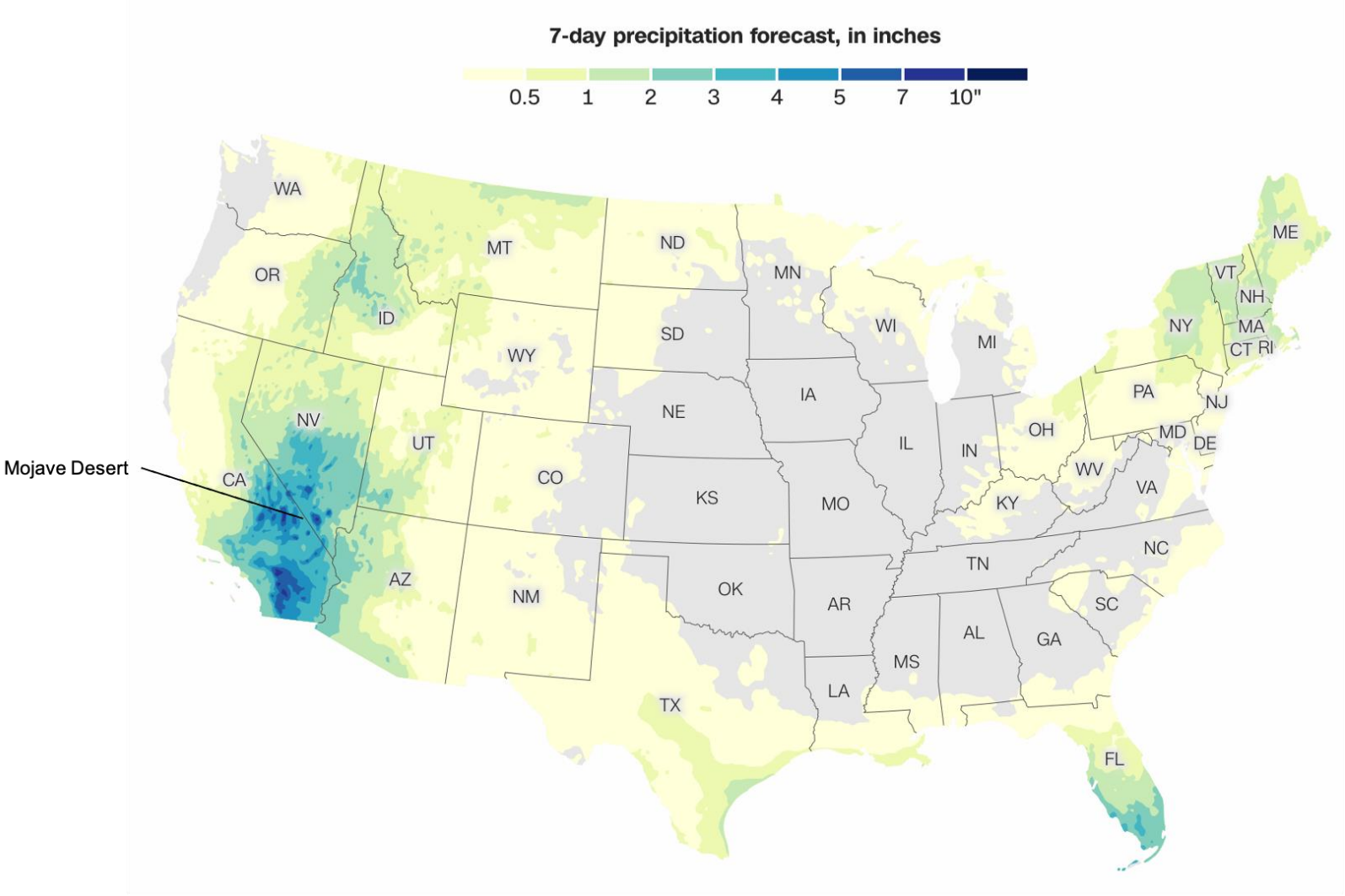

7-day Precipitation Forecast in the United States of America from 18 to 24 August 2023

Resource 9 for Question 2

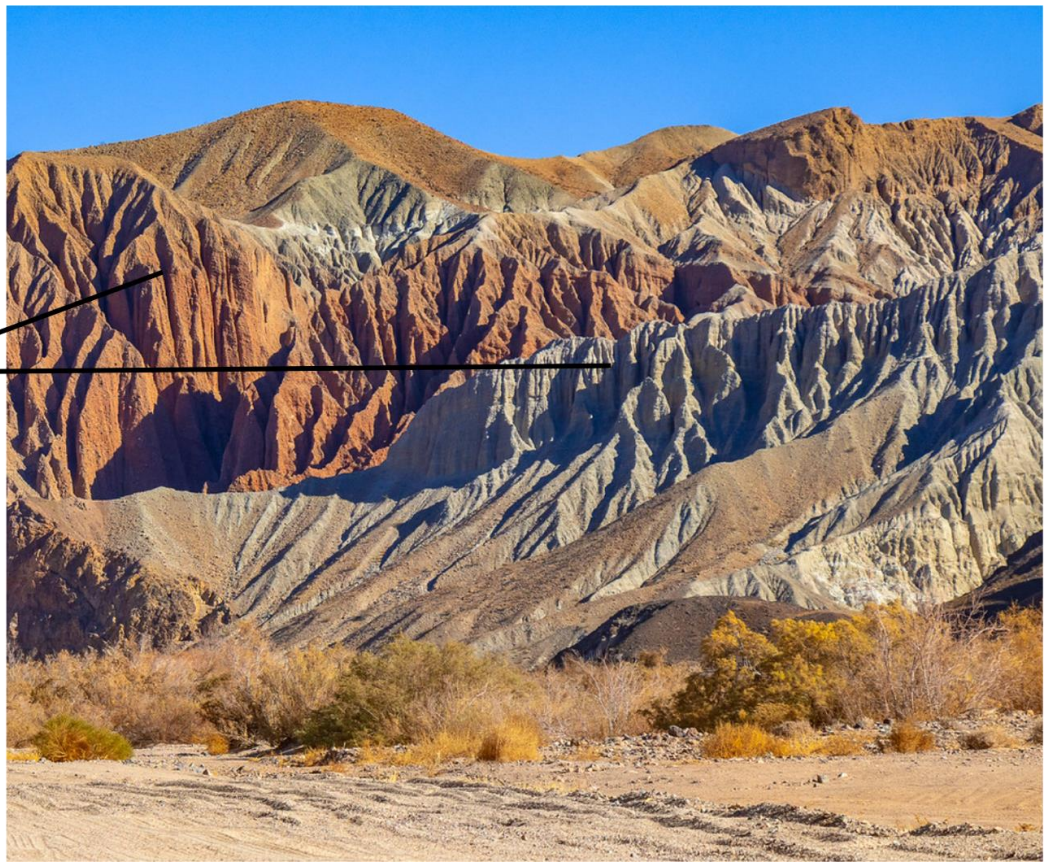

Photograph of the Mojave Desert