© Anglican High School Humanities Department 2024

INSERT

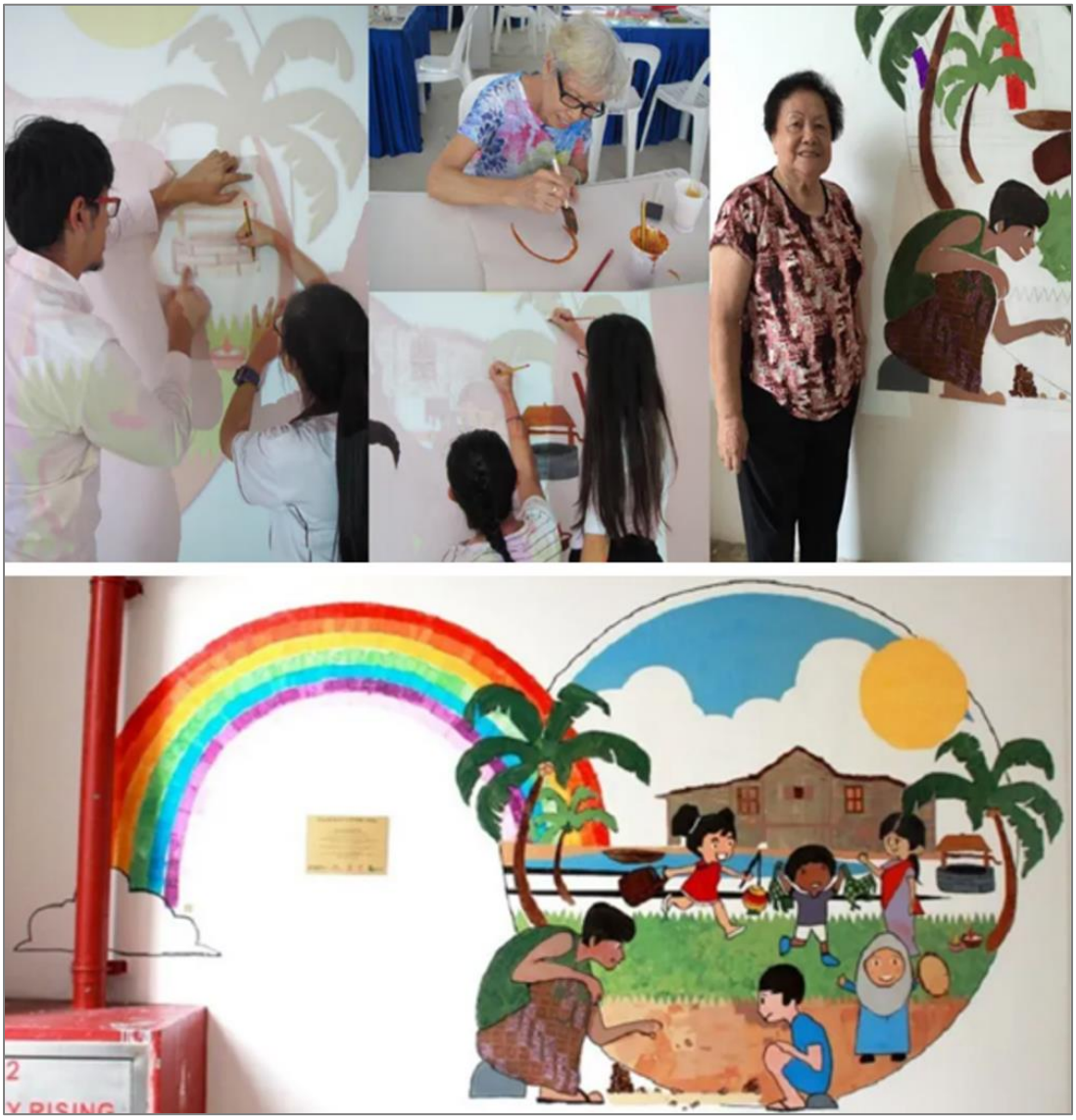

Fig. 1.1 for Question 1

Residents of Siglap East Estate creating their wall design

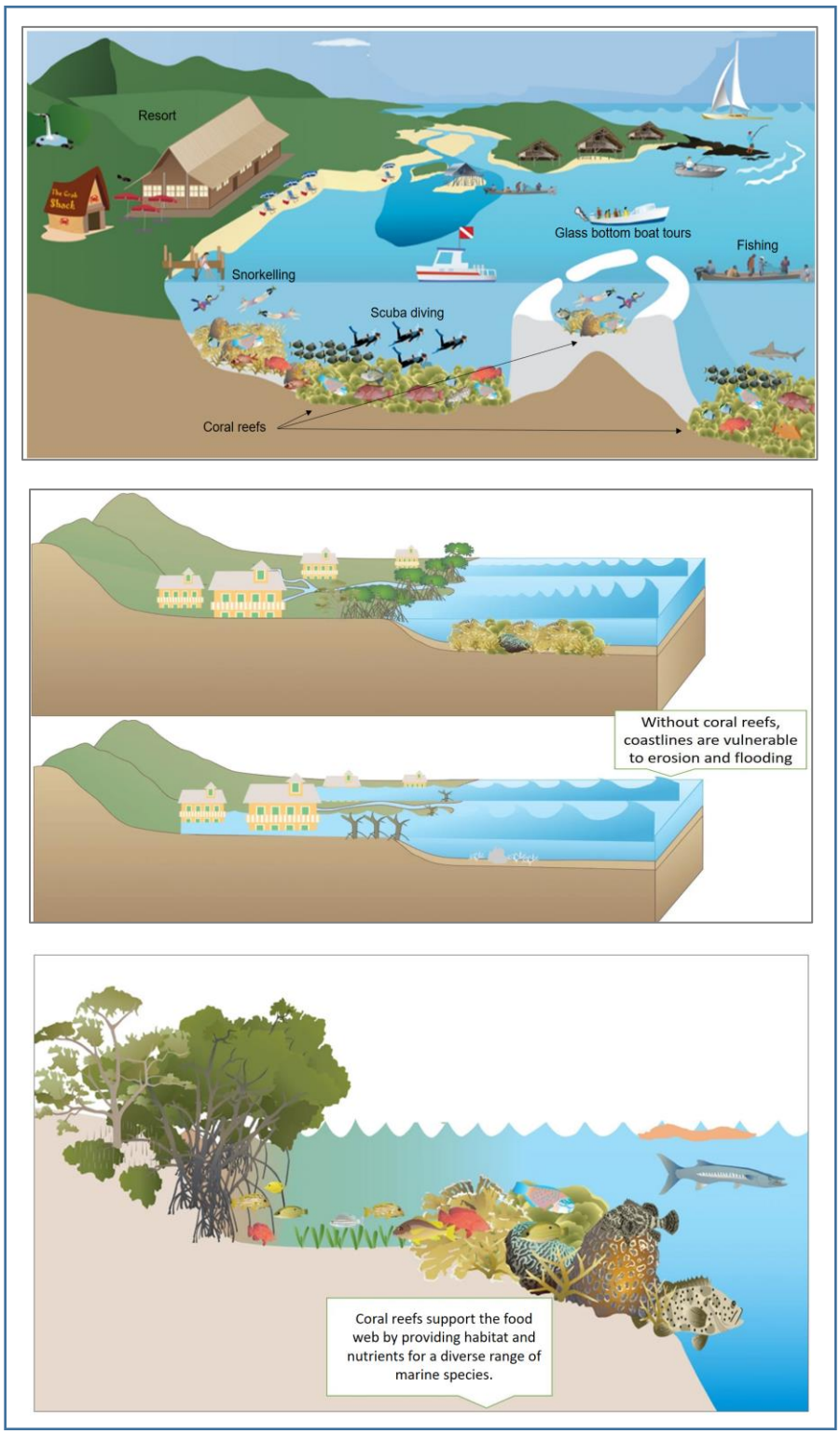

Fig. 1.3 for Question 1

Benefits of the coral reel ecosystem

© Anglican High School Humanities Department 2024

Fig. 2.2A and Fig. 2.2B for Question 2

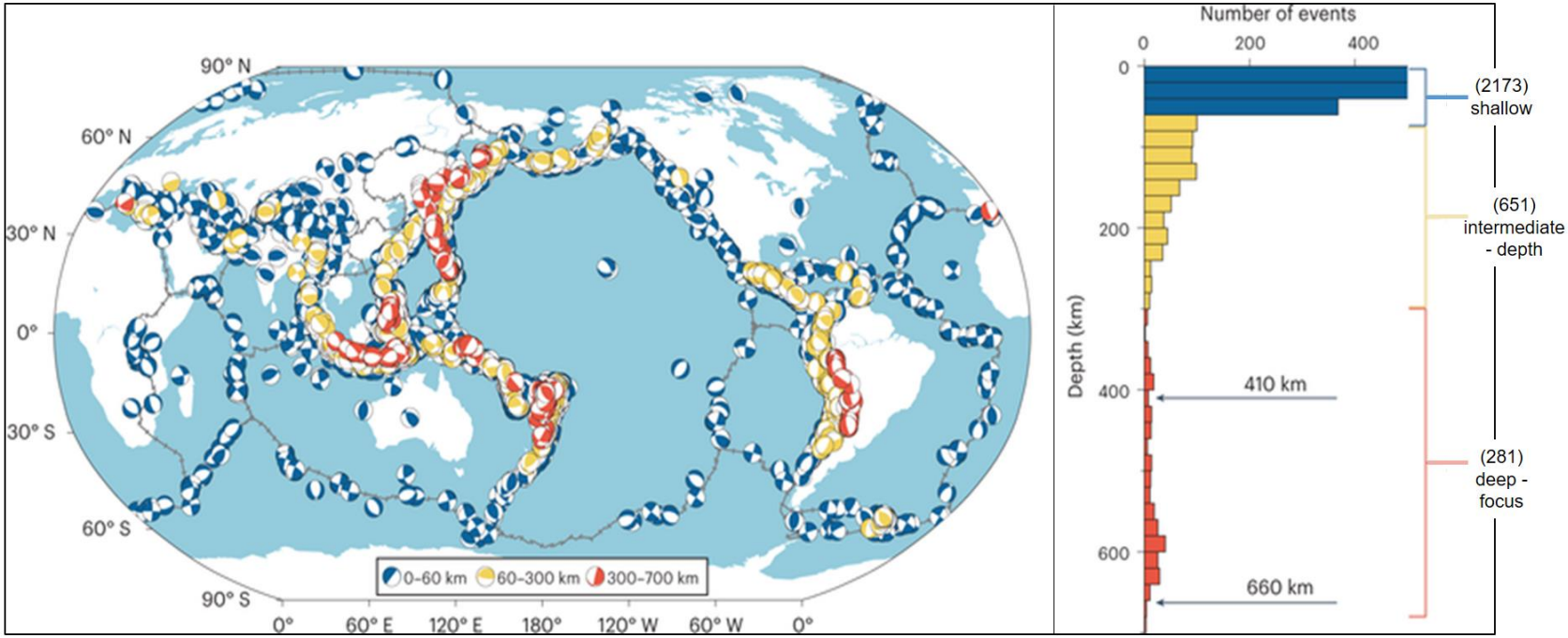

Distribution of earthquakes by depth and total number of earthquakes in each category

Fig. 2.2A	Fig. 2.2B

© Anglican High School Humanities Department 2024

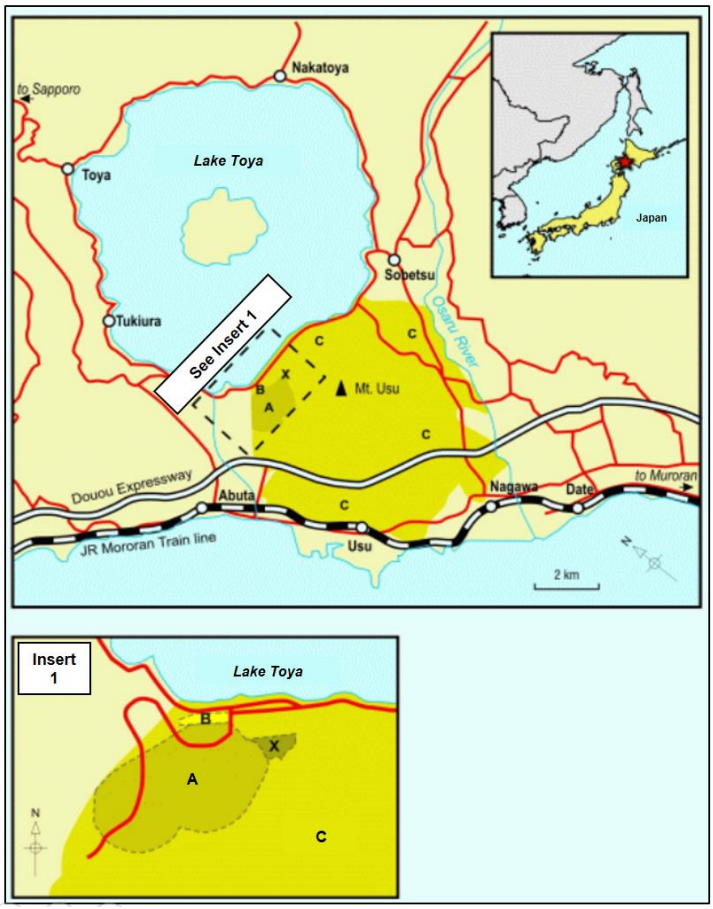

Fig. 2.3A for Question 2

Land use zoning map for areas around Mt. Usu in Japan after its eruption in 2000

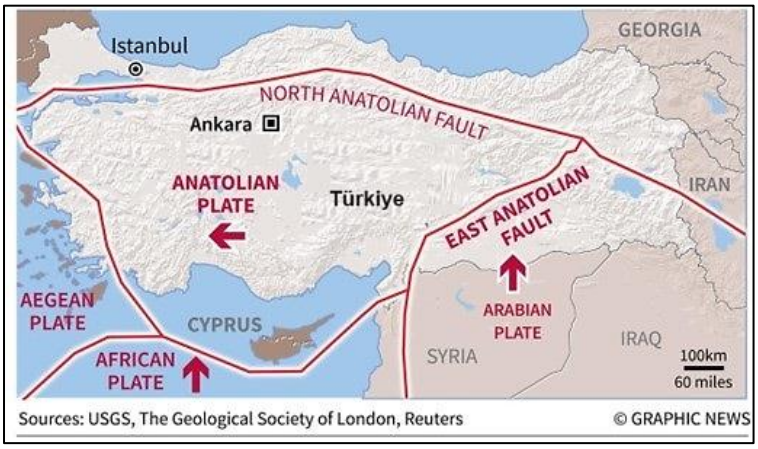

Fig. 2.4A for Question 2

Locations of Istanbul and Ankara, two cities in Türkiye

© Anglican High School Humanities Department 2024

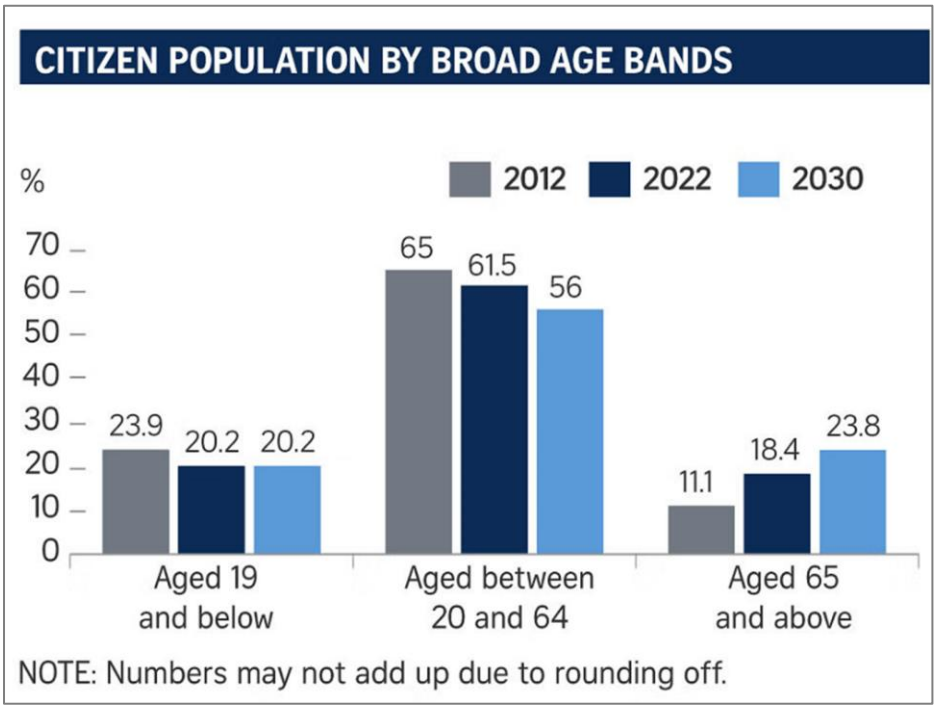

Fig. 3.1 for Question 3

Copyright Acknowledgements:

Question 1 Fig. 1.1	https://www.hdb.gov.sg/community/creating-vibrant-places/Community-Participatory-Project
Question 1 Fig. 1.2	https://www.gov.uk/government/statistics/reported-road-casualties-great-britain-annual-report-2022/reported-road-casualties-great-britain-annual-report-2022
Question 1 Fig. 1.3	https://coralworldvi.com/the-importance-of-coral-reefs/
Question 2 Fig. 2.1	https://quizlet.com/676396967/ch08-earthquakes-smartwork-flash-cards/
Question 2 Fig. 2.2A, 2.2B	https://www.researchgate.net/figure/Global-and-depth-distributions-of-3-675-moment-magnitude-Mw55-shallow_fig1_370442514
Question 2 Fig. 2.3	Adapted from: https://trauma.massey.ac.nz/issues/2010-1/becker.htm
Question 2 Fig. 2.4	https://www.thehindu.com/sci-tech/science/explained-why-were-the-turkey-earthquakes-so-deadly/article66498307.ece
Question 3 Fig. 3.1	https://static1.straitstimes.com.sg/s3fs-public/articles/2022/09/27/4-ONLINE-220927---AnnualPopulationReport%20%283%29.jpg?VersionId=QCSX6rH75DdFGIevITVkPXNLc27NjCrV
Question 3 Fig. 3.2	https://psdchallenge.psd.gov.sg/images/default-source/challenge-library/ideas/deep-dive/strengthening-singapore-s-food-security/food-security-02-720x300.jpg
Question 3 Fig. 3.3	https://www.mof.gov.sg/singapore-public-sector-outcomes-review/citizens/quality-and-sustainable-living/environment-and-sustainability
Question 3 Fig. 3.4	https://www.edb.gov.sg/en/business-insights/insights/singapore-flexes-its-standing-as-asias-technology-capital.html