ST ANDREW'S JUNIOR COLLEGE

Preliminary Examinations
Higher 2

Geography **9730/01**
Paper 1 Physical Geography

31 August 2016

3 hrs

Insert 1

READ THESE INSTRUCTIONS FIRST

This Insert contains all the Figures referred to in the questions.

This document consists of **4** printed pages.

[Turn Over]

Fig. 1 for Question 1

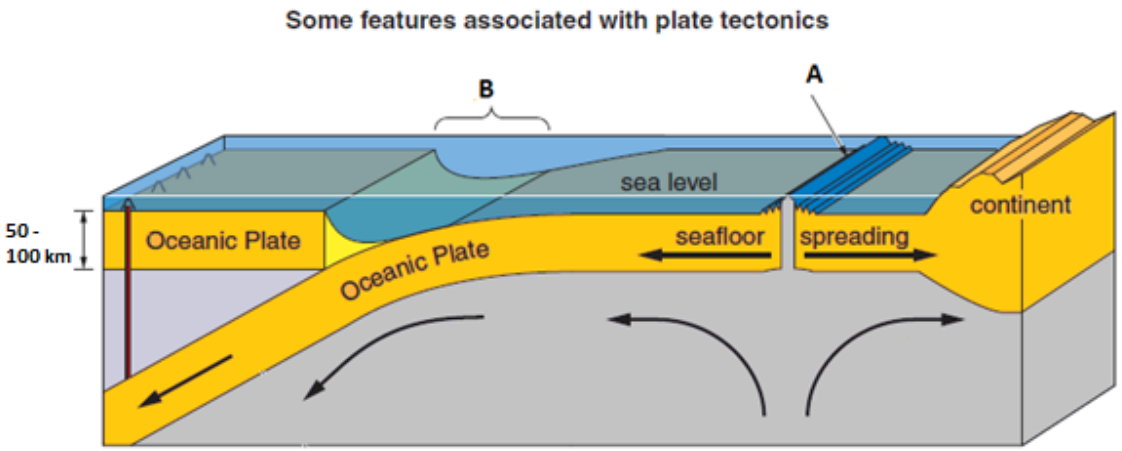

Fig. 2 for Question 2

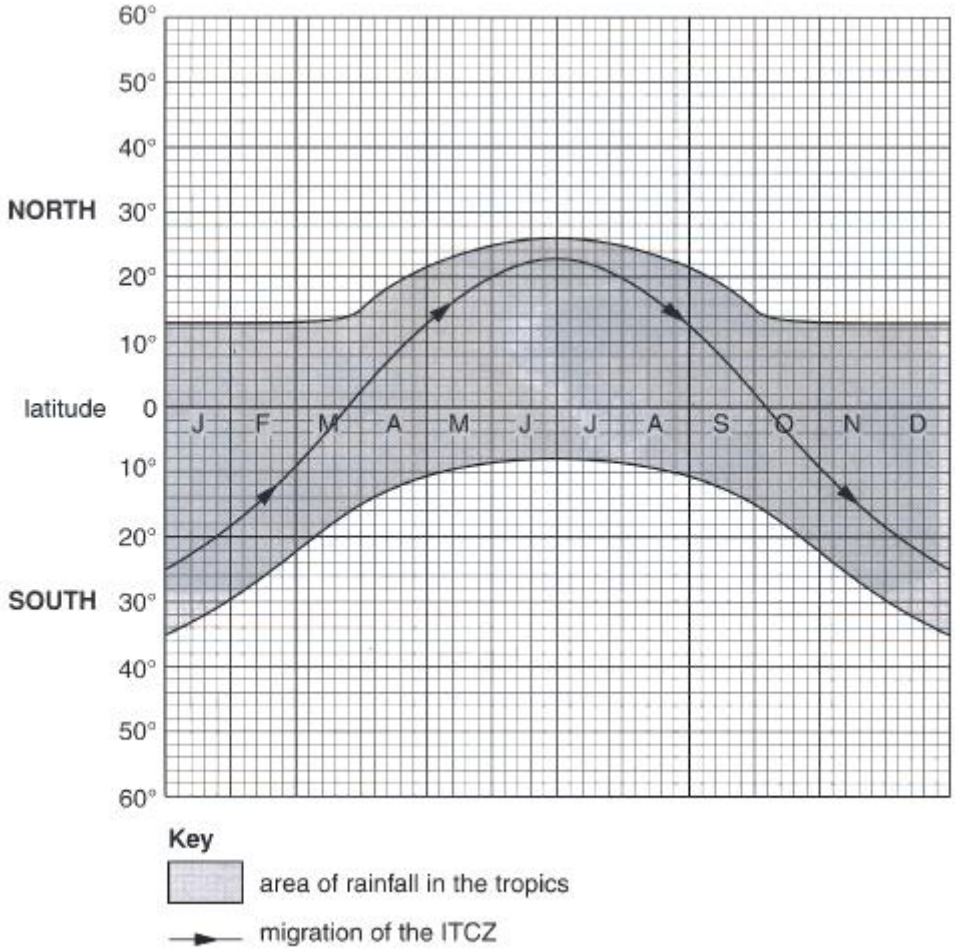

Fig. 3 for Question 3

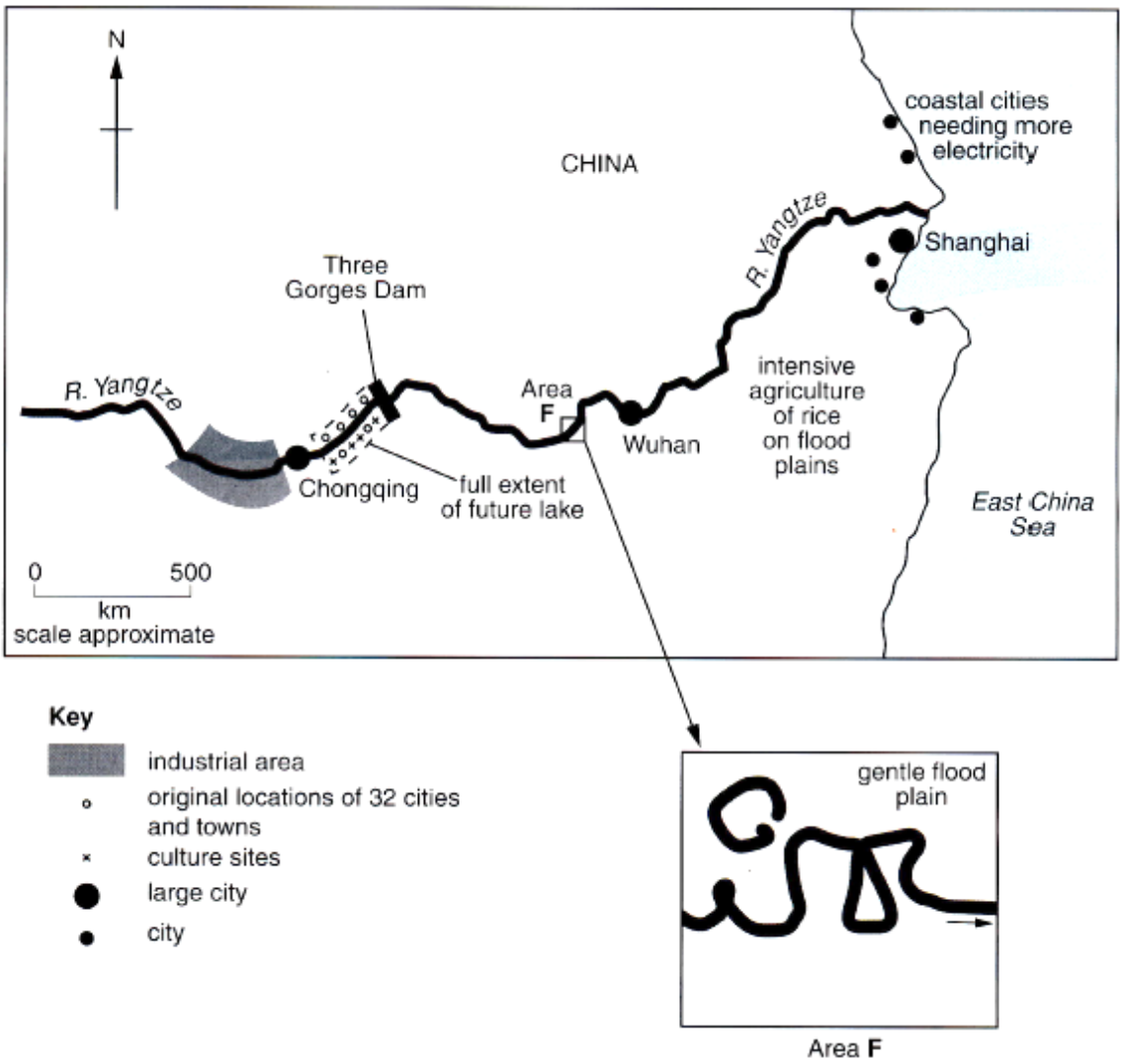

Fig. 4 for Question 4

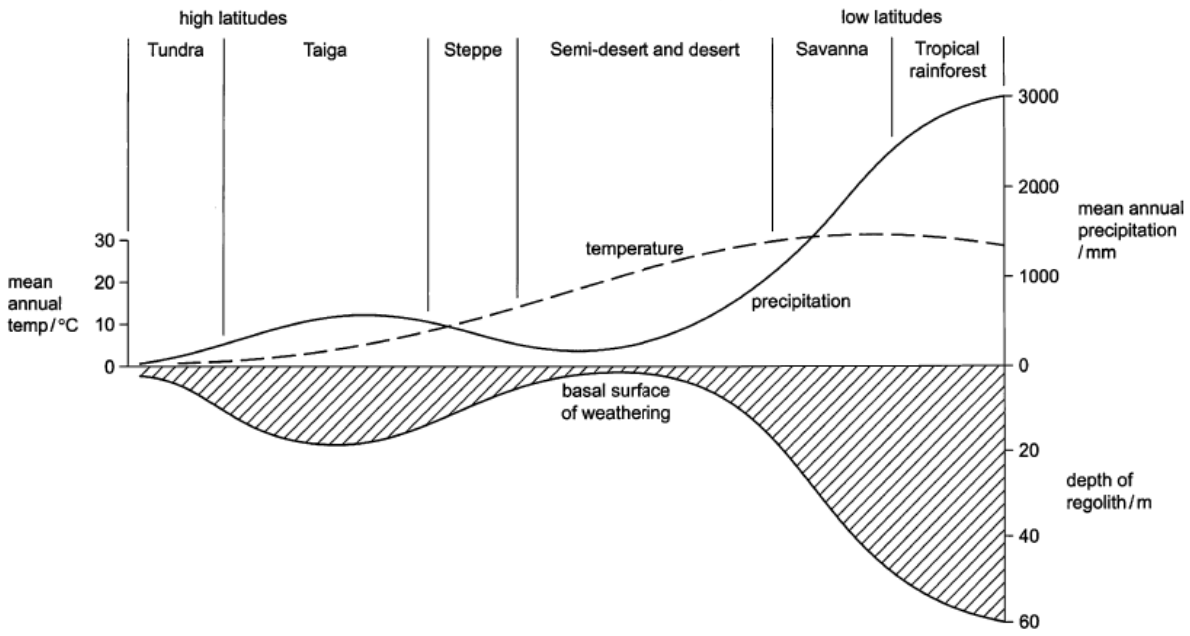
high latitudes
low latitudes
Tundra
Taiga
Steppe
Semi-desert and desert
Savanna
Tropical rainforest
mean annual temp/°C
30
20
10
0
temperature
precipitation
basal surface of weathering
3000
2000
1000
0
20
40
60
mean annual precipitation /mm
depth of regolith/m