ANDERSON JUNIOR COLLEGE

JC2 H2 Geography
Preliminary Examination 2008

GEOGRAPHY **9730/ 01**
Higher 2

Paper 1 Physical Geography

INSERT

Wednesday **10 September 2008** **1.00 pm – 4.00 pm** **3 hours**

READ THESE INSTRUCTIONS FIRST

This insert contains all the Figures referred to in the question paper.

This insert consists of 6 printed pages.

[Turn Over

Fig. 1 for Question 1

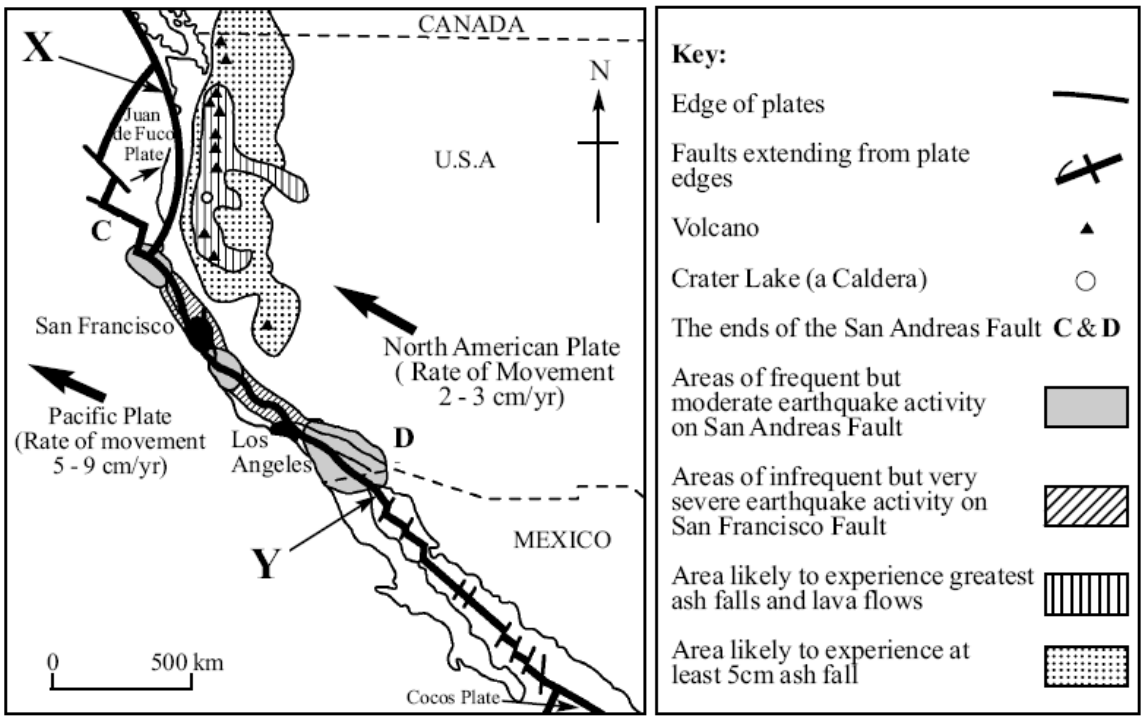

Fig. 2 for Question 2

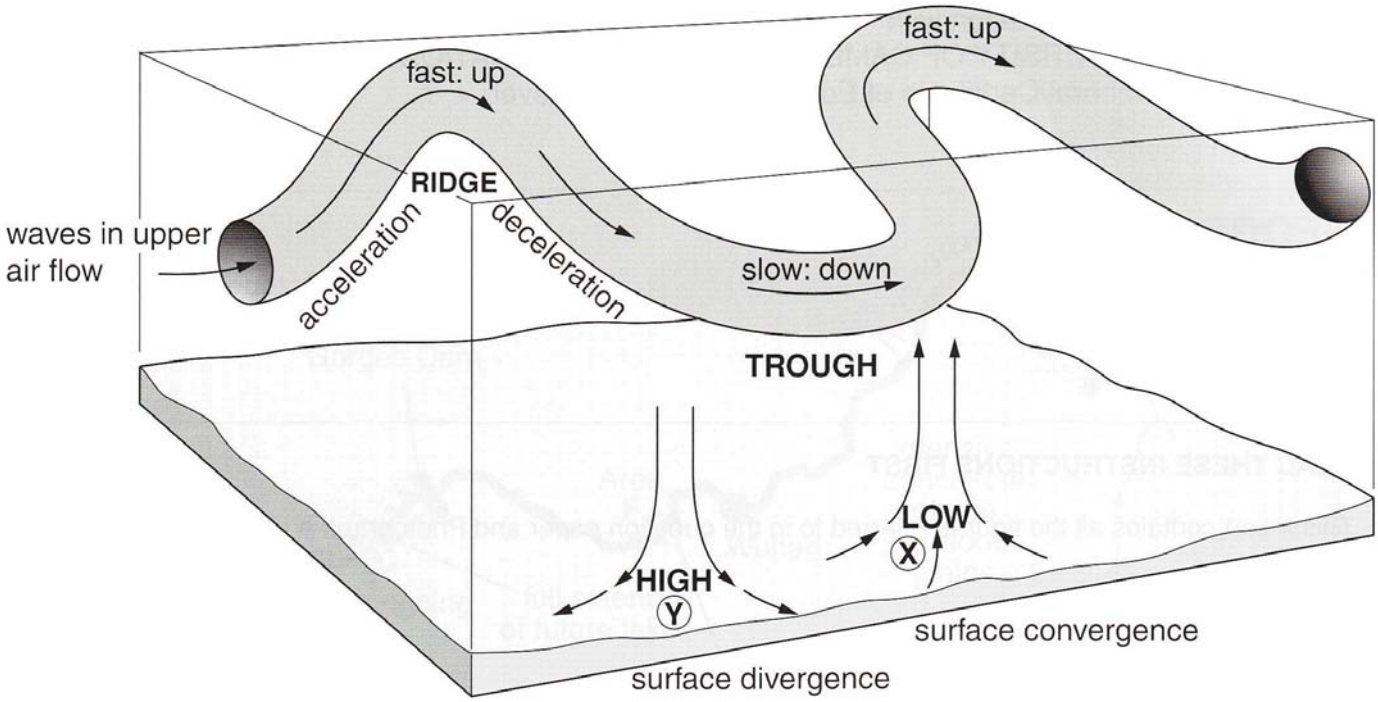

Fig. 3 for Question 3

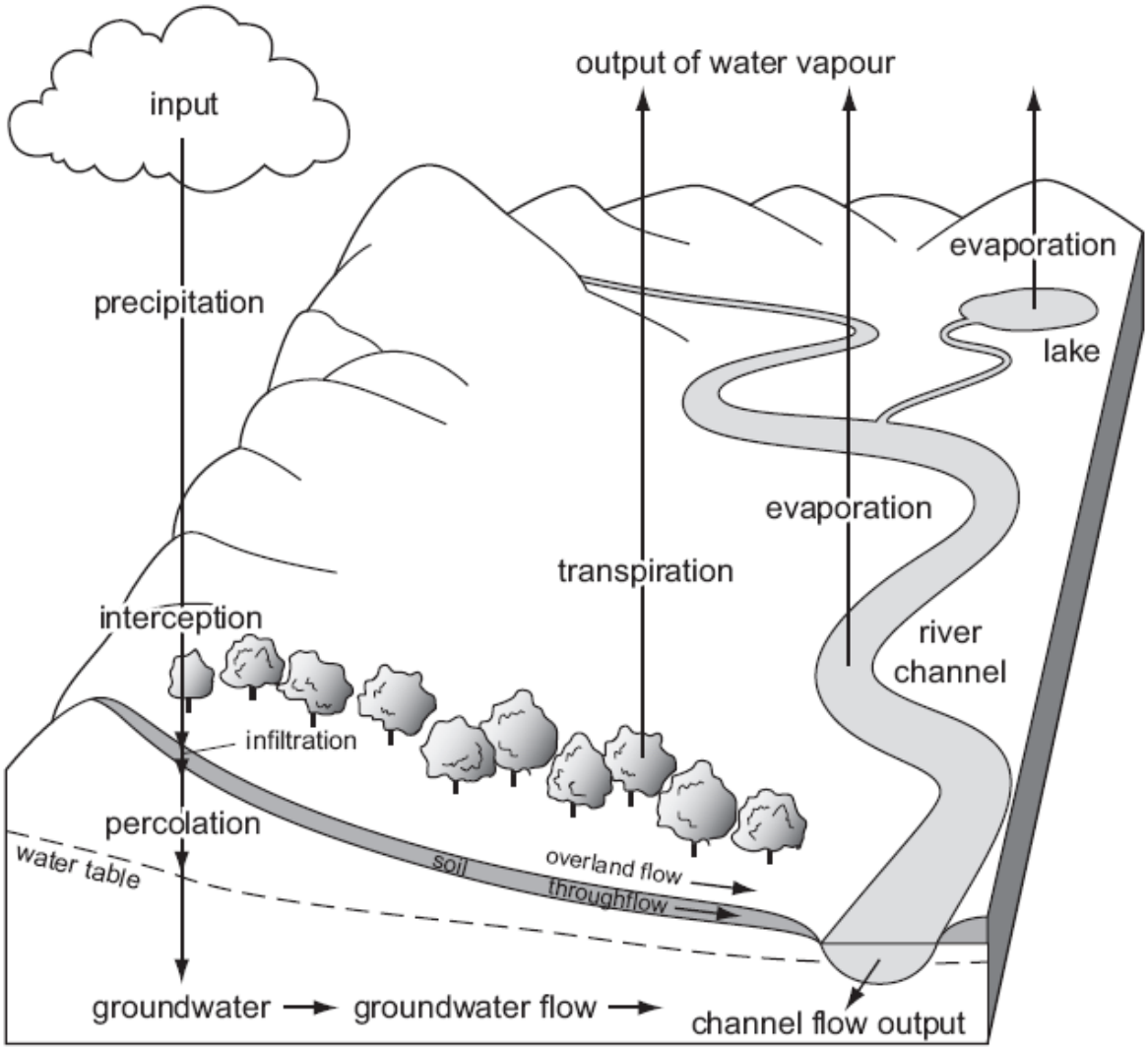

Table 1 for Question 4

Fatalities resulting from some major mass movements

year	location	cause of mass movement	fatalities
1920	China	earthquake	200 000
1945	Japan	tropical cyclone	1 200
1970	Peru	earthquake	70 000
1985	Colombia	volcanic eruption	23 000
1987	Ecuador	earthquake	1 000
1994	Haiti	tropical cyclone	1 200
2006	Philippines	tropical cyclone	1 000

Fig. 4 for Question 4

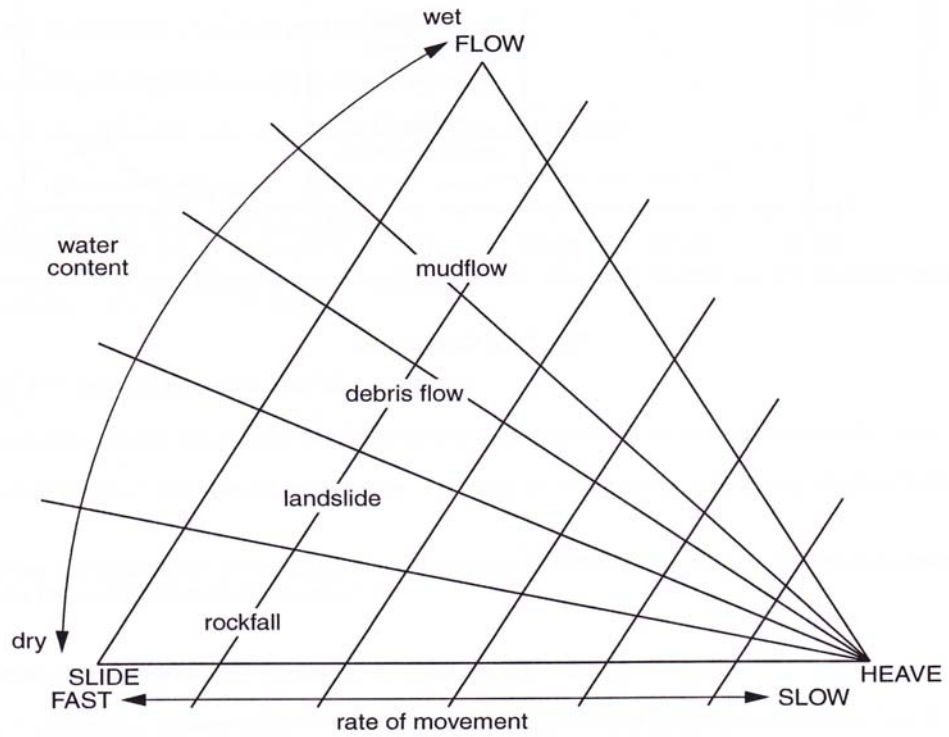

Fig. 5 for Question 5 EITHER

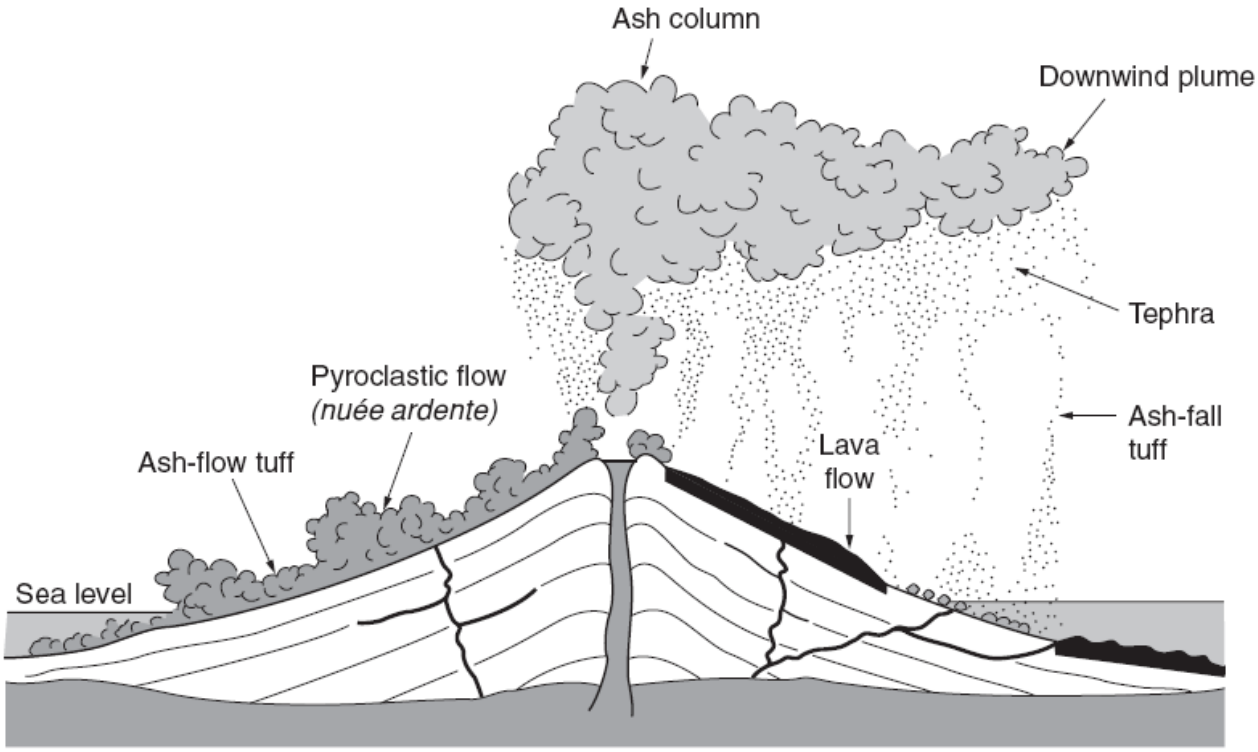