MERIDIAN JUNIOR COLLEGE
JC 2 PRELIMINARY EXAMINATION 2013
Higher 2

H2 Geography 9730/01

Paper 1 Physical Geography **19 Sep 2013**

Insert

3 Hours

READ THESE INSTRUCTIONS FIRST

This Insert contains the Photograph and all the Figures referred to in the questions.

This document consists of 5 printed pages and 2 blank pages.

Photograph A for Question 1

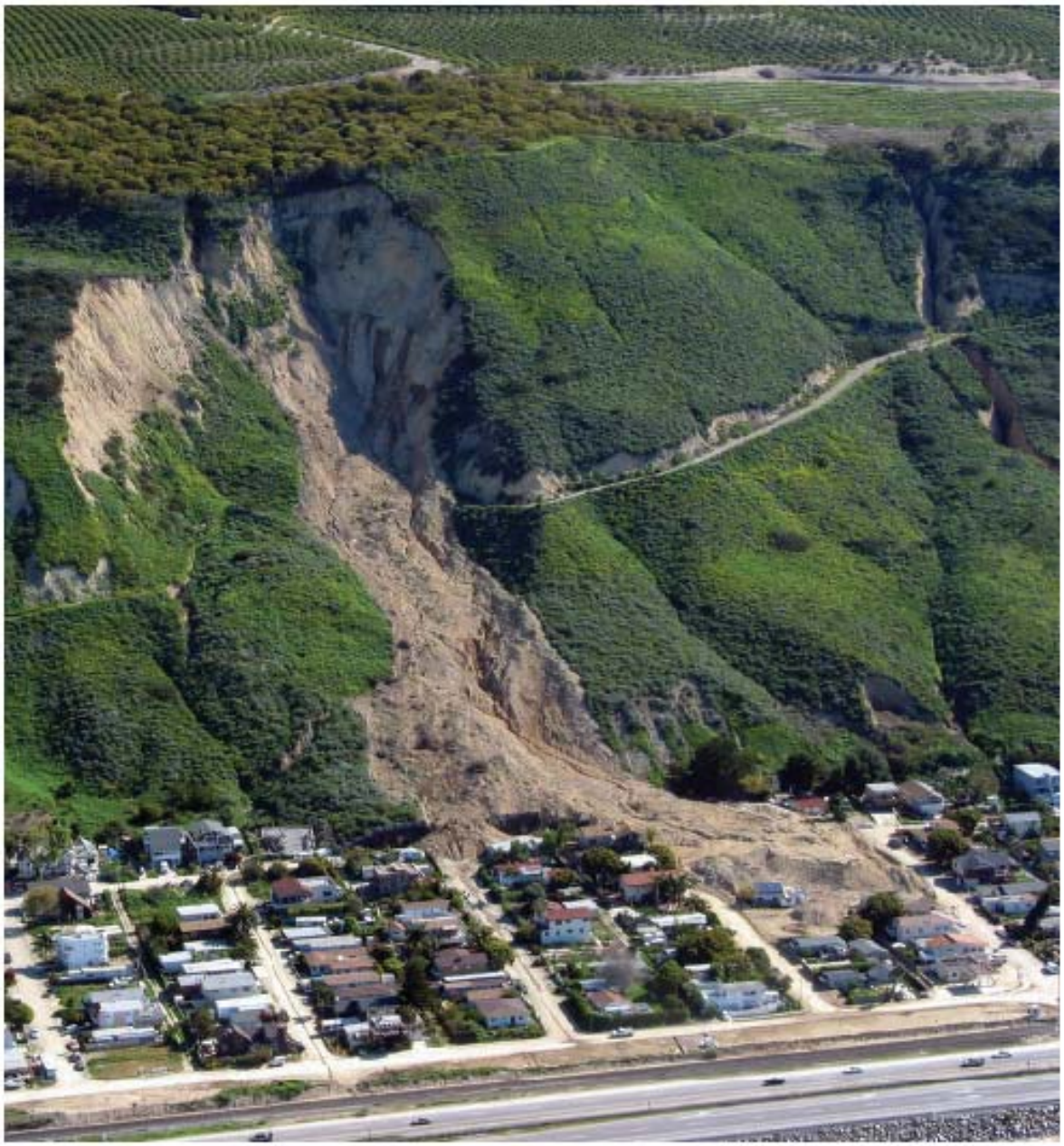

Fig. 1 for Question 2

Incoming solar radiation (insolation) at the earth's surface

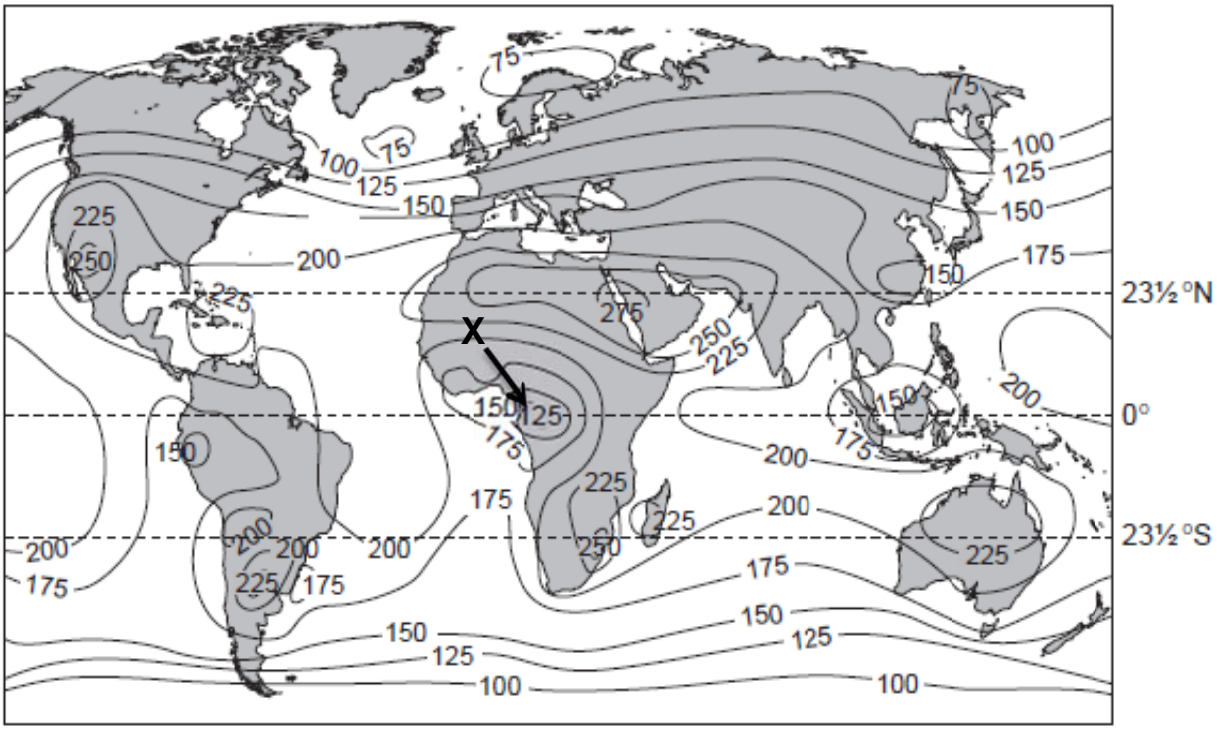

The higher the insolation value, the greater the average annual solar radiation.
Insolation values as measured on a horizontal surface at ground level in watts / m².

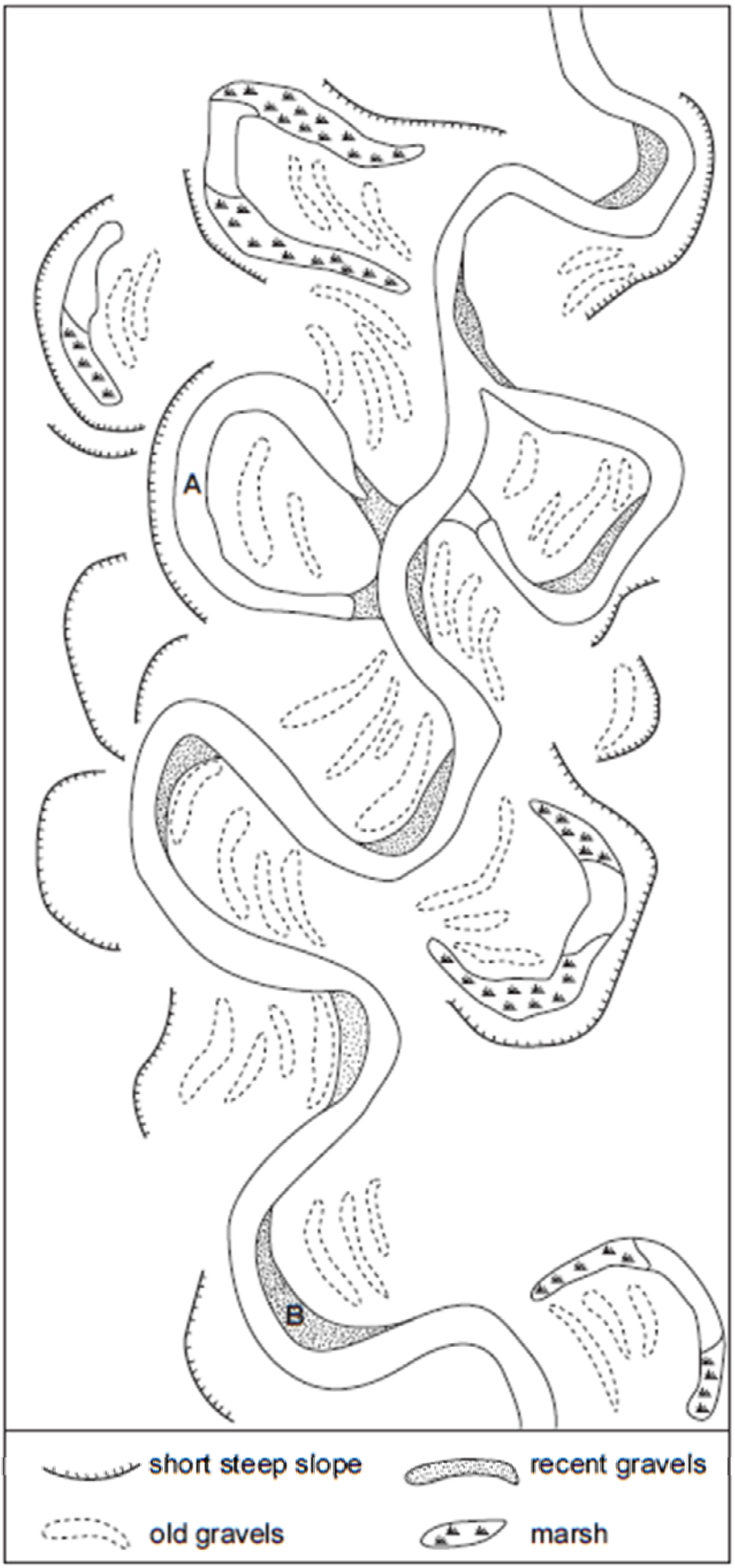

Fig. 2 for Question 3

Features of a channel along a river valley

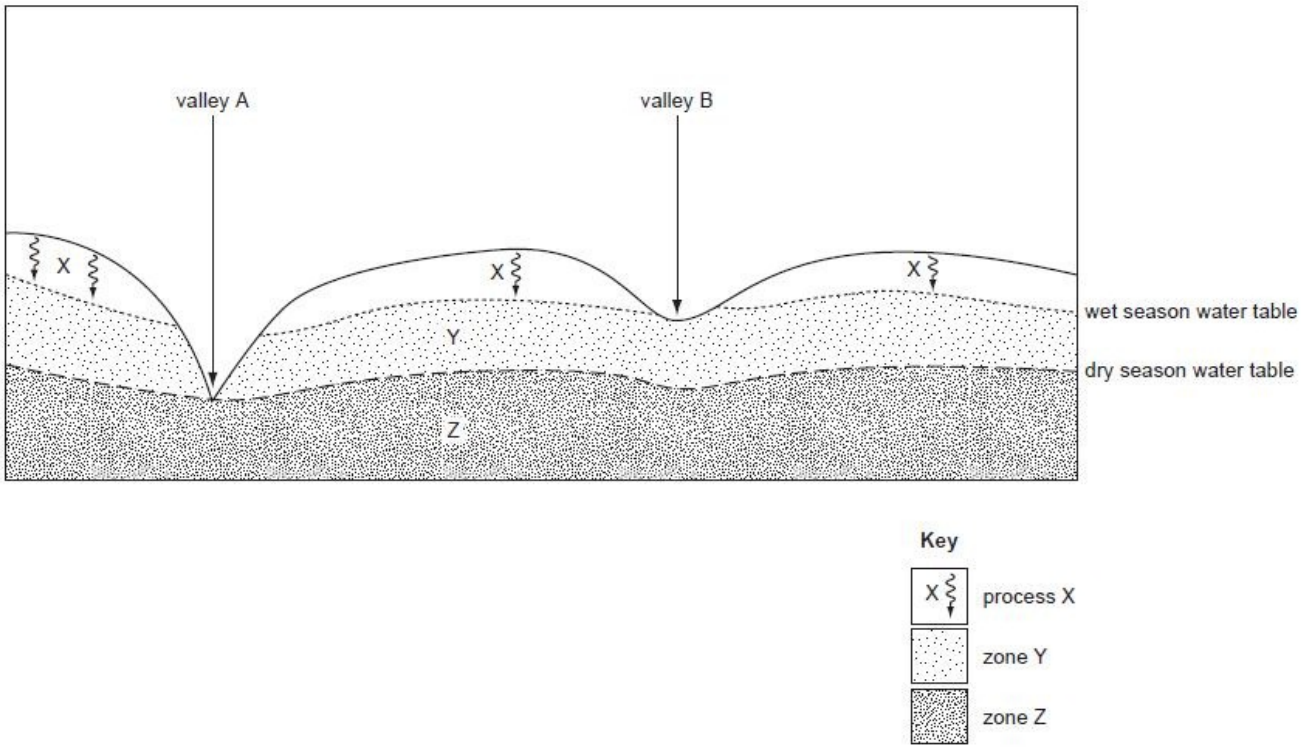

Fig. 3 for Question 4

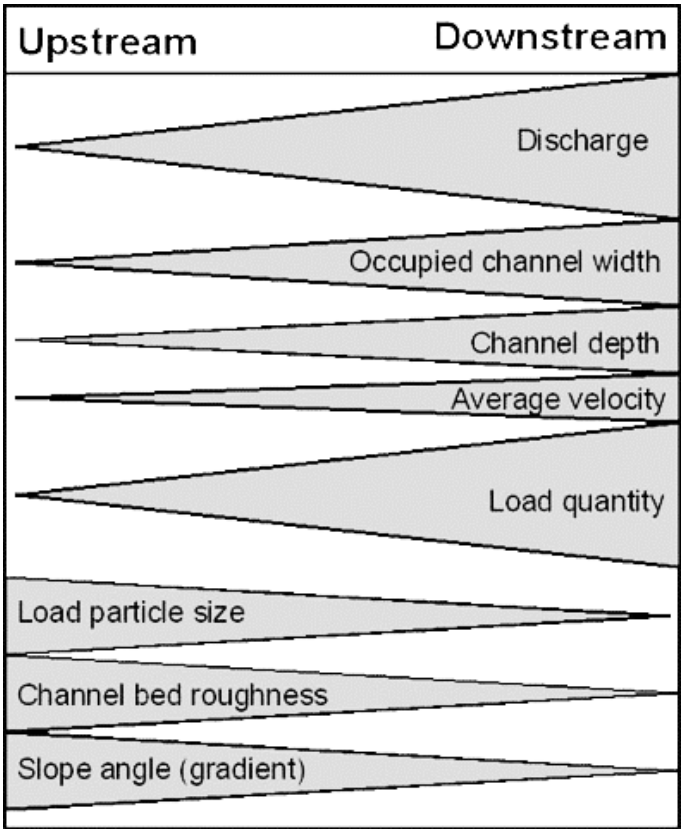

Fig. 4 for Question 7 Or (a)

Bradshaw's Model