CATHOLIC JUNIOR COLLEGE
PRELIMINARY EXAMINATION 2008

GEOGRAPHY **9730/01**
Higher 2

Paper 1 08 September 2008
0800 – 1100 hrs
3 hours

INSERT

READ THESE INSTRUCTIONS FIRST

This Insert contains all the Figures referred to in the questions.

This document consists of **5** printed pages

Table 1 for Question 1

Human Development Index (HDI) in 2005 for 15 countries

Country	HDI
Japan	0.953
United Kingdom	0.946
Saudi Arabia	0.812
Malaysia	0.811
Brazil	0.8
Thailand	0.781
Dominican Republic	0.779
Turkey	0.775
South Africa	0.674
India	0.619
Nigeria	0.47
Malawi	0.437
Chad	0.388
Mali	0.38
Guinea-Bissau	0.374

Source: Human Development Report 2007/2008

Figure 1A, 1B and 1C for Question 2

Age-sex structure of the Philippines in 2000, 2025 and 2050

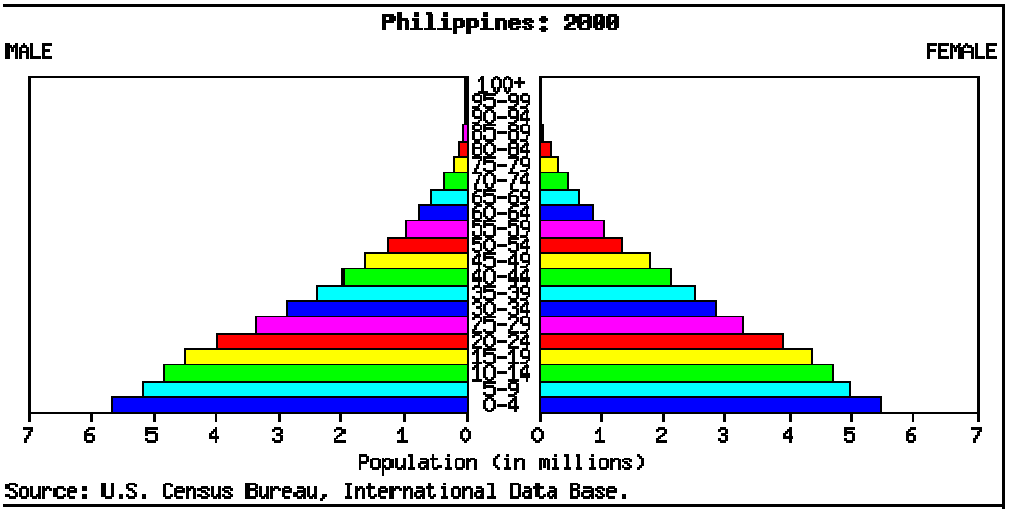

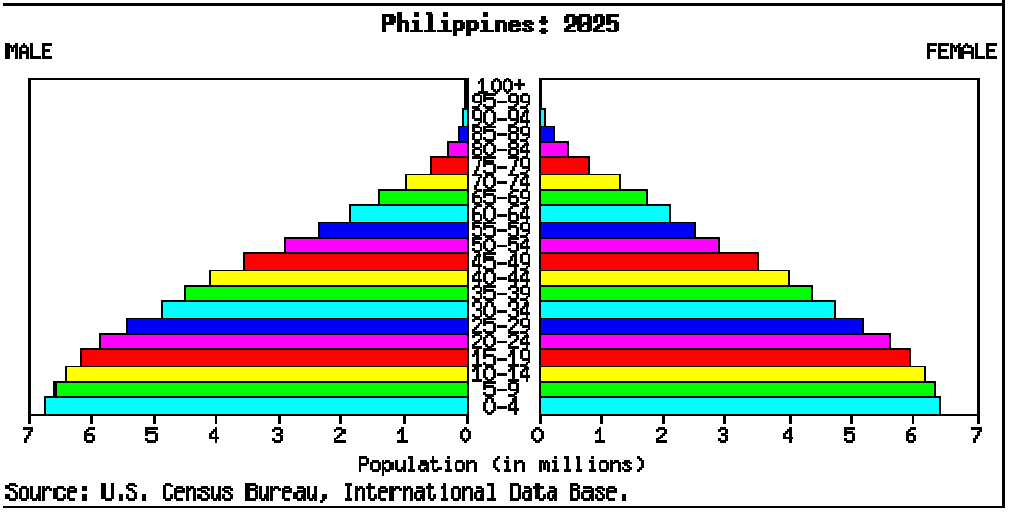

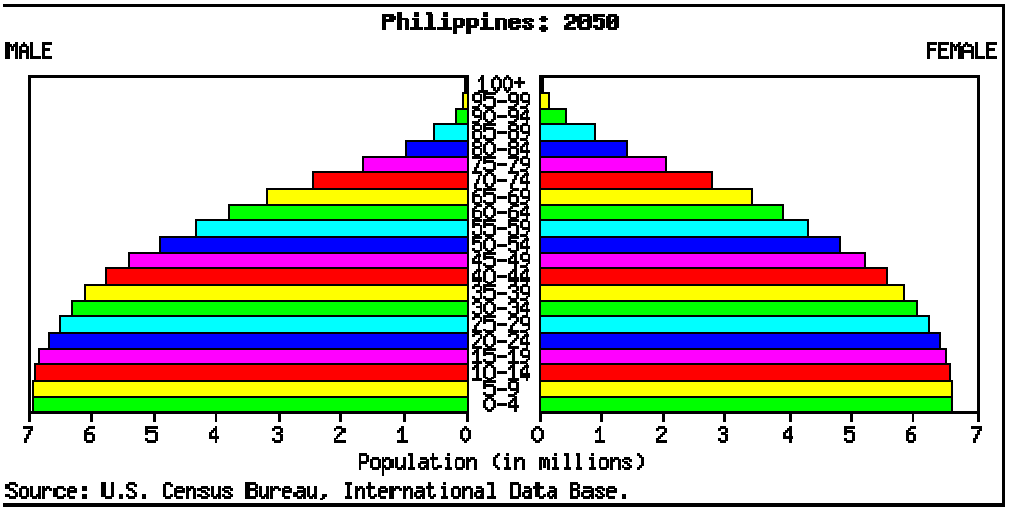

Figure 2 for Question 3

Land-use Map of Barcelona

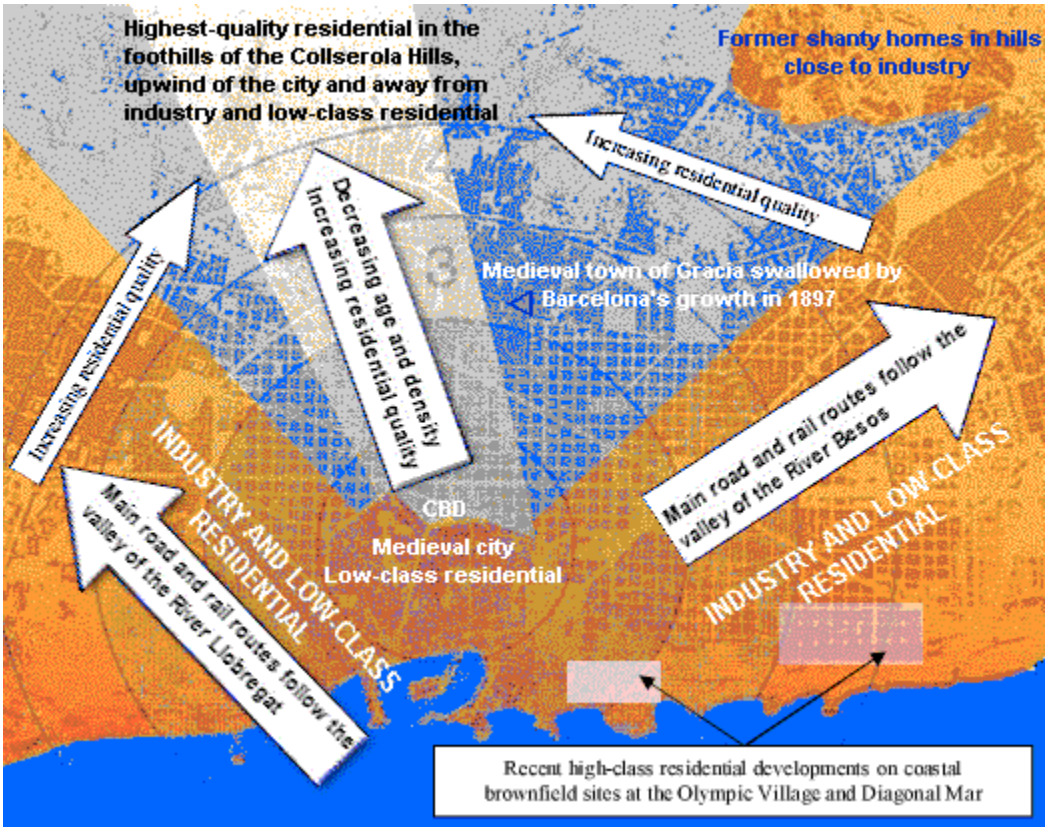

Source: Unknown

Figure 3 for Question 4

Population Growth of 13 Fastest Growing Urban Areas from 2006 to 2020

Rank	City/Urban area	Country	Average annual growth 2006 to 2020, in %
1	Beihai	China	10.58
2	Ghaziabad	India	5.20
3	Sana'a	Yemen	5.00
4	Surat	India	4.99
5	Kabul	Afghanistan	4.74
6	Bamako	Mali	4.45
7	Lagos	Nigeria	4.44
8	Faridabad	India	4.44
9	Dar es Salaam	Tanzania	4.39
10	Chittagong	Bangladesh	4.29
30	Las Vegas	USA	3.45
76	Austin	USA	2.69
78	Atlanta	USA	2.64

Source: City Mayors: World's Fastest Growing Urban Areas