Class | Adm No

Candidate Name: _____

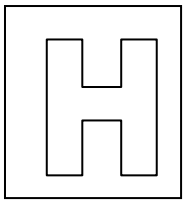

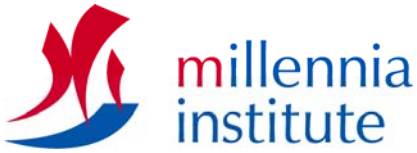

2015 Promotional Examination 2

Pre-university 2

GEOGRAPHY (HIGHER 1) **8812/01**

INSERT 1

31 Aug 2015

3 hours

INSTRUCTIONS TO CANDIDATES

This insert contains all the Figures, Table and Photographs referred to in the question paper.

This insert consists of 8 printed pages.

[Turn over

Fig. 1 for Question 1

Selected List of Recent Earthquakes in the Asia-Pacific Region

Year	Magnitude	Fatalities	Location
2004	9.1	227, 898	Off the Western Coast of Northern Sumatra, Indonesia
2008	7.9	87, 587	Eastern Szechuan, China
2003	8.3	11	Kuril Islands, Japan
2005	7.6	80, 361	Kashmir Region, Pakistan
2001	7.7	20, 023	Gujarat, India
2003	8.3	0	Hokkaido Region, Japan
2012	6.8	28	Northern Region, Myanmar
2012	6.7	51	Off the Coast of Negros Oriental, The Philippines
2015	7.8	9, 018	Nepal

Fig. 2 for Question 2

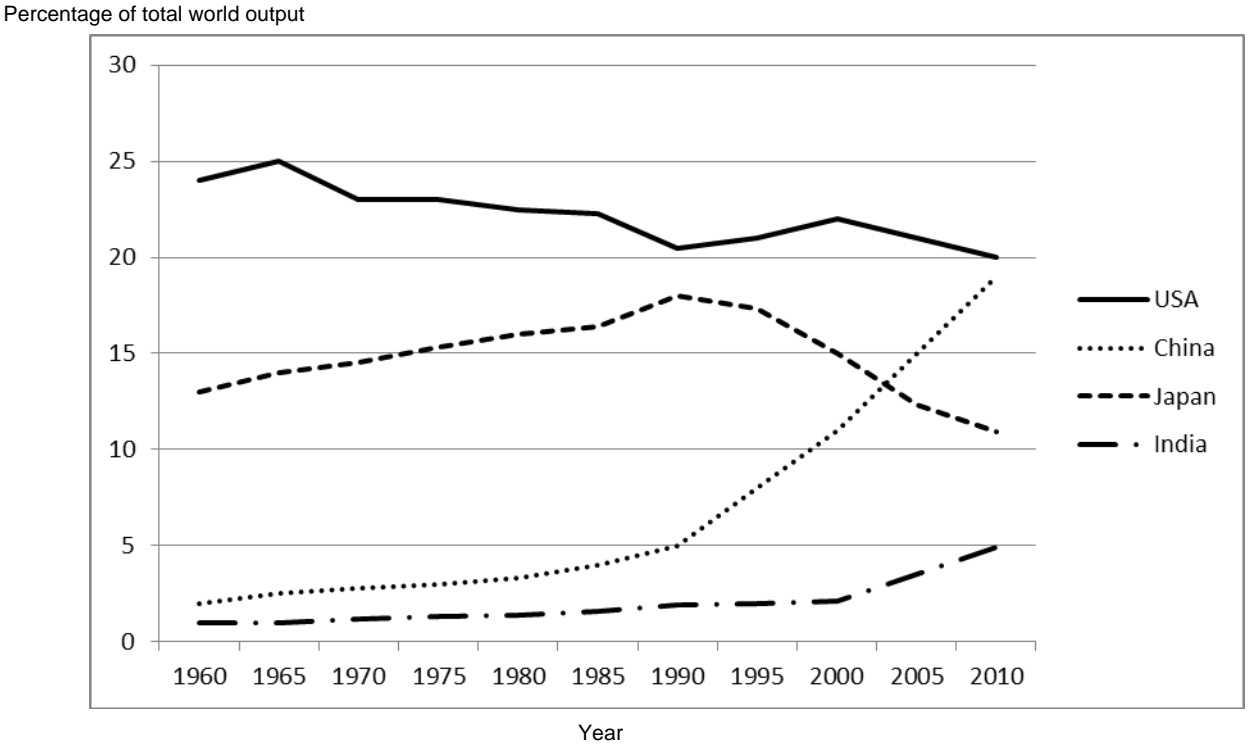

Fig. 3 for Question 3 EITHER

The plans and storm hydrographs of a drainage basin before and after a period of urbanisation

Manufacturing, Percentage (%) of Total World Output

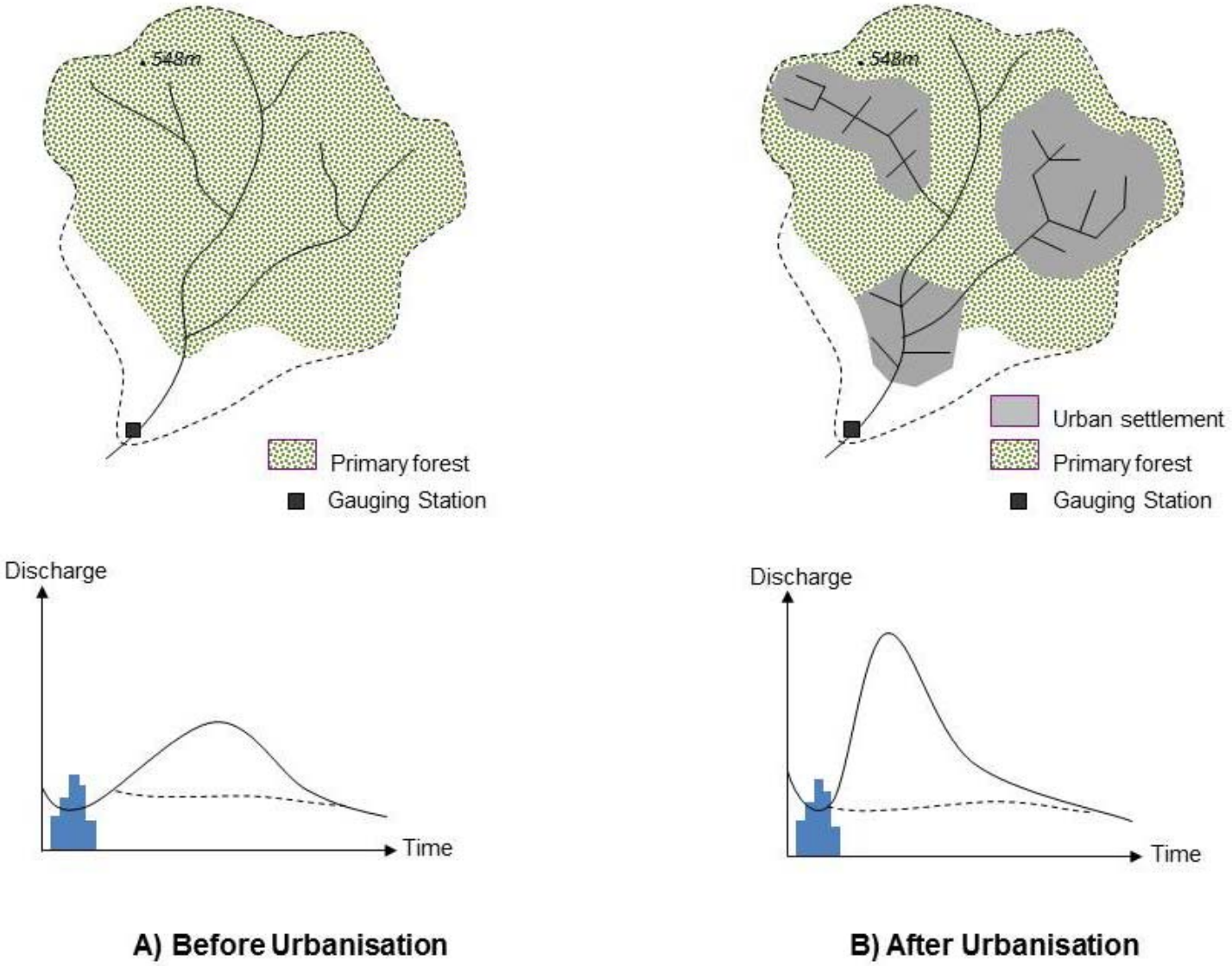

Fig. 4 for Question 3 OR

Refer to Fig. 4 in Insert 2.

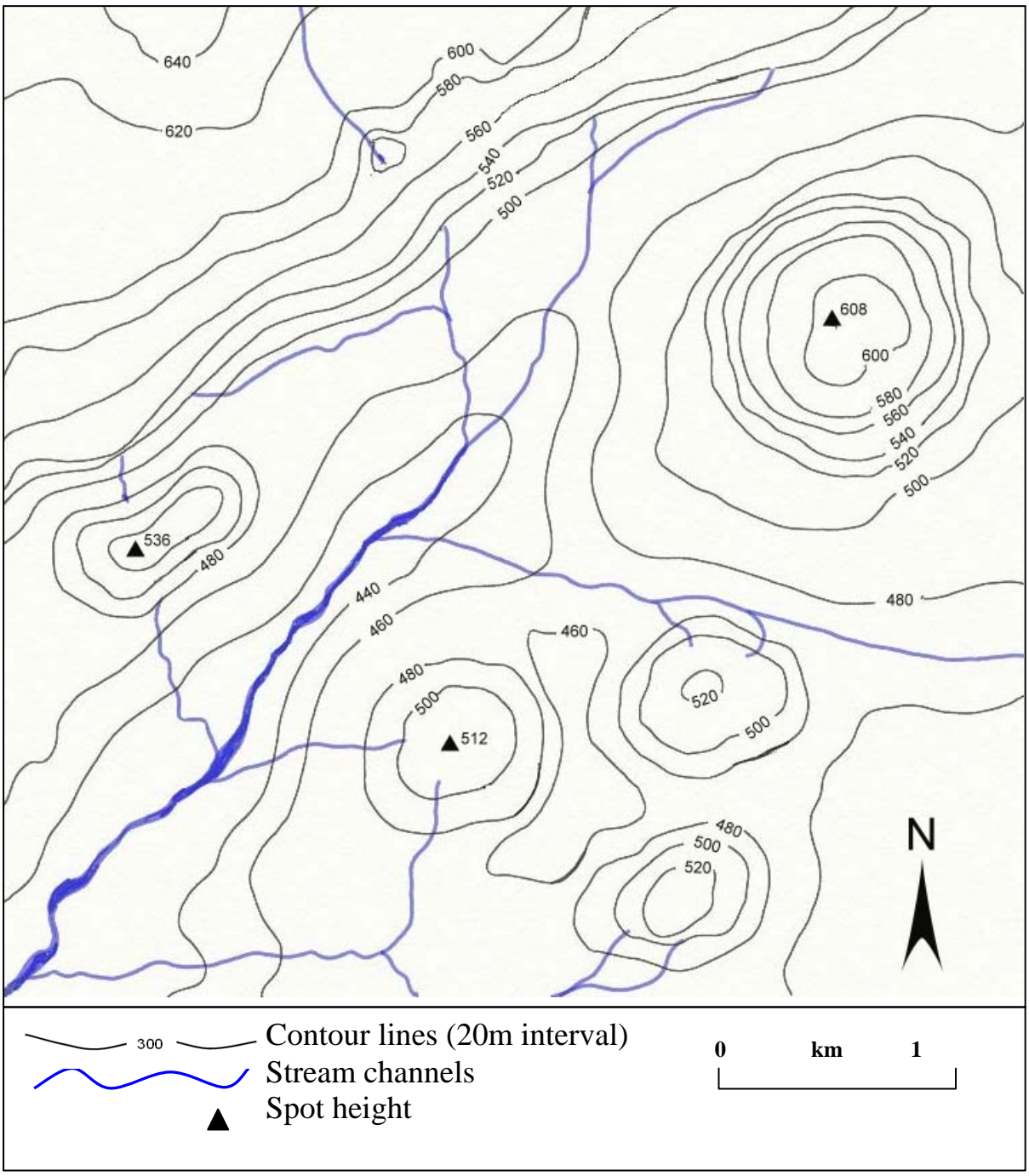

Fig. 5 for Question 4 EITHER

Topographical Map of Area X (Latitude 0.4°N)

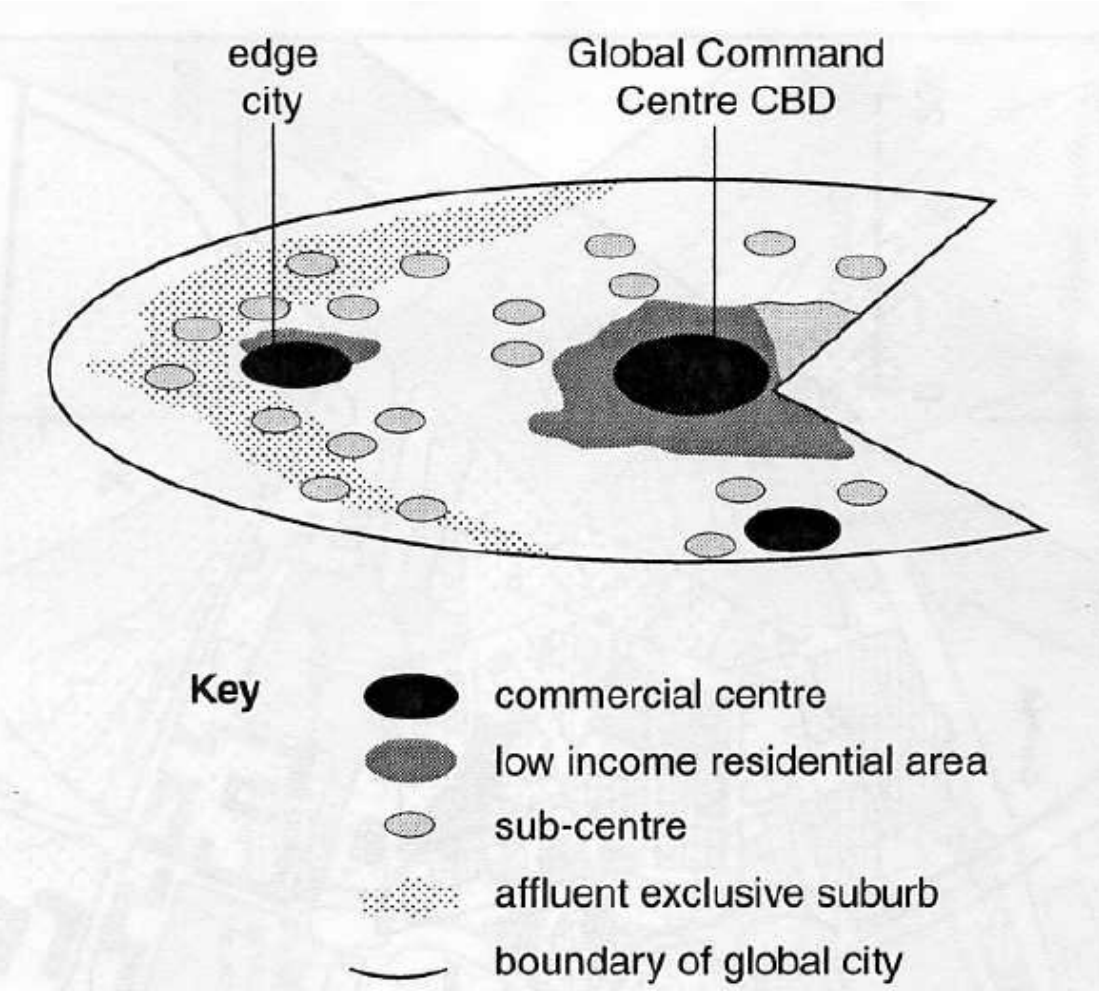

Fig. 6 for Question 4 OR

A model of the post-industrial global city

Photograph 7A and 7B for Question 5 OR

Photograph 7A

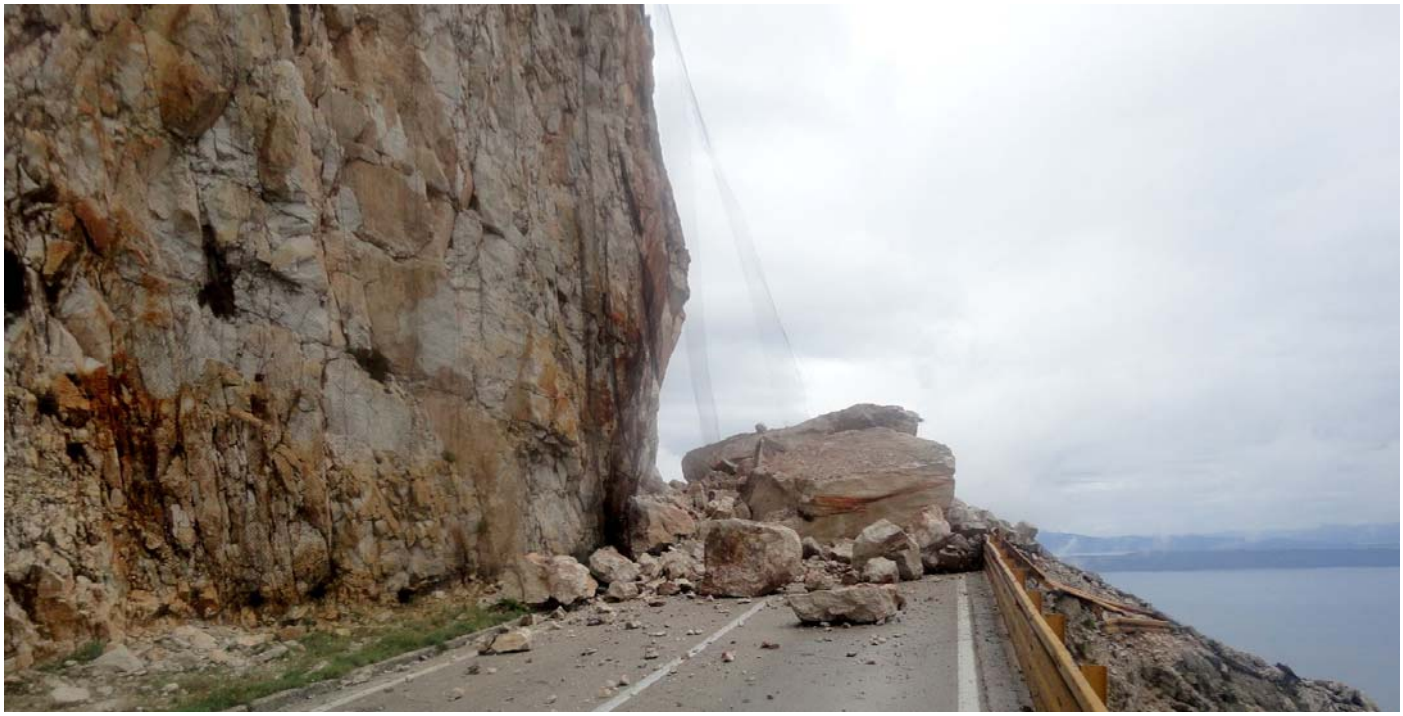

Photograph 7B

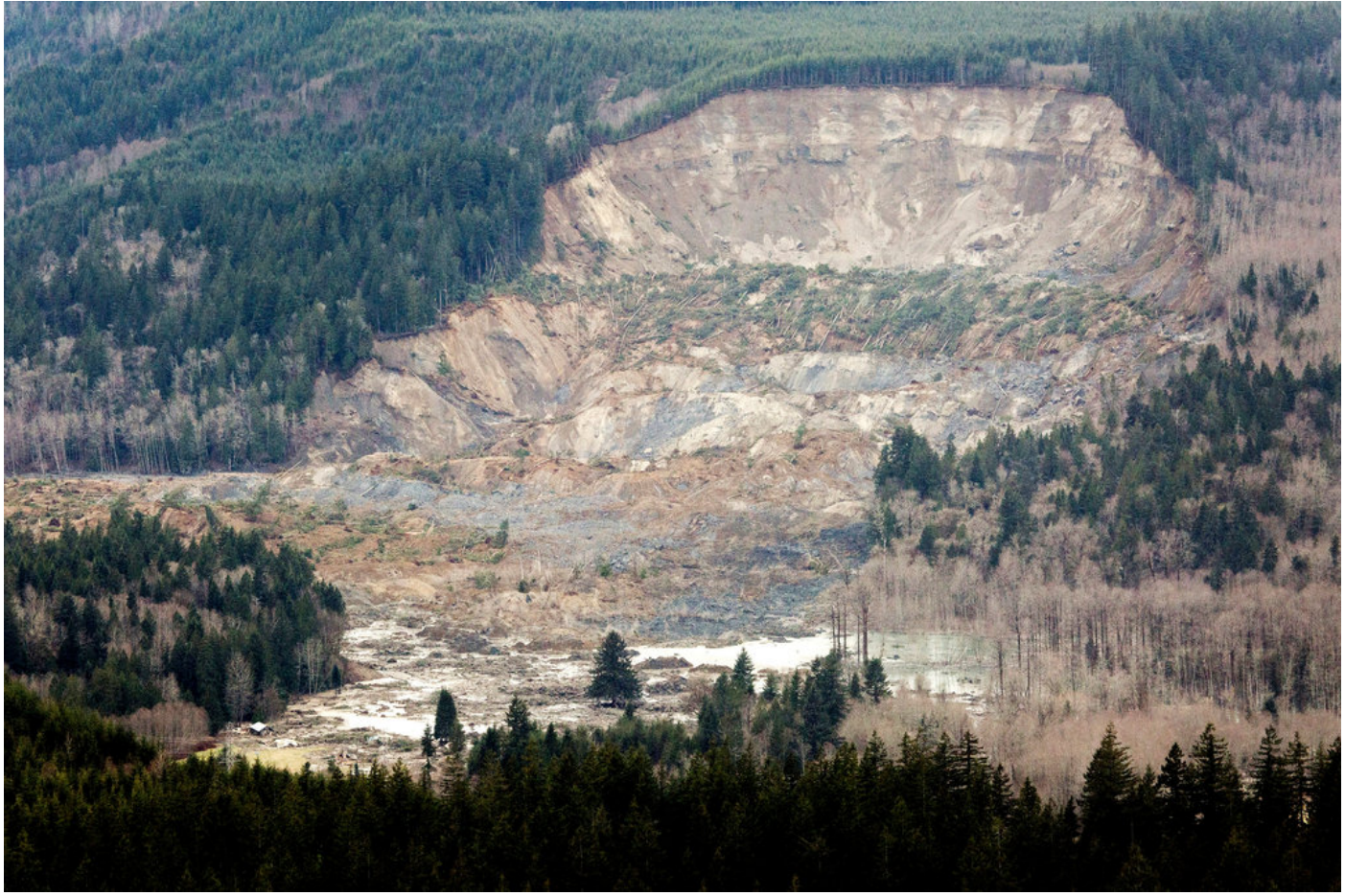

Fig. 8 for Question 8 OR
Urban and rural population in developed and less developed regions, 1950 – 2050.

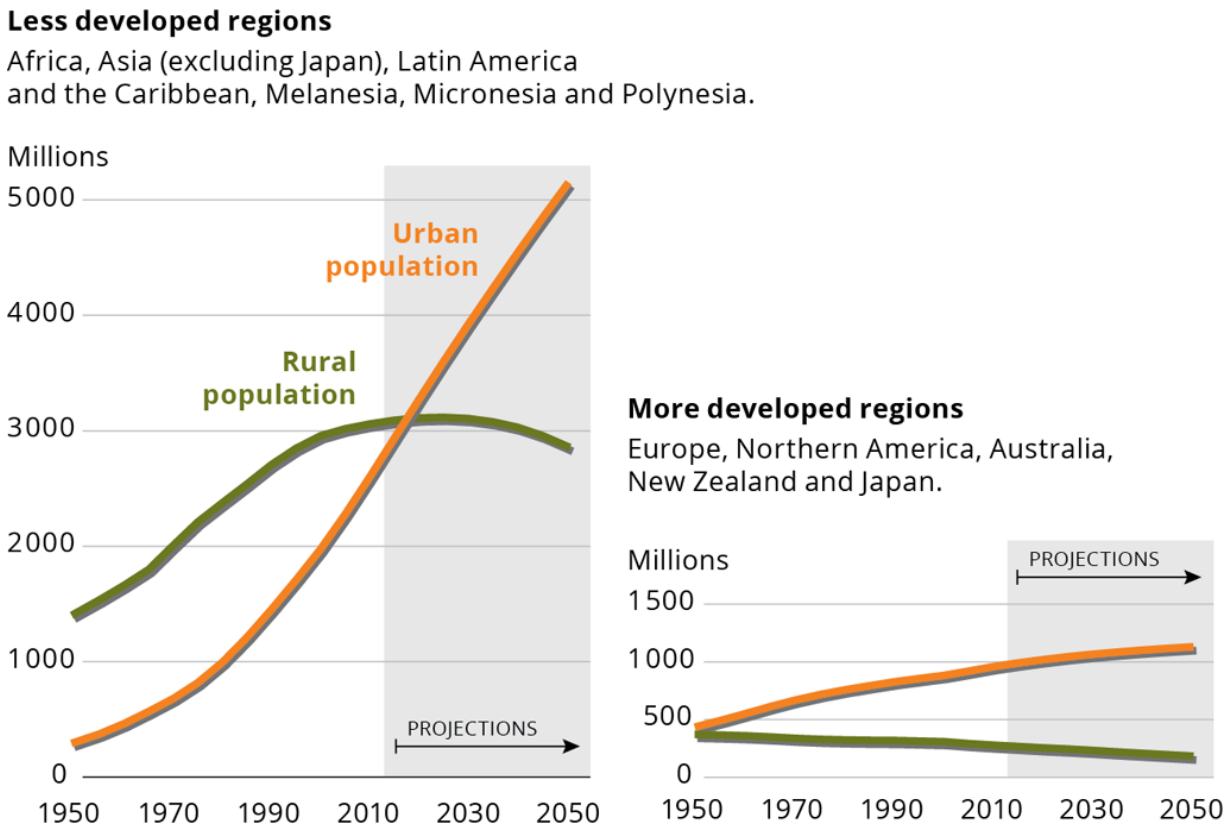

~ End of Insert ~~

Copyright Acknowledgements:

Question 1 Fig. 1	© John Goh @ MI
Question 2 Fig. 2	© John Goh @ MI
Question 3(EITHER) Fig. 3	© David Toh @ MI
Question 3(OR) Fig. 4	http://cronodon.com/PlanetTech/Cities_Structure.html (Last accessed 14 Aug 2015)
Question 4(EITHER) Fig. 5	© David Toh @ MI
Question 4(OR) Fig. 6	UCLES & MOE 2007
Question 5(OR) Photograph 7A	http://www.klizista-hr.com/wp-content/gallery/exibition/07_stupica_grosic.jpg (Last accessed 17 Aug 2015)
Question 5(OR) Photograph 7B	http://static01.nyt.com/images/2014/03/23/us (Last accessed 17 Aug 2015)
Question 8 (OR) Fig. 8	UN World urbanization prospects: The 2012 revision (Last accessed 17 Aug 2015)