H2

TAMPINES JUNIOR COLLEGE
PRELIMINARY EXAMINATION

CANDIDATE NAME	
CIVICS GROUP	1 2
TUTOR'S NAME	

GEOGRAPHY 9730/01

Paper 1 Physical Geography **Wednesday, 4 September 2013**

INSERT **3 hours**

READ THESE INSTRUCTIONS FIRST

This Insert contains all the Figures referred to in the questions.

This document consists of **5** printed pages and **1** blank page.

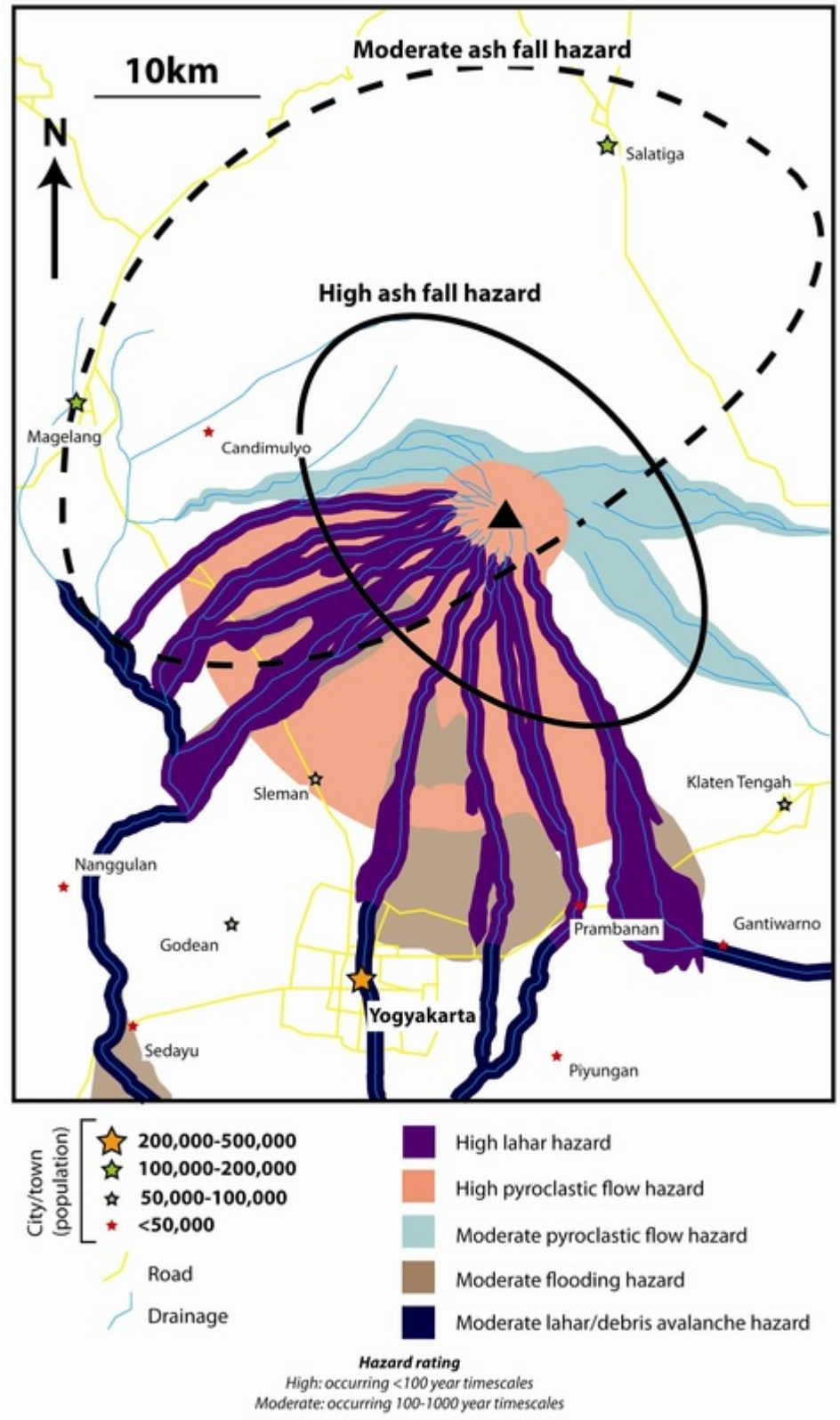

Fig. 1 for Question 1

Hazard map for Mount Merapi, Indonesia

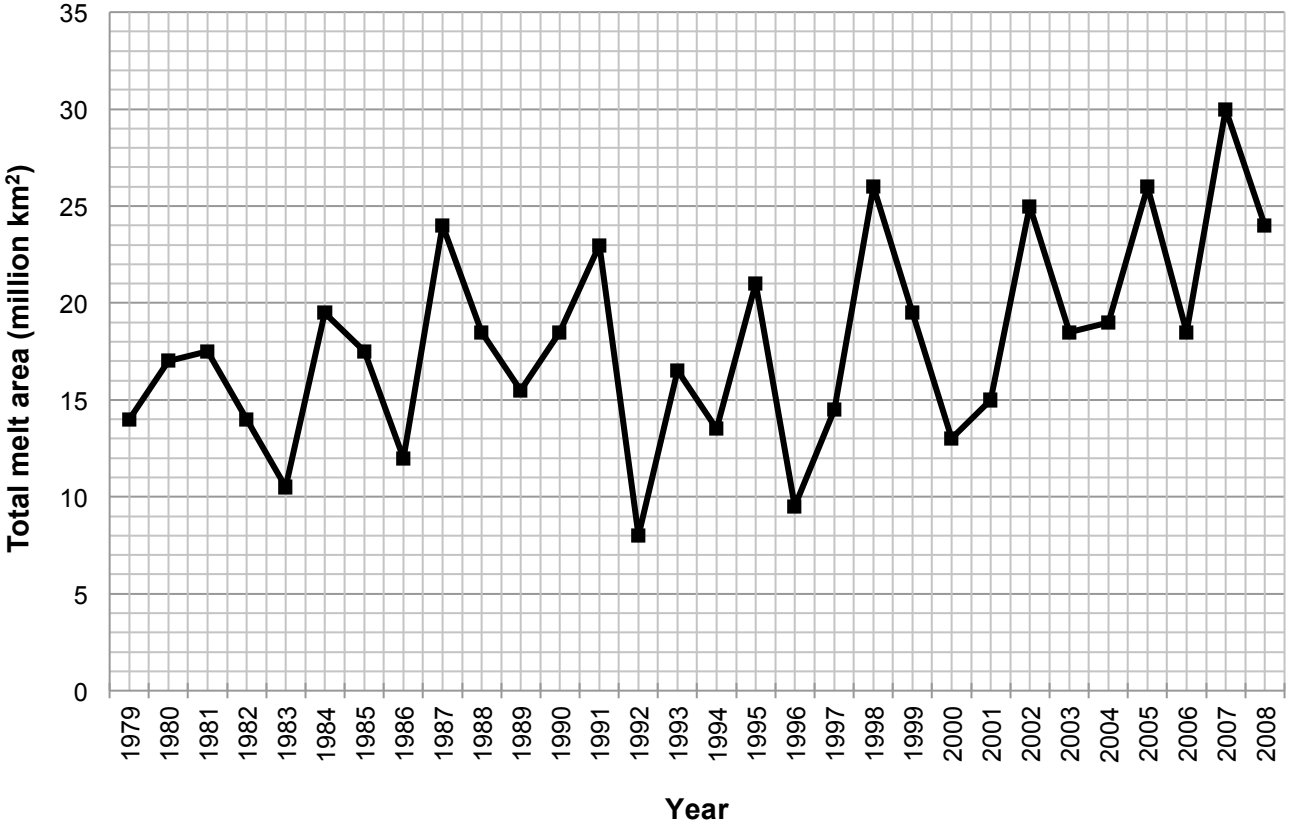

Fig. 2 for Question 2

Changes in the total melt area of the Greenland ice sheet, 1979-2008

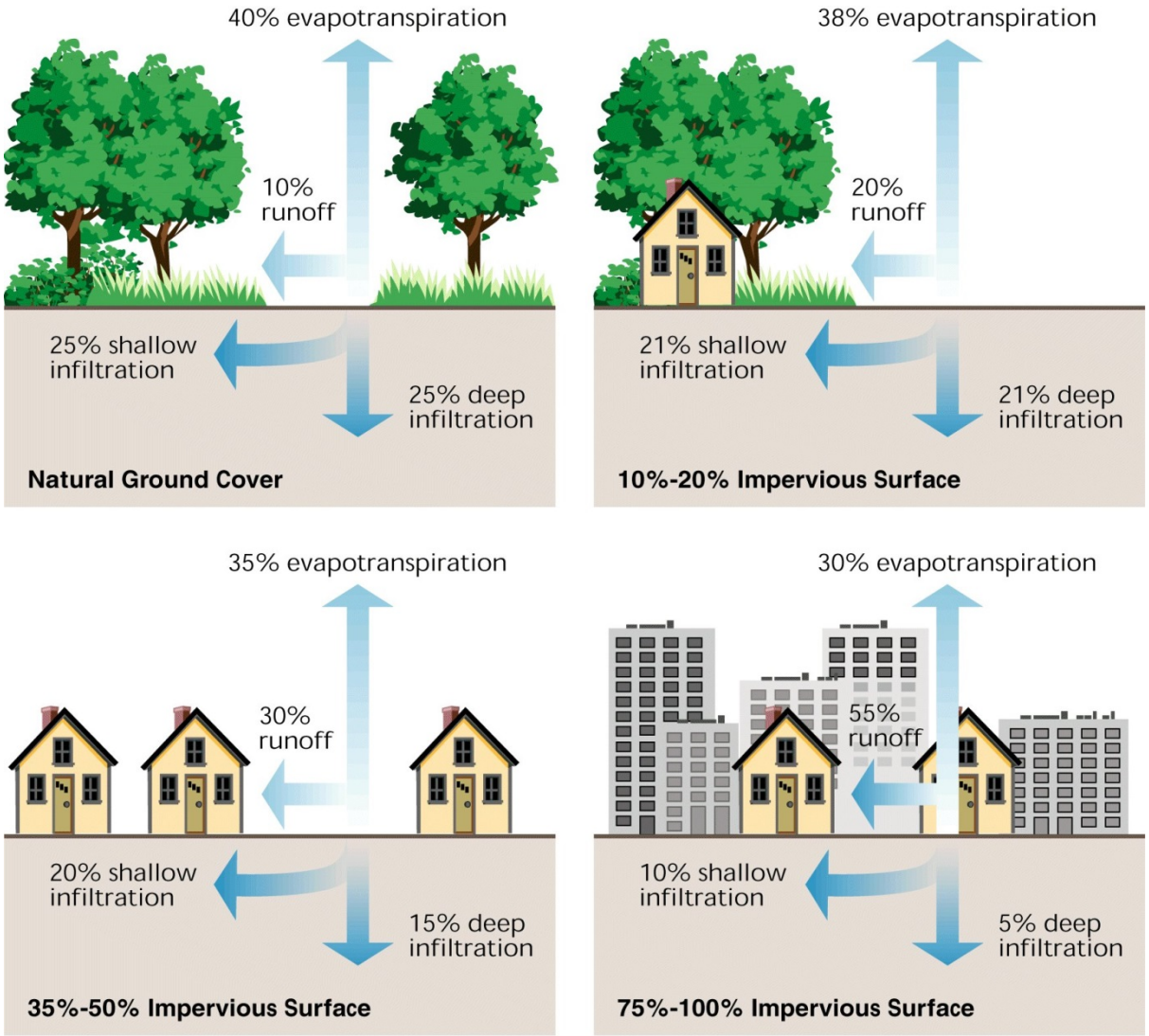

Fig. 3 for Question 3

The relationship between ground surface, evapotranspiration, infiltration and runoff

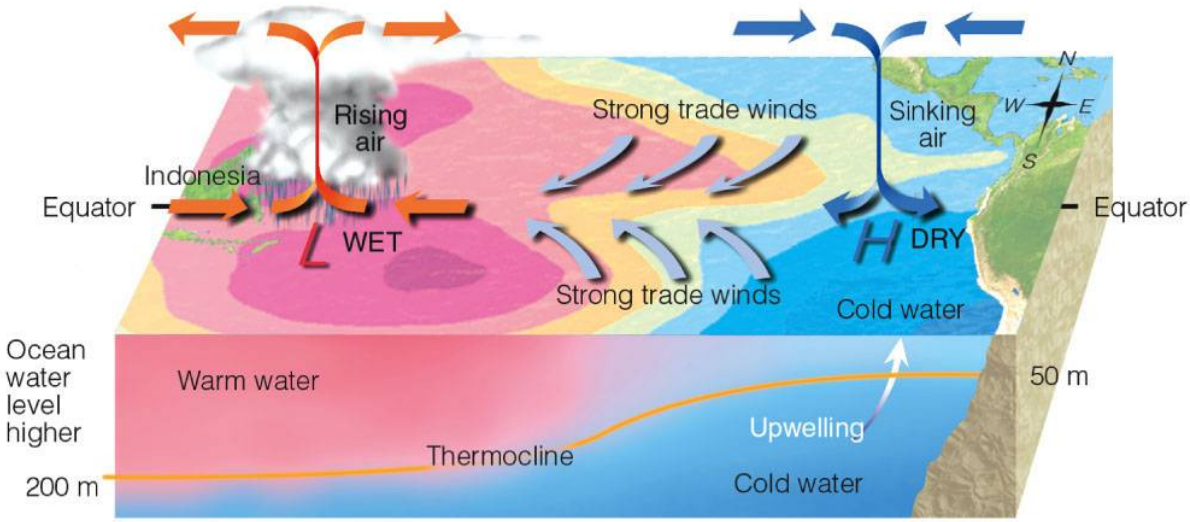

Figs 4A and 4B for Question 4

Two distinct atmospheric circulations over the Pacific Ocean

Fig. 4A

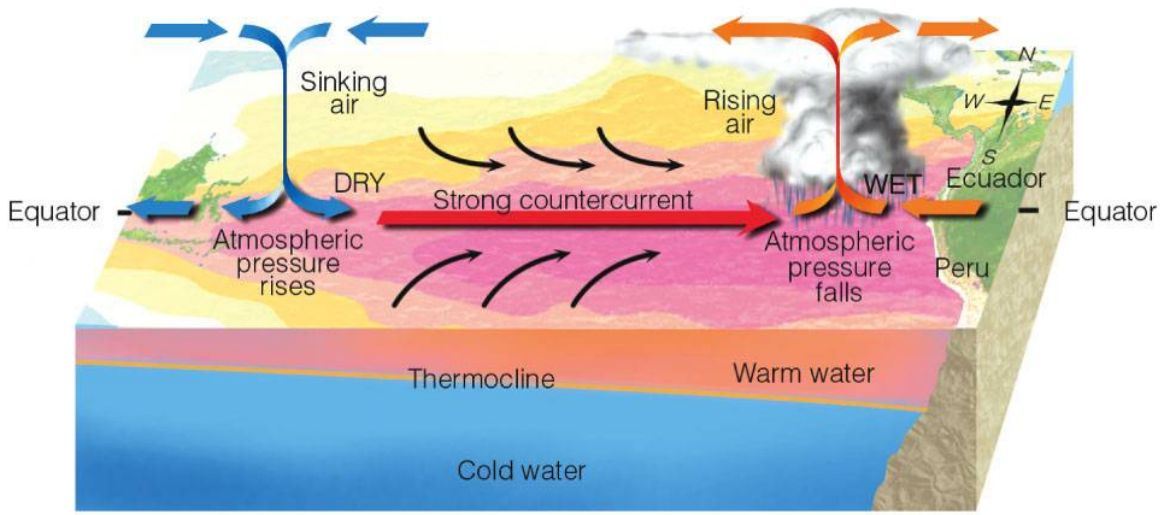

Fig. 4B

BLANK PAGE