© Anglican High School Humanities Department 2024


**INSERT**

**Fig. 1.1 for Question 1**

**Tourism impacts questionnaire**

Tick the response that corresponds to your choice.

1. The lives of people in Bali are better now because of tourism.
   ☐ Agree ☐ Neutral ☐ Disagree

2.

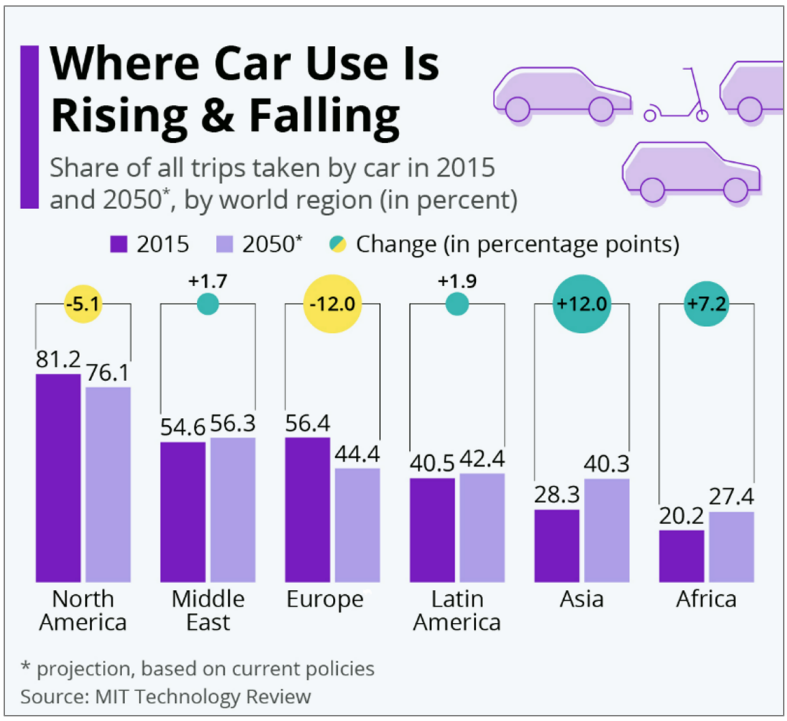

**Fig. 2.1 for Question 2**

**Share of all trips taken by car in 2015 and 2050 projection, by world region**

Tourism has created jobs for people in the community.
   ☐ Agree ☐ Neutral ☐ Disagree

3. Local businesses earn more revenue because of tourism.
   ☐ Agree ☐ Neutral ☐ Disagree

4. The culture of the people has lost its authenticity because of tourism.
   ☐ Agree ☐ Neutral ☐ Disagree

5. Criminal activities have increased in the community because of tourism.
   ☐ Agree ☐ Neutral ☐ Disagree

6. Overall, I feel happy when I see tourists in the community.
   ☐ Agree ☐ Neutral ☐ Disagree

© Anglican High School Humanities Department 2024

## Fig. 2.2 for Question 2

## Comparison of hotel prices on Agoda for Maldives

Agoda Preferred Property

Breakfast included

Agoda Preferred

2023 Meeru Maldives Resort Island

North Male Atoll, Maldive Islands - 37.6 km to center

This property offers:

Breakfast | Dinner included | +23

See all

Booked 37 times in the last 3 days

Exceptional 6,485 reviews 9.1

Per night, after taxes and fees

SGD 699

+ FREE CANCELLATION

Agoda Preferred Property

Breakfast included

Agoda Preferred

2023 Villa Nautica Paradise Island Resort

North Male Atoll, Maldive Islands - 12.5 km to center

This property offers:

Breakfast | Free fitness center access | +7

See all

Booked 36 times since yesterday

Cashback Rewards: SGD 250

Exceptional 5,009 reviews 9

48% OFF

Per night, after taxes and fees

~~451~~

SGD 283

+ FREE CANCELLATION

Eligible for SGD 250 Cashback Rewards

Subject to Cashback Terms

SGD 233

4-STAR AND 4.5-STAR HOTELS This property has the best overall guest rating in its category*

Breakfast included

2023 Kaani Palm Beach at Maafushi

South Male Atoll, Maldive Islands - 24.6 km to center

This property offers:

Breakfast | Free WiFi | Buffet dinner | +6

Sea View

See all

Booked 72 times this week

Excellent 1,377 reviews 8.7

ONLY 3 LEFT

Per night, after taxes and fees

~~295~~

SGD 186

SGD 169 Member Price

+ FREE CANCELLATION

© Anglican High School Humanities Department 2024

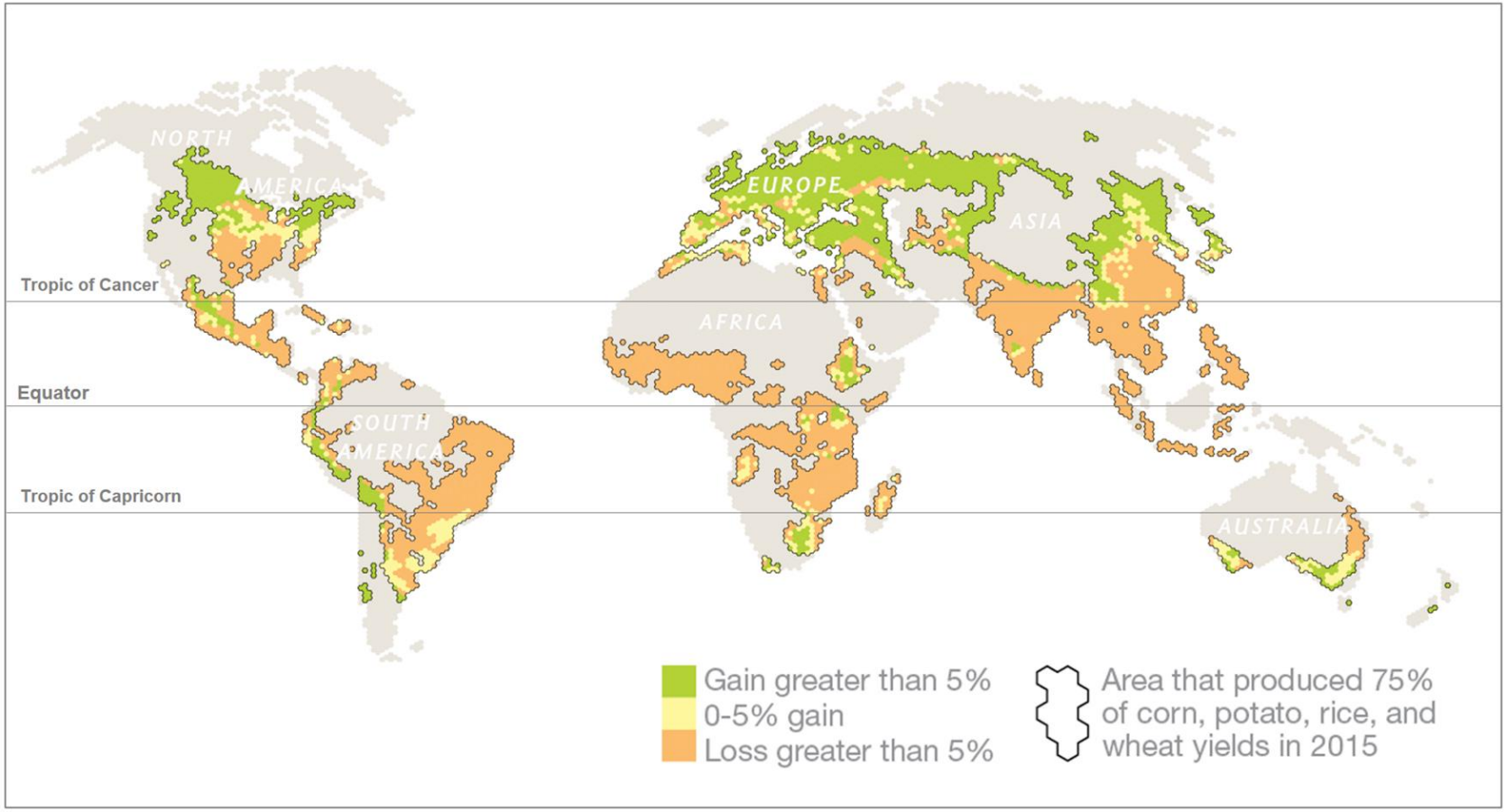

**Fig. 3.1 for Question 3**

**Projected global changes in average yields for corn, potatoes, rice, and wheat in 2050**

© Anglican High School Humanities Department 2024

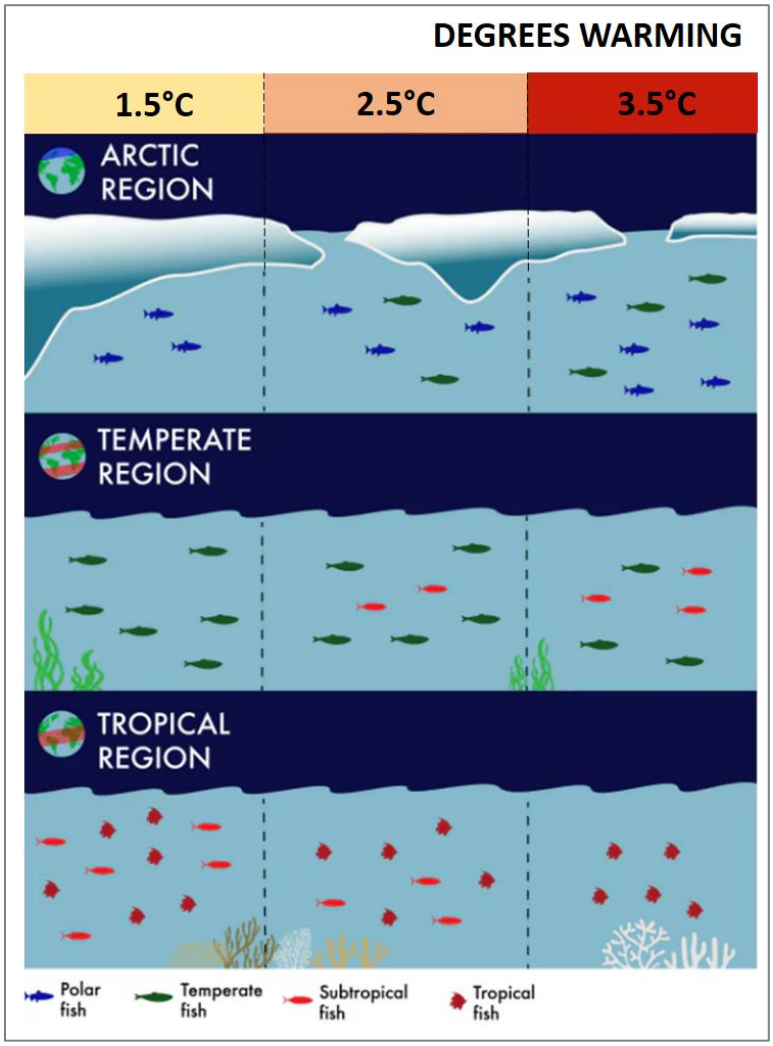

**Fig. 3.3 for Question 3**

**Computer models simulated changes to marine fisheries with increasing temperatures**

*Copyright Acknowledgements:*

| | |
|---|---|
| Question 1 Fig. 1.1, 1,2 | Adapted from https://www.researchgate.net/figure/Perception-of-economic-impact-by-marital-status_tbl7_272691411 |
| Question 2 Fig. 2.1 | https://cdn.statcdn.com/Infographic/images/normal/26237.jpeg |
| Question 2 Fig. 2.2 | www.agoda.com |
| Question 3 Fig. 3.1 | https://www.nationalgeographic.com/climate-change/how-to-live-with-it/crops.html |
| Question 3 Fig. 3.3 | https://i.cbc.ca/1.3909794.1482442394!/fileImage/httpImage/image.png_gen/derivatives/original_620/fisheries-climate-change.png |

*© Anglican High School Humanities Department 2024*