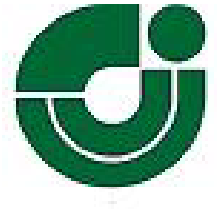

JURONG JUNIOR COLLEGE

JC2 GEOGRAPHY

PRELIMINARY EXAMINATION 2015

GEOGRAPHY **8812/01**

Higher 1

Paper 1

Thursday 27 August 2015 3 hours

Name: _____ Class: _____

INSERT 1

This insert contains all the Figures and Photograph referred to in the question paper.

This document consists of **5** printed pages.

Photo A for Question 1

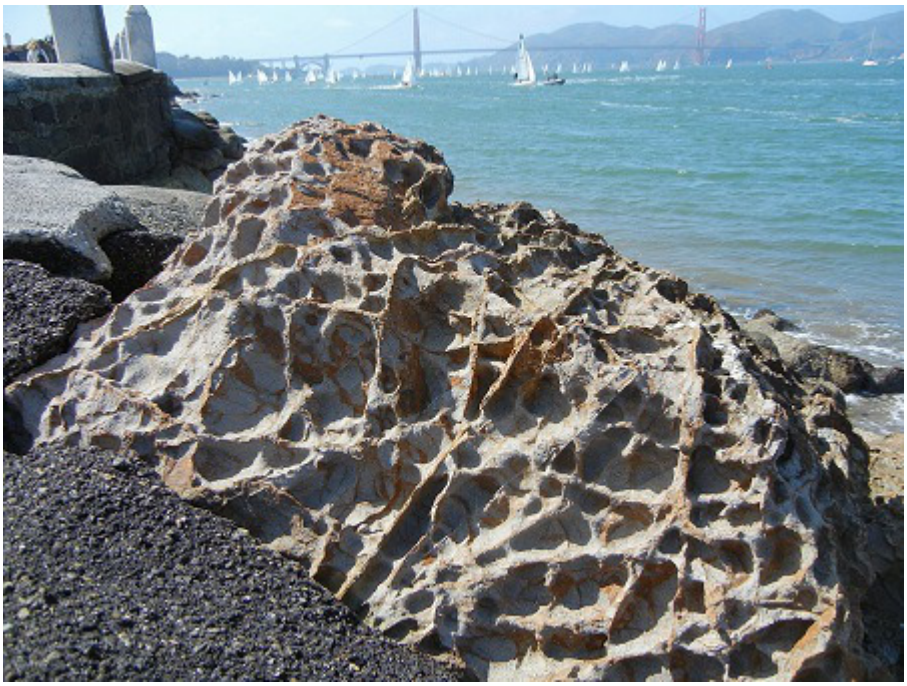

Figure 1A for Question 2

A rock located along a coastline

The Global Network of Financial Centres

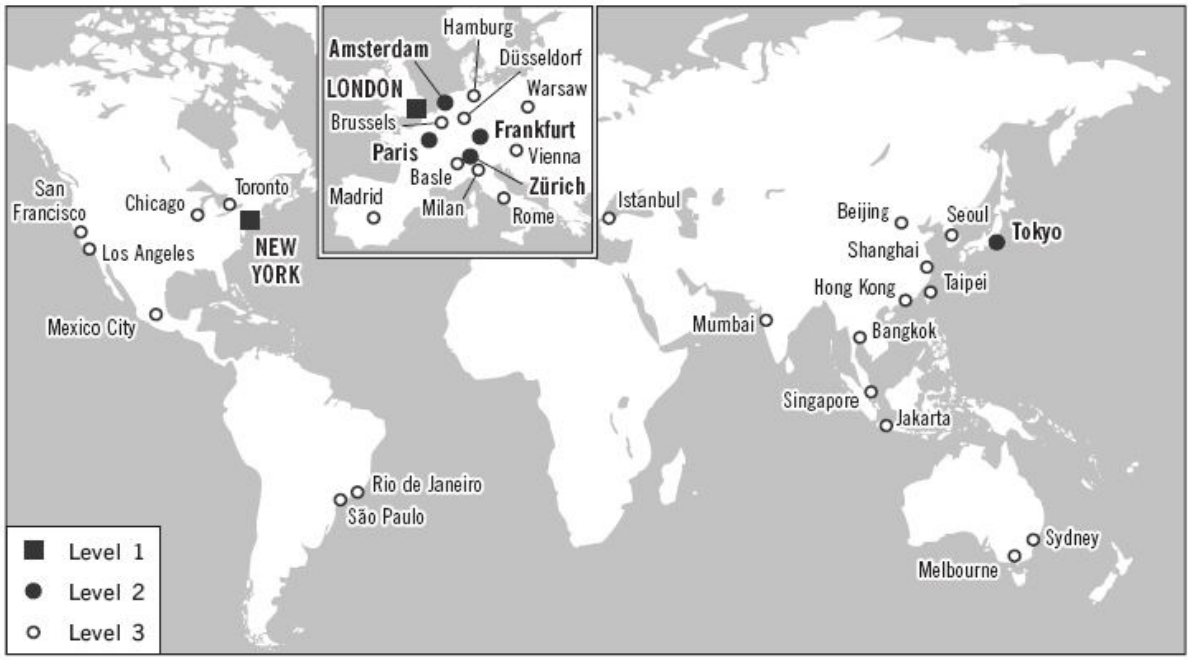

Source: based on Reid, 1989: Figure 1; data in Taylor, 2004

Figure 1B for Question 2

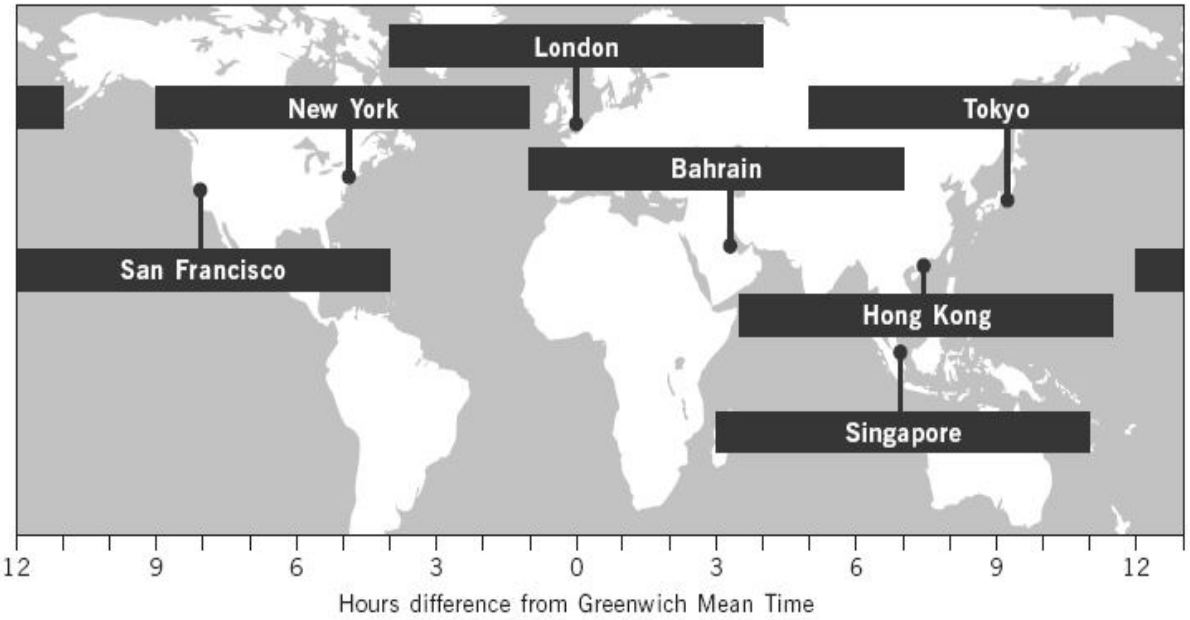

The Potential for 24 hour Trading

Source: Dicken, P. (2007)

Figure 2 for Question 3

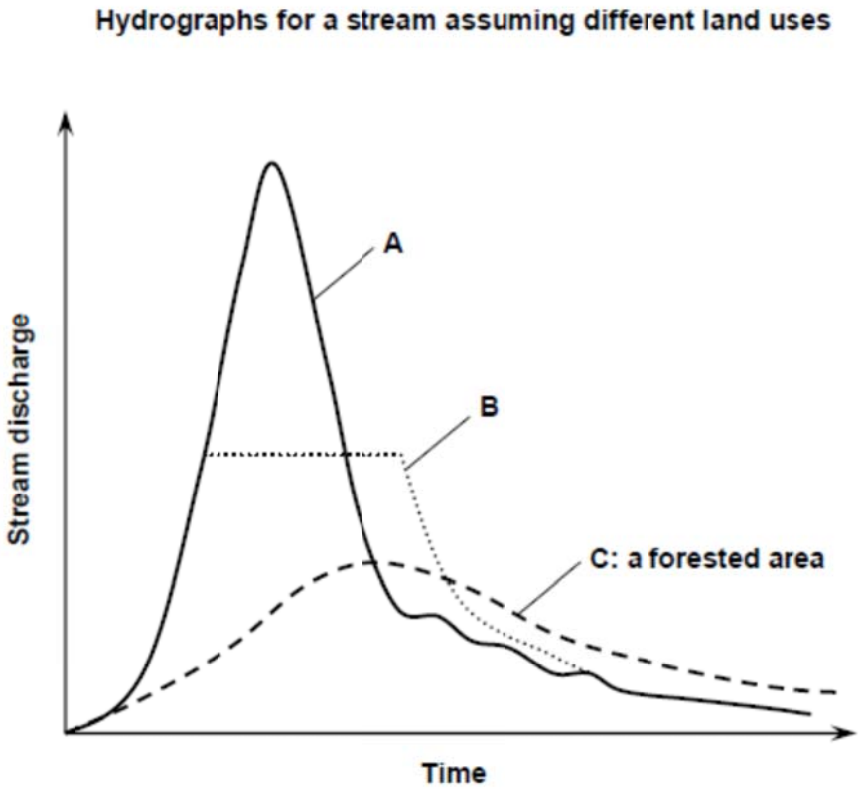

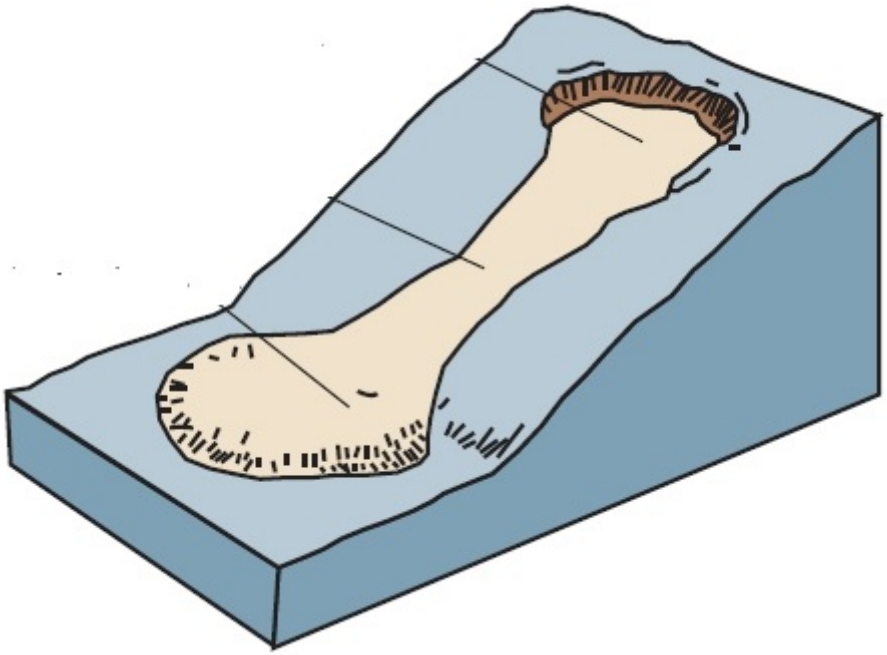

Figure 3A for Question 4

A type of mass movement

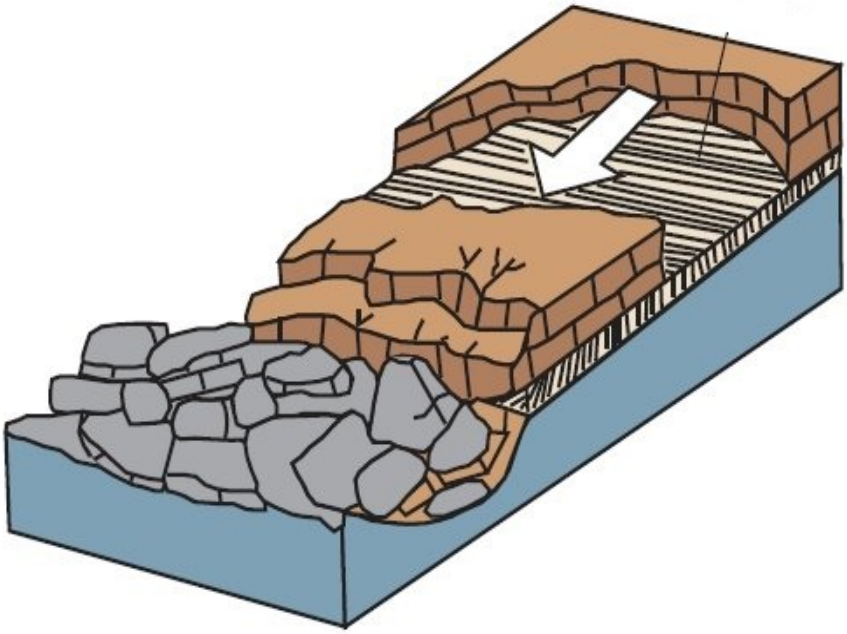

Figure 3B for Question 4

A type of mass movement