H2

TAMPINES JUNIOR COLLEGE
PRELIMINARY EXAMINATION

CANDIDATE NAME	

CIVICS GROUP	1	2				TUTOR'S NAME	

GEOGRAPHY 9730/02

Paper 2 Human Geography **Thursday, 19 September 2013**

INSERT **3 hours**

READ THESE INSTRUCTIONS FIRST

This Insert contains all the Figures and the Table referred to in the questions.

This document consists of **6** printed pages.

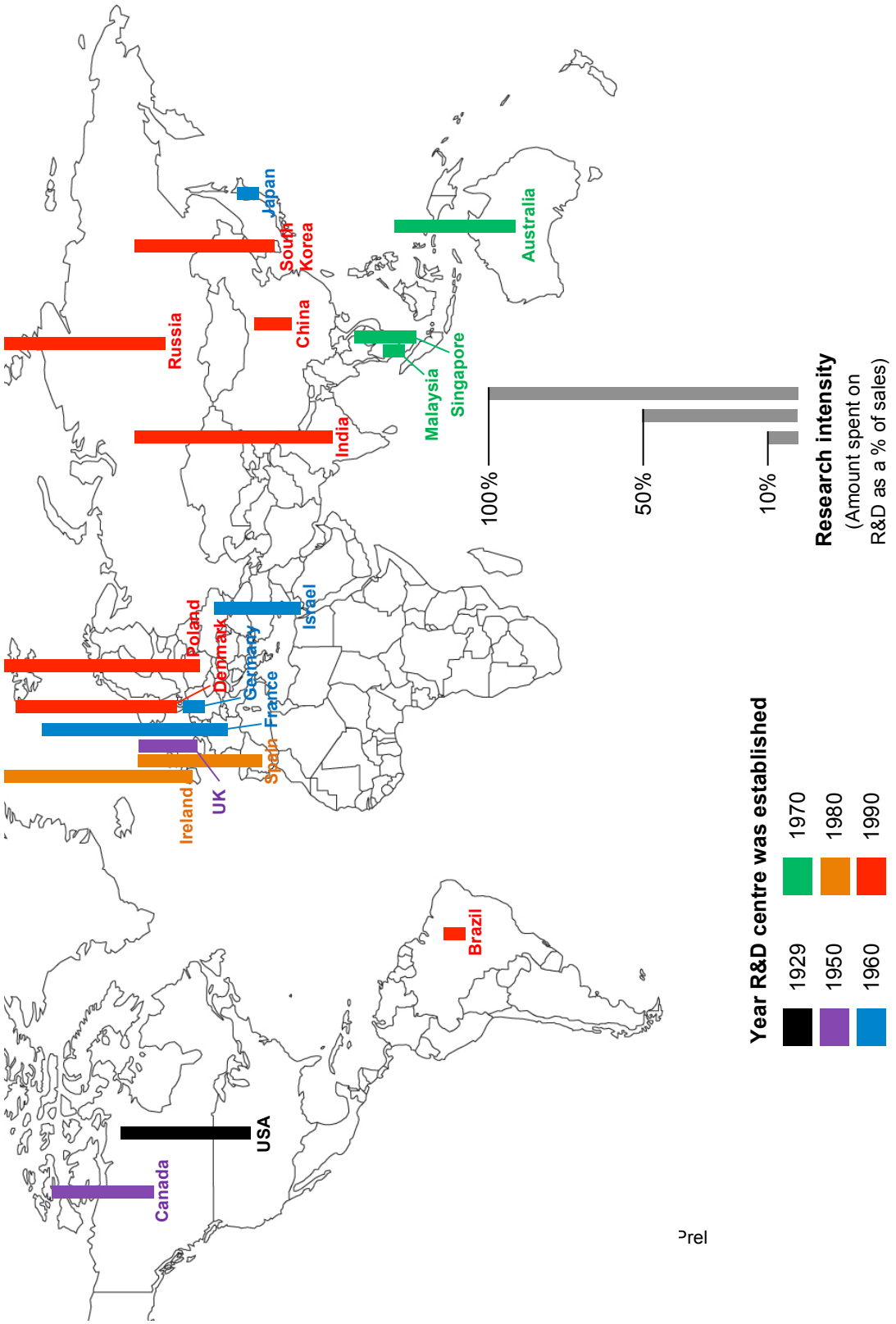
Canada
USA
Brazil
Ireland
UK
Spain
France
Germany
Denmark
Poland
Russia
Israel
India
China
South Korea
Japan
Malaysia
Singapore
Australia
Year R&D centre was established
1929
1950
1960
1970
1980
1990
100%
50%
10%
Research intensity
(Amount spent on R&D as a % of sales)

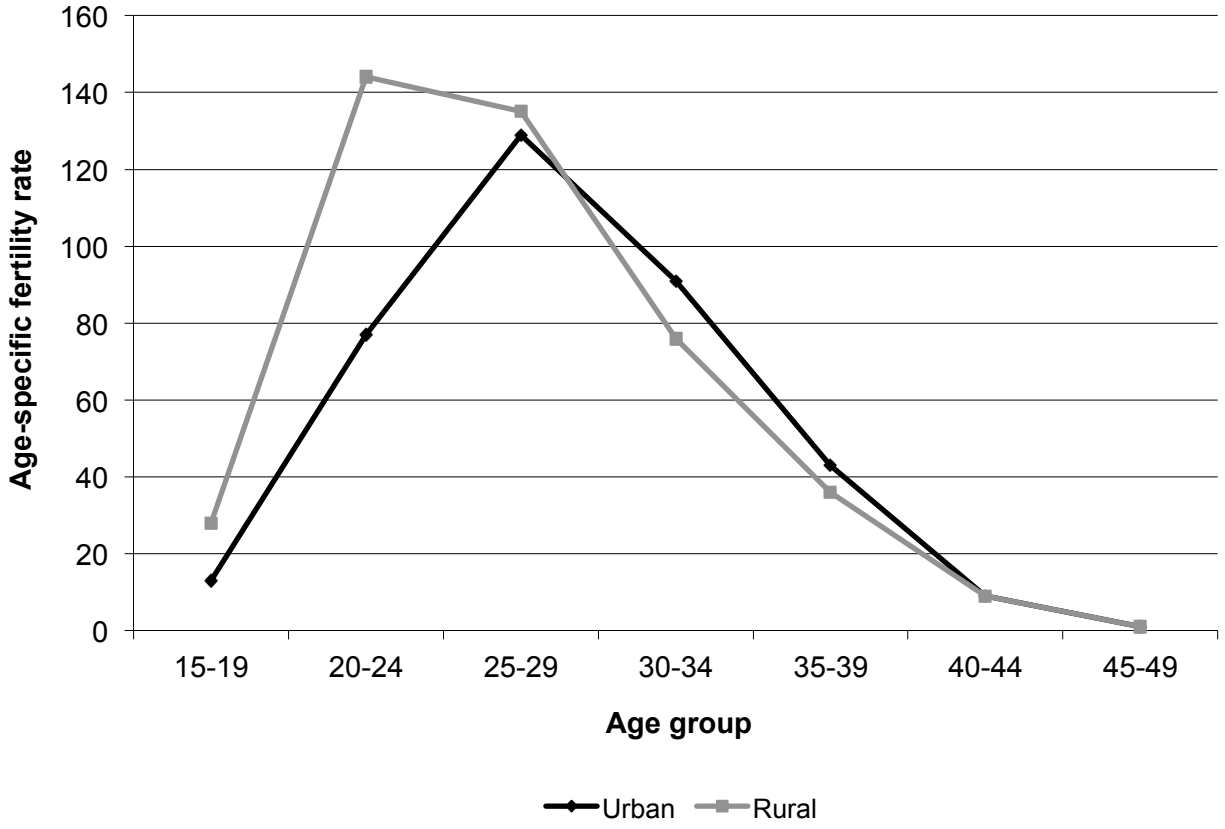

Fig. 2 for Question 2

Age-specific fertility rates for women of different age groups in urban and rural areas, Vietnam (2009)

Table 1 for Question 2

Changes in some economic indicators for Vietnam

	1990	**2009**
Gross National Income (GNI)	$40,396 million	$244,287 million
GNI per person	$610	$2,840
Contribution of agriculture to national income	39%	21%
Contribution of manufacturing industry to national income	12%	20%
Population living with less than $1.25 a day	63.7%*	16.9%

* This figure is for 1993

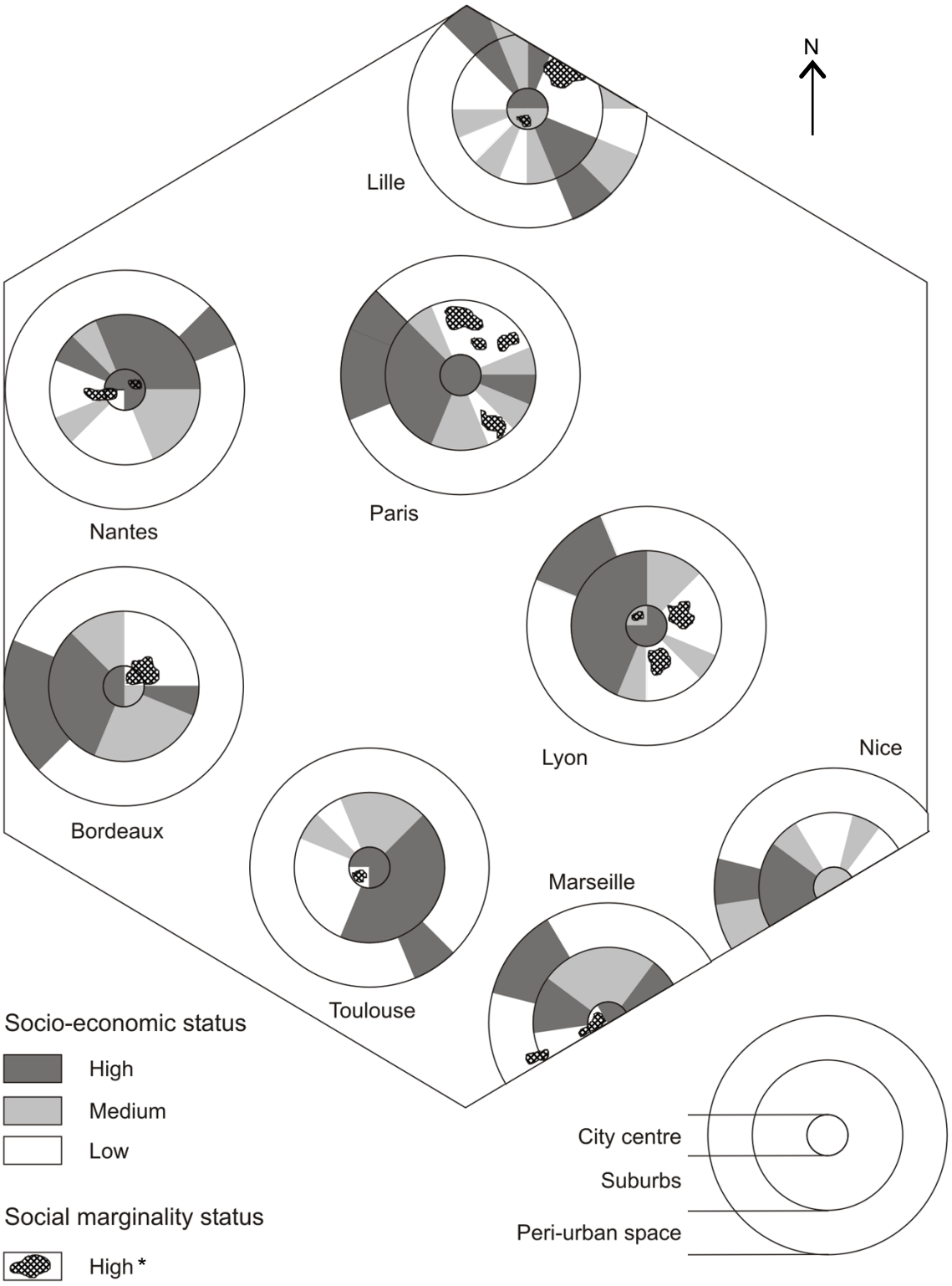

Fig. 3 for Question 3

The spatial distribution of residents of different socio-economic status in the major cities of France

* Areas of high social marginality have a concentration of low-income and unemployed residents as well as low-cost housing subsidised by the government

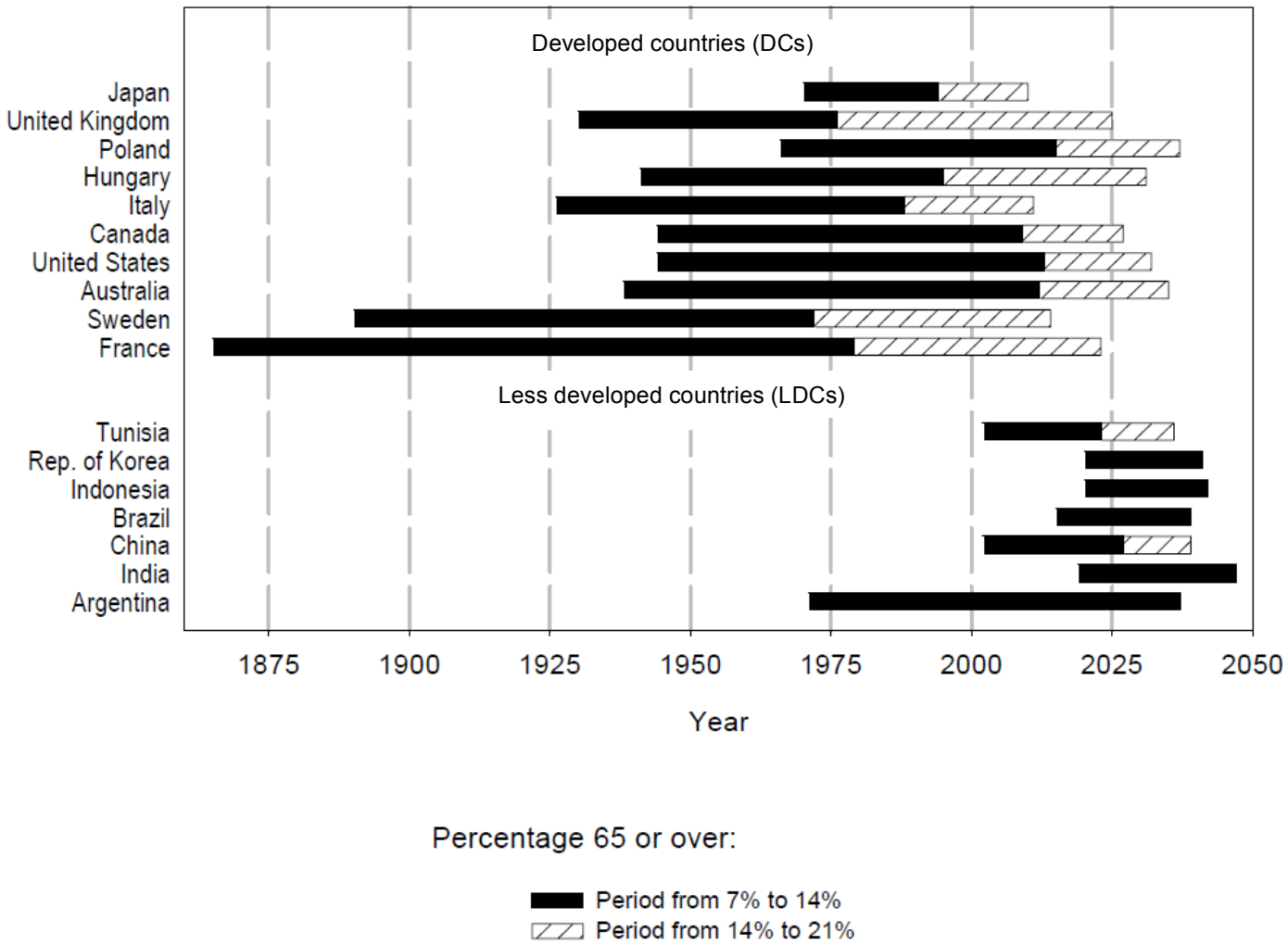

Fig. 4 for Question 4

Time periods in which the ratio of elderly dependants has or is expected to reach 7%, 14% and 21% in selected DCs and LDCs

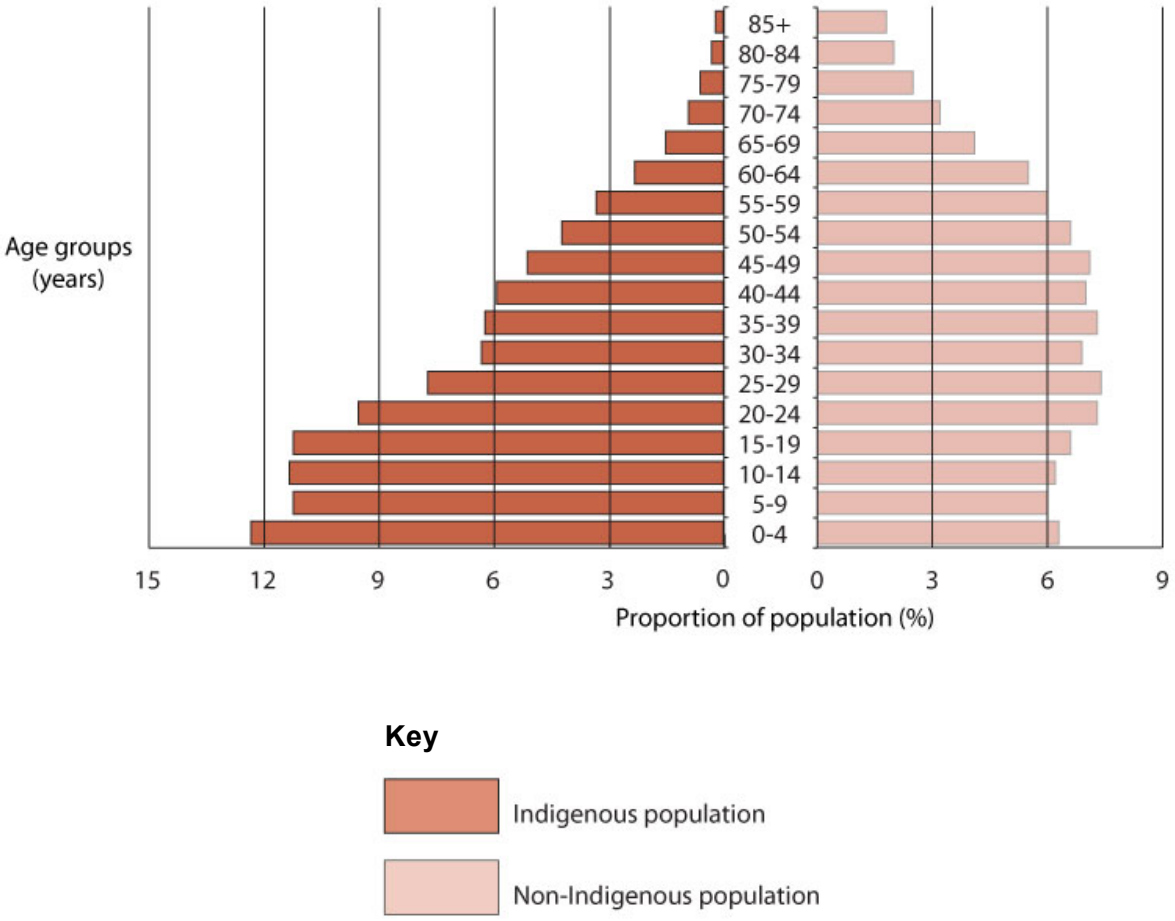

Fig. 5 for Question 6 EITHER (a)

Population pyramid for the indigenous and non-indigenous population of Australia, 2011