HHWA CHONG INSTITUTION
JC2 Preliminary Examinations
Higher 1

CANDIDATE NAME		**CT GROUP**	
CENTRE NUMBER		**INDEX NUMBER**	

GEOGRAPHY 8812/01

Paper 1 **31 August 2015**

INSERT **3 hours**

READ THESE INSTRUCTIONS FIRST

This Insert contains all the figures referred to in the questions.

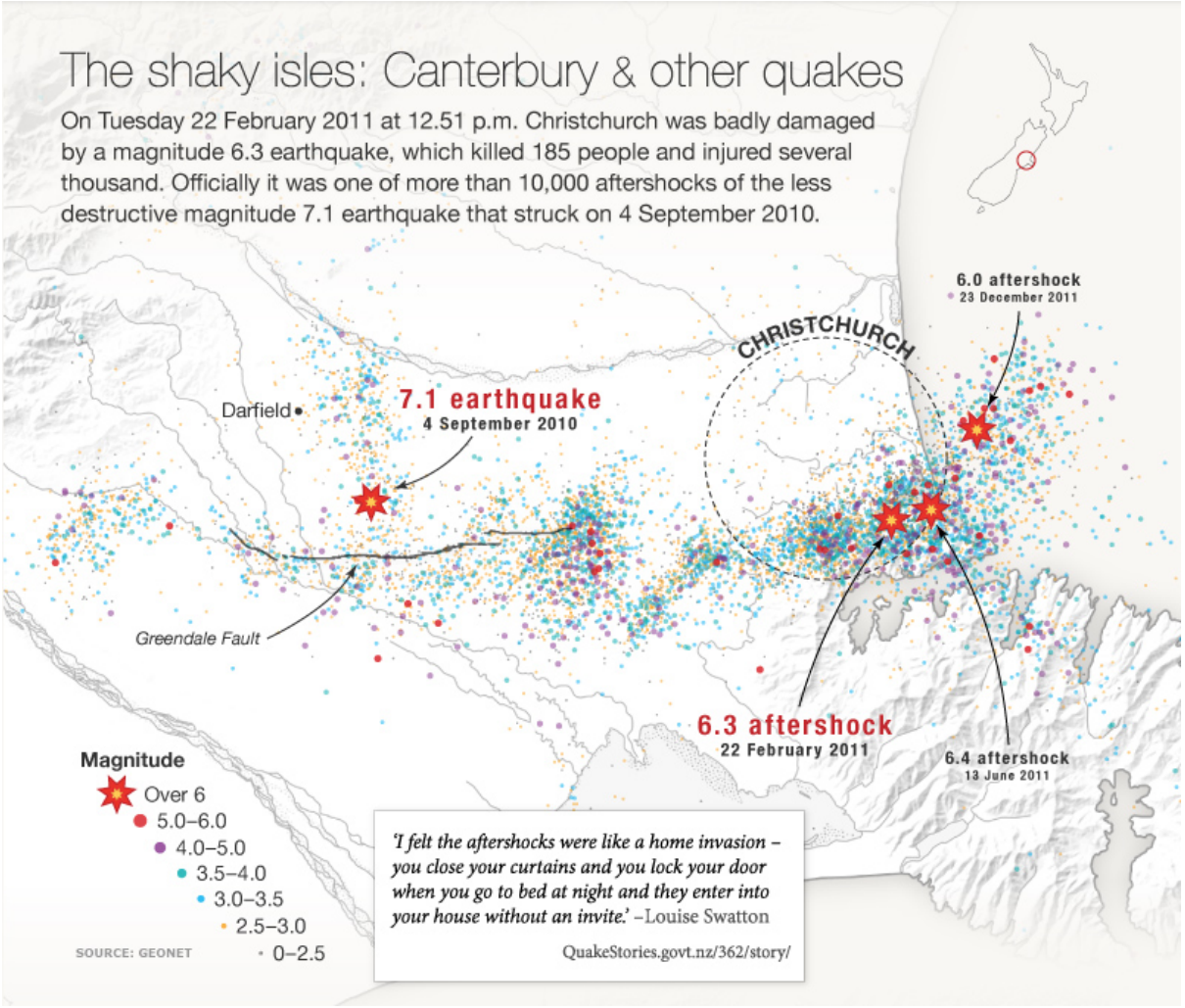

Fig. 1A for Question 1

The 2010-2011 earthquakes in New Zealand

Source : http://www.mch.govt.nz/perspectives/earthquakes/

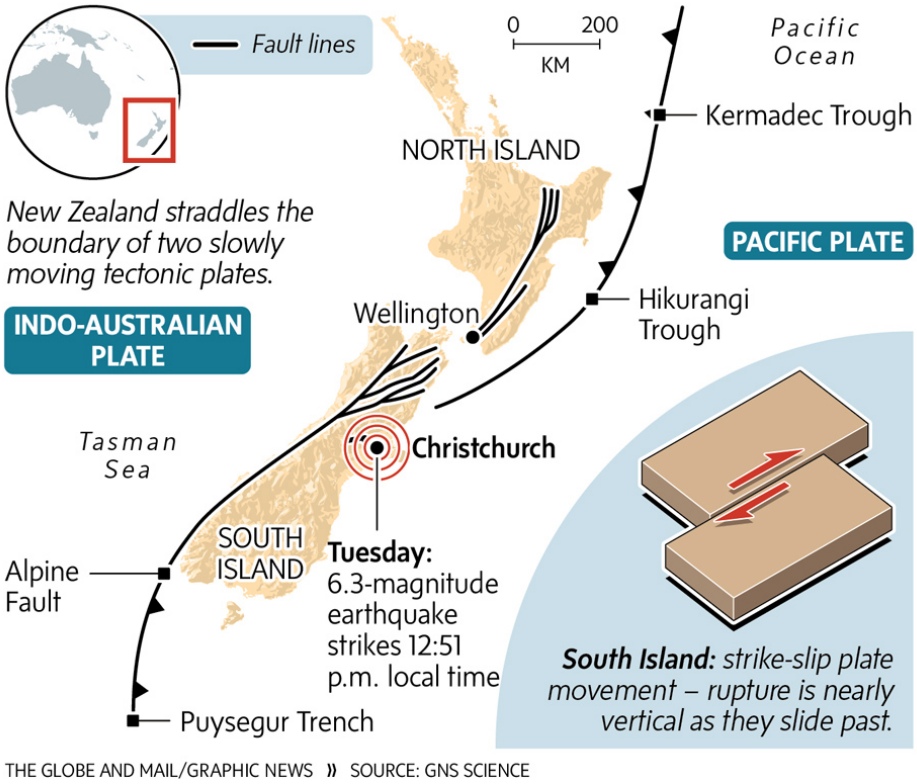

Fig. 1B for Question 1

Plate boundary in New Zealand and location of Christchurch

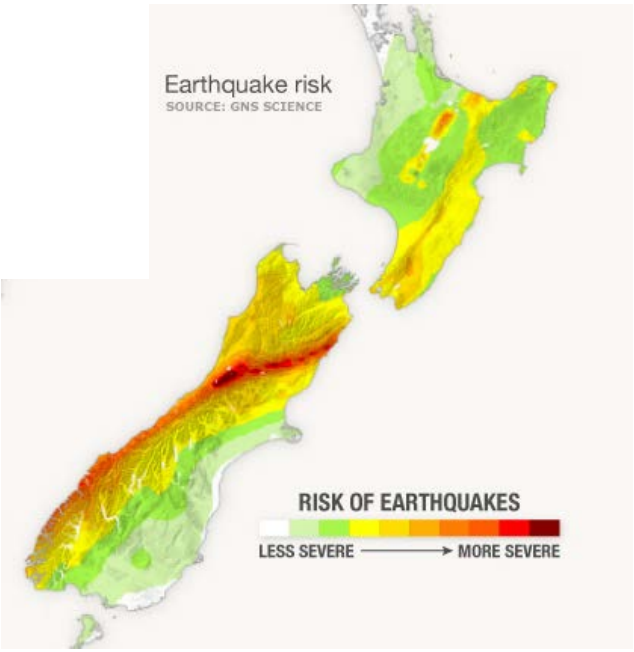

Fig. 1C for Question 1

Maps showing earthquake risk in New Zealand

Source : http://www.mch.govt.nz/perspectives/earthquakes/

[Turn over

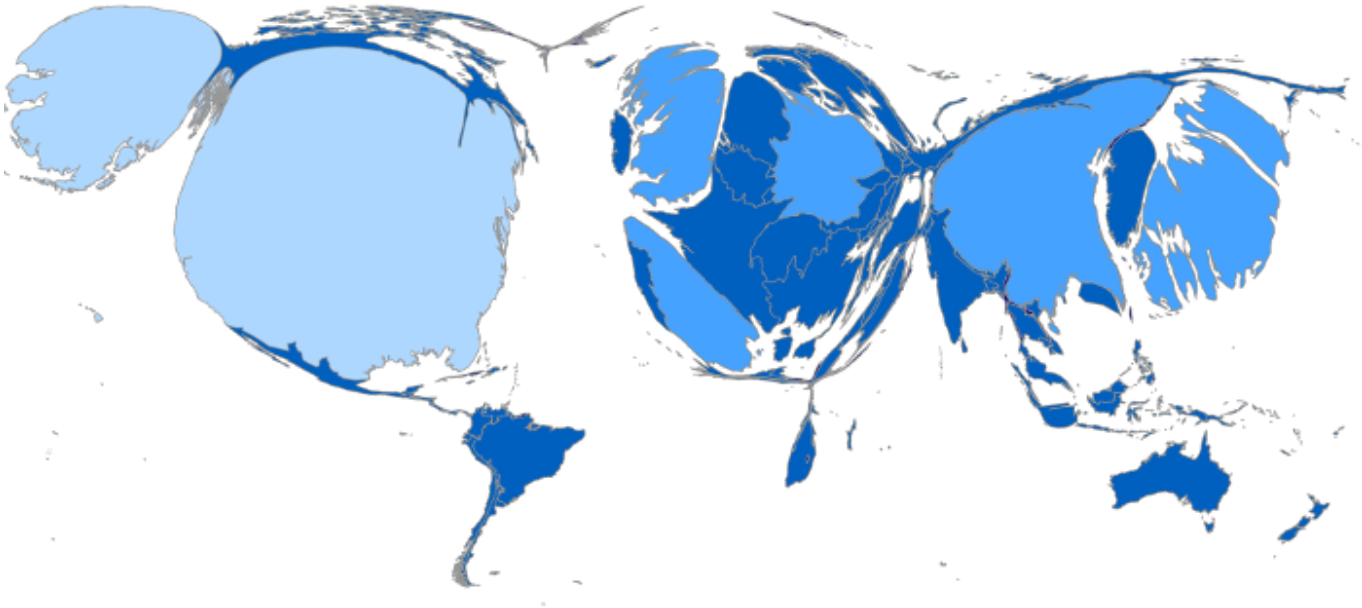

Fig. 2 for Question 2

Size of financial systems in the world in 2010

Source: Calculations based on the Global Financial Development Database.

Note: The map is for illustration purposes only. Sizes of the various jurisdictions are adjusted to reflect the volume their financial sector assets, in US dollars at the end of 2010. Data such as private credit and GDP are used to generate the map.

[Turn over

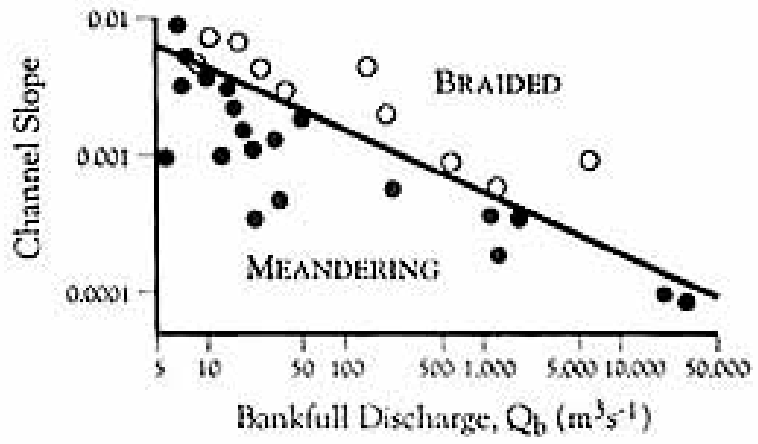

Fig. 3A for Question 3 EITHER

Relationship between channel slope and bankfull discharge

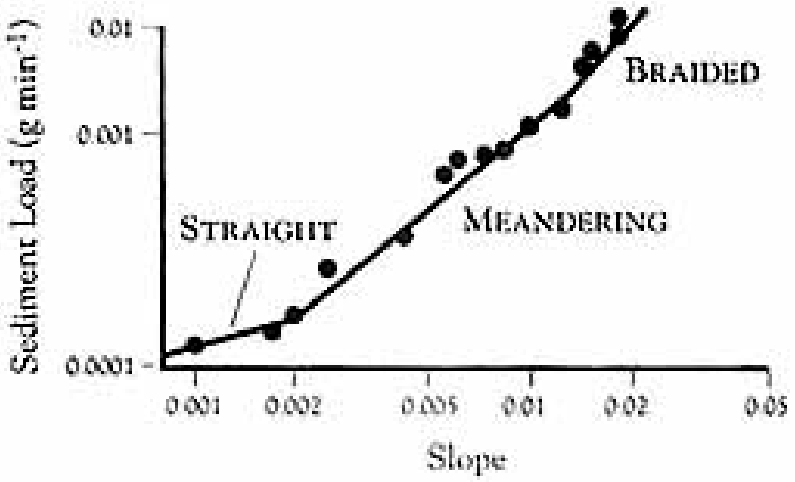

Fig 3B for Question 3 EITHER

Relationship between sediment load and slope

[Turn over

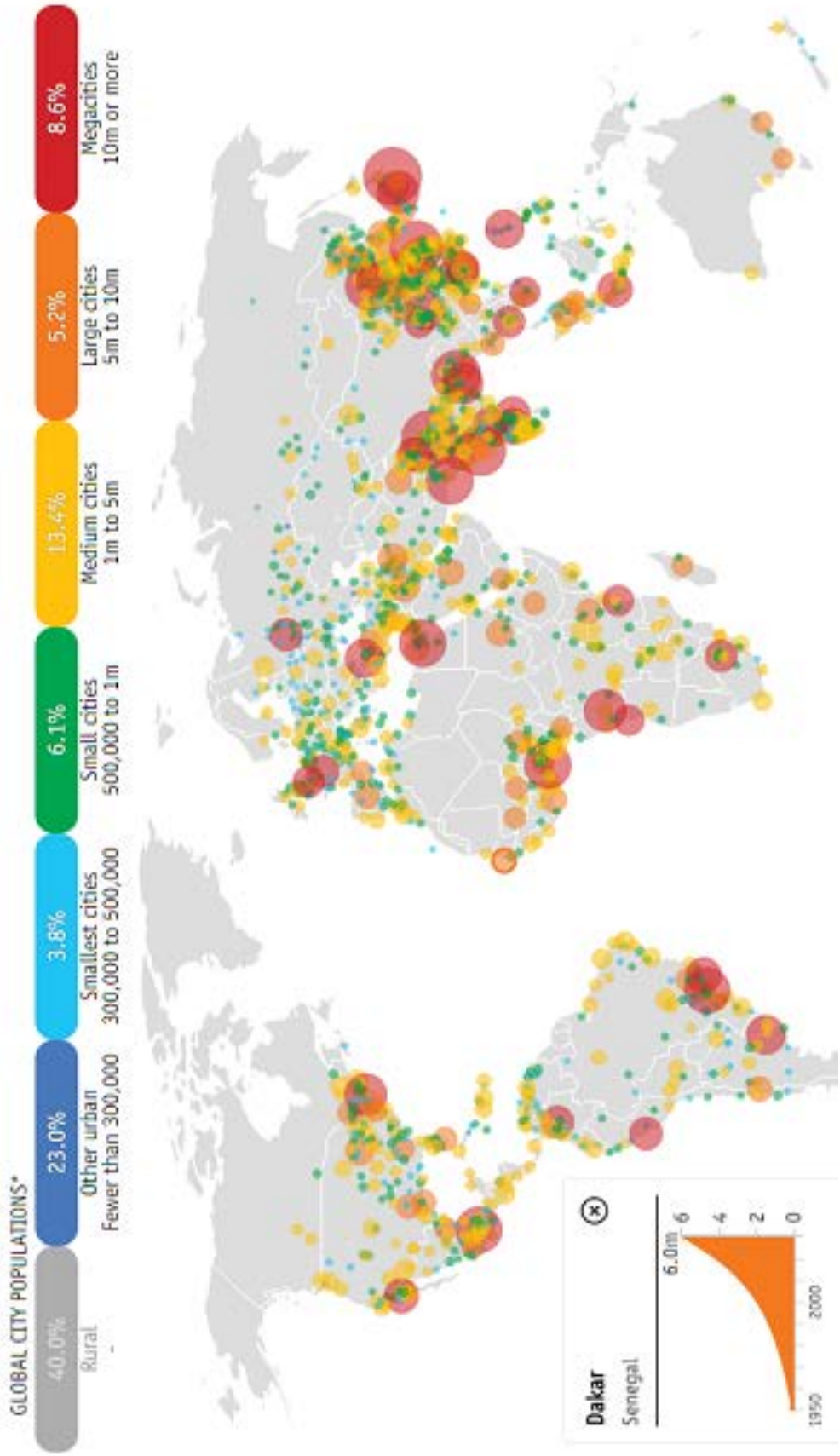

Fig. 4 for Question 3 OR

Distribution of cities in 2015

[Turn over

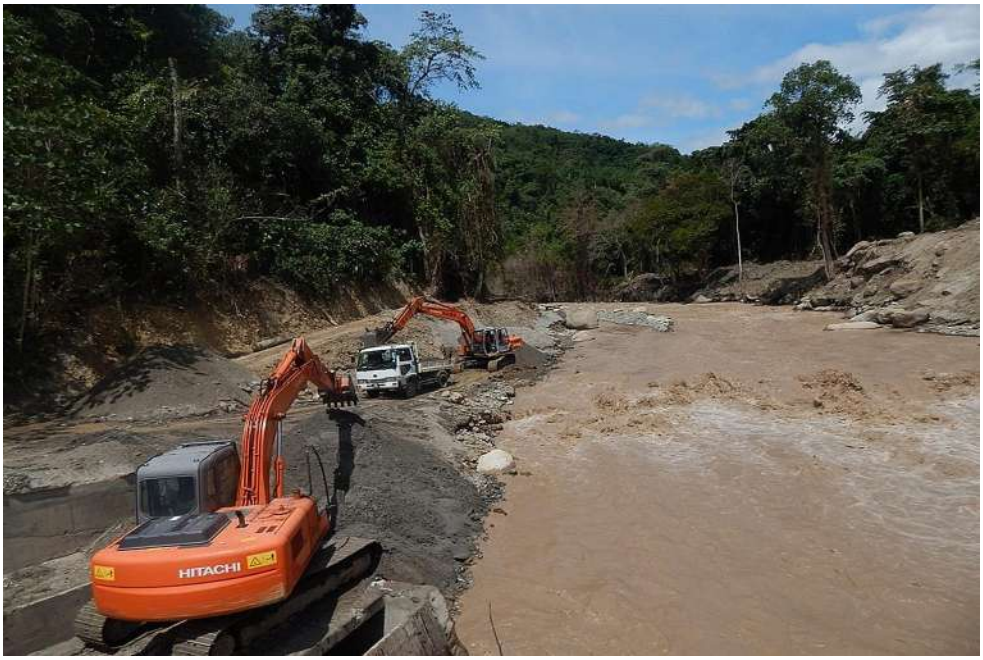

Fig. 5 for Question 4 EITHER

Heavily silted river in Sabah, East Malaysia

Sabah river chokes on mudflow

Workers clearing the silt after heavy mudflow into a water intake point in Sabah's Sungai Liwagu forced it to shut down. Heavy mudflows from Mount Kinabalu continue to torment villagers, two months after an earthquake that killed 18 people on 5th June 2015. The mudflows, responsible for flash floods and mudslides, are also choking rivers in the Malaysian state.

[Turn over

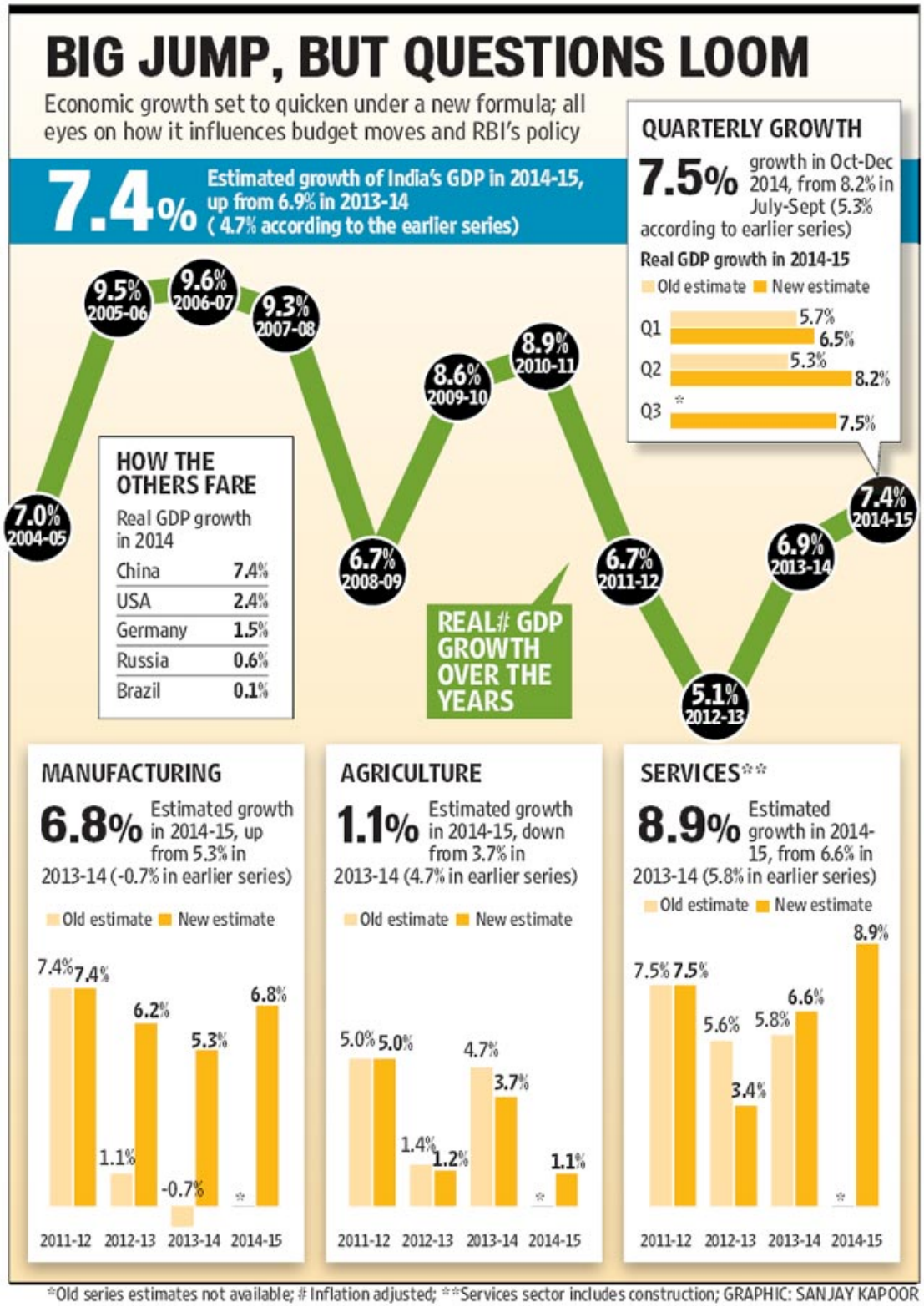

Fig. 6 for Question 4 OR

Economic growth in India

Source : http://www.hindustantimes.com/business-news/gdp-expected-to-grow-7-4-in-2014-15-based-on-new-formula/article1-1315159.aspx