YISHUN JUNIOR COLLEGE
JC2 PRELIMINARY EXAMINATION 2008

GEOGRAPHY **9730/01**
Higher 2 **22/08/2008, Friday**
0800-1100hrs

PAPER 1 PHYSICAL GEOGRAPHY 3 HOURS

Insert

YISHUN JUNIOR COLLEGE YISHUN JUNIOR COLLEGE YISHUN JUNIOR COLLEGE YISHUN JUNIOR COLLEGE YISHUN JUNIOR COLLEGE

INSTRUCTIONS TO CANDIDATES

This insert contains all the Figures referred to in the questions.

This document consists of **7** printed pages.

Fig. 1 for Question 1

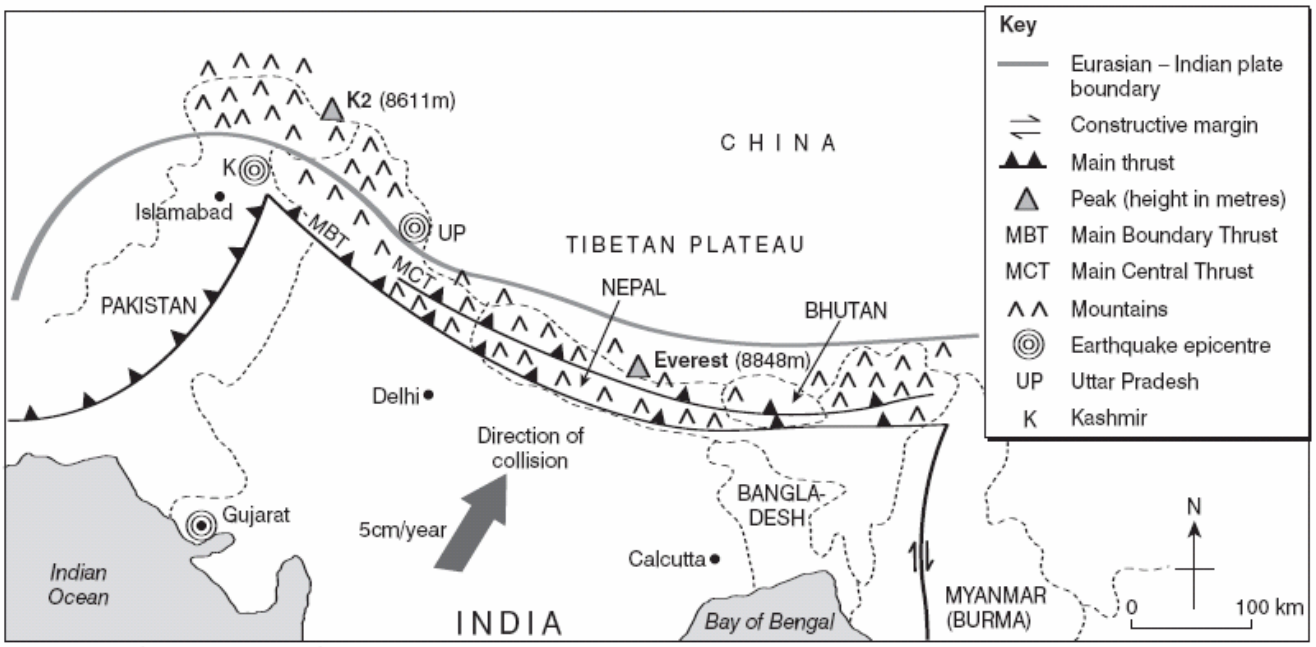

Location of the Himalayas

Source: compiled from 'Mountain Building': Block 4 : Open University 2001

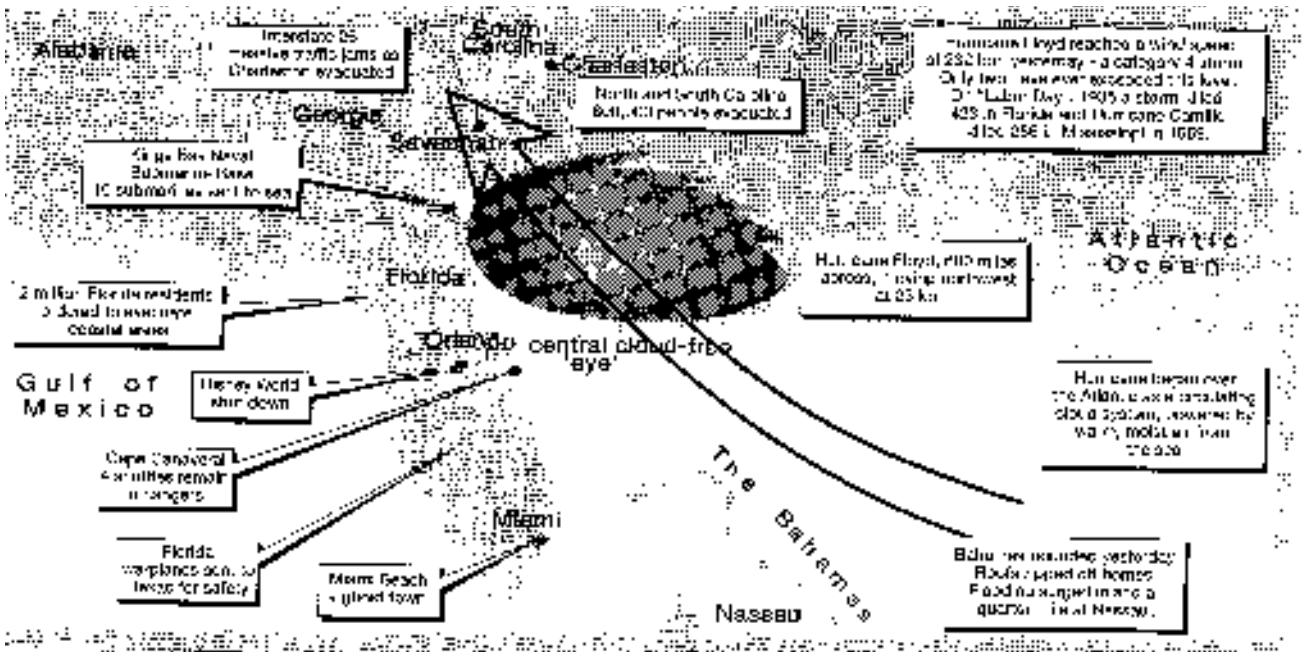

Fig. 2 for Question 2

Path taken by Hurricane Floyd as it approaches Georgia and the Carolinas.

Fig. 3 for Question 3

Water stores and flows in a drainage basin

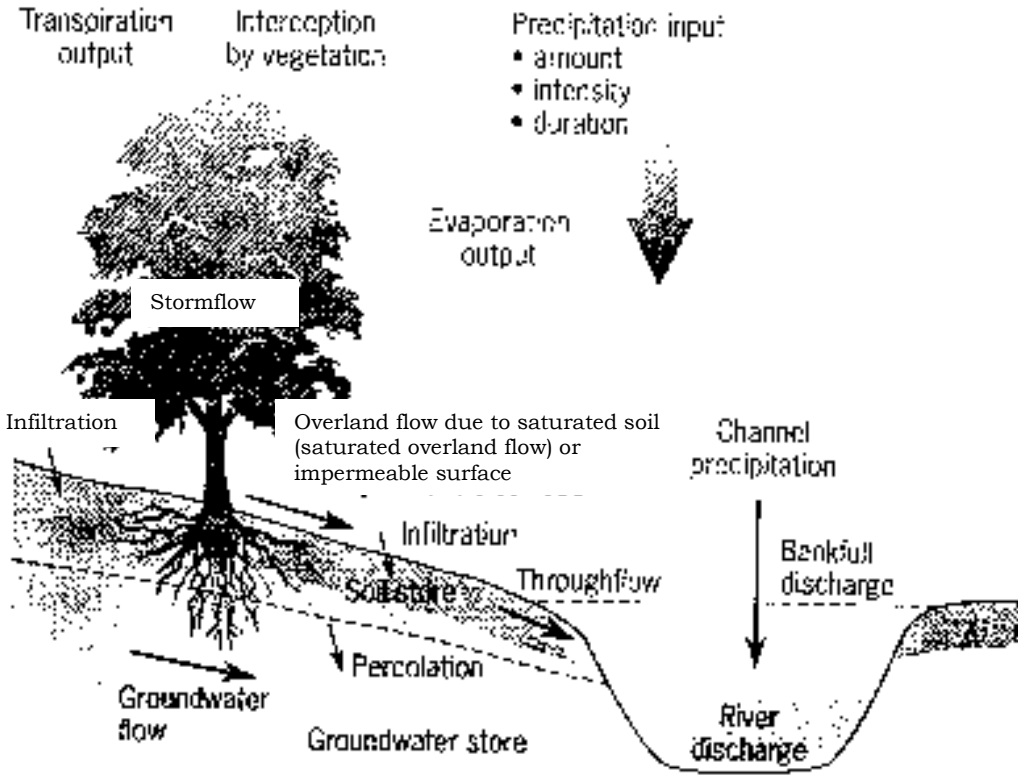

Photograph A for Question 4

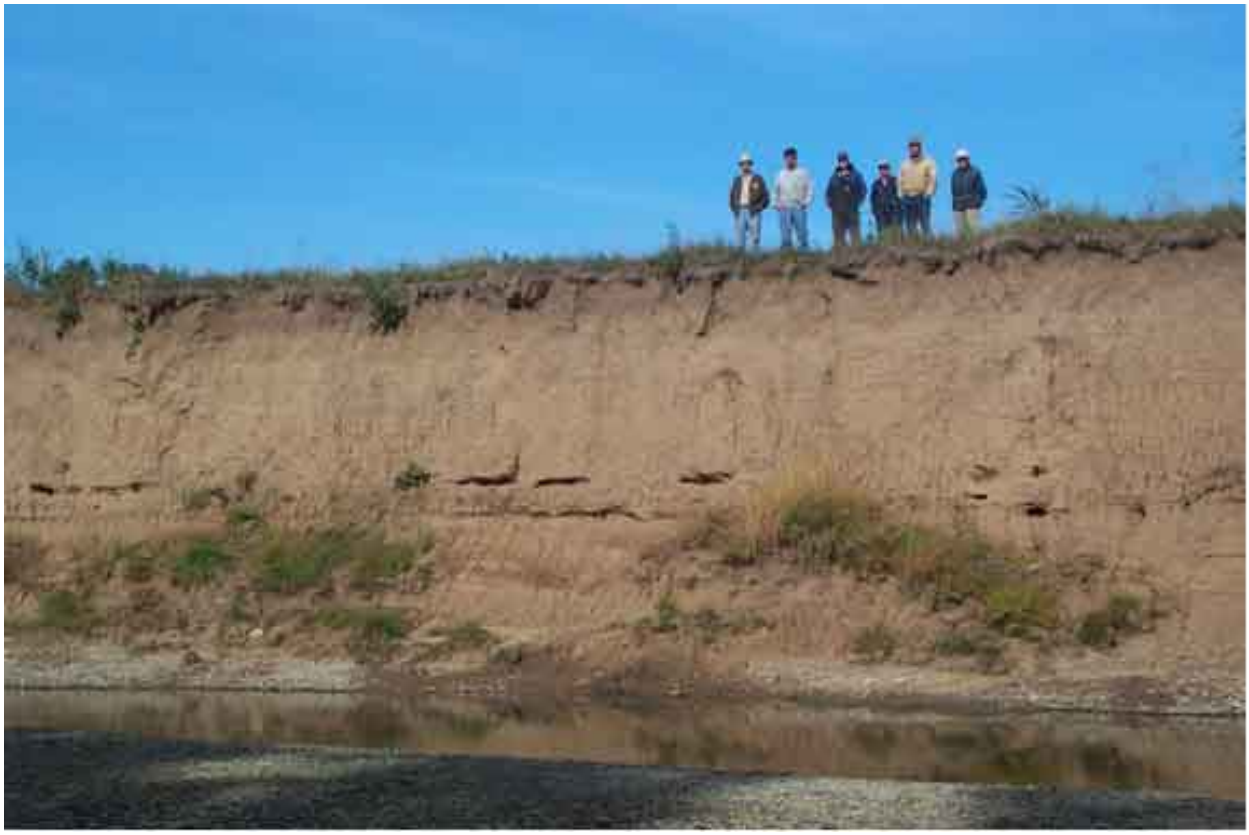

Fig. 4 for Question 4

Factors affecting processes operating on a slope

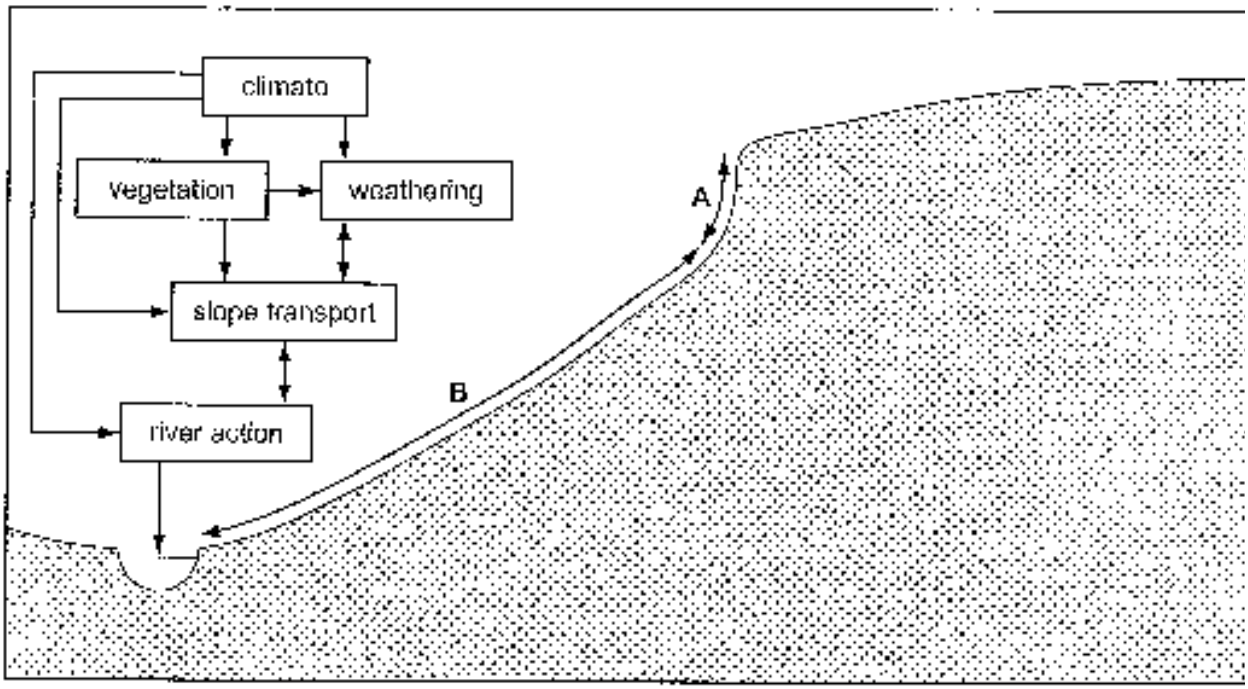

Fig. 5 for Question 5 EITHER (a)

Effects of the Soufriere Hills volcanic eruption in Montserrat

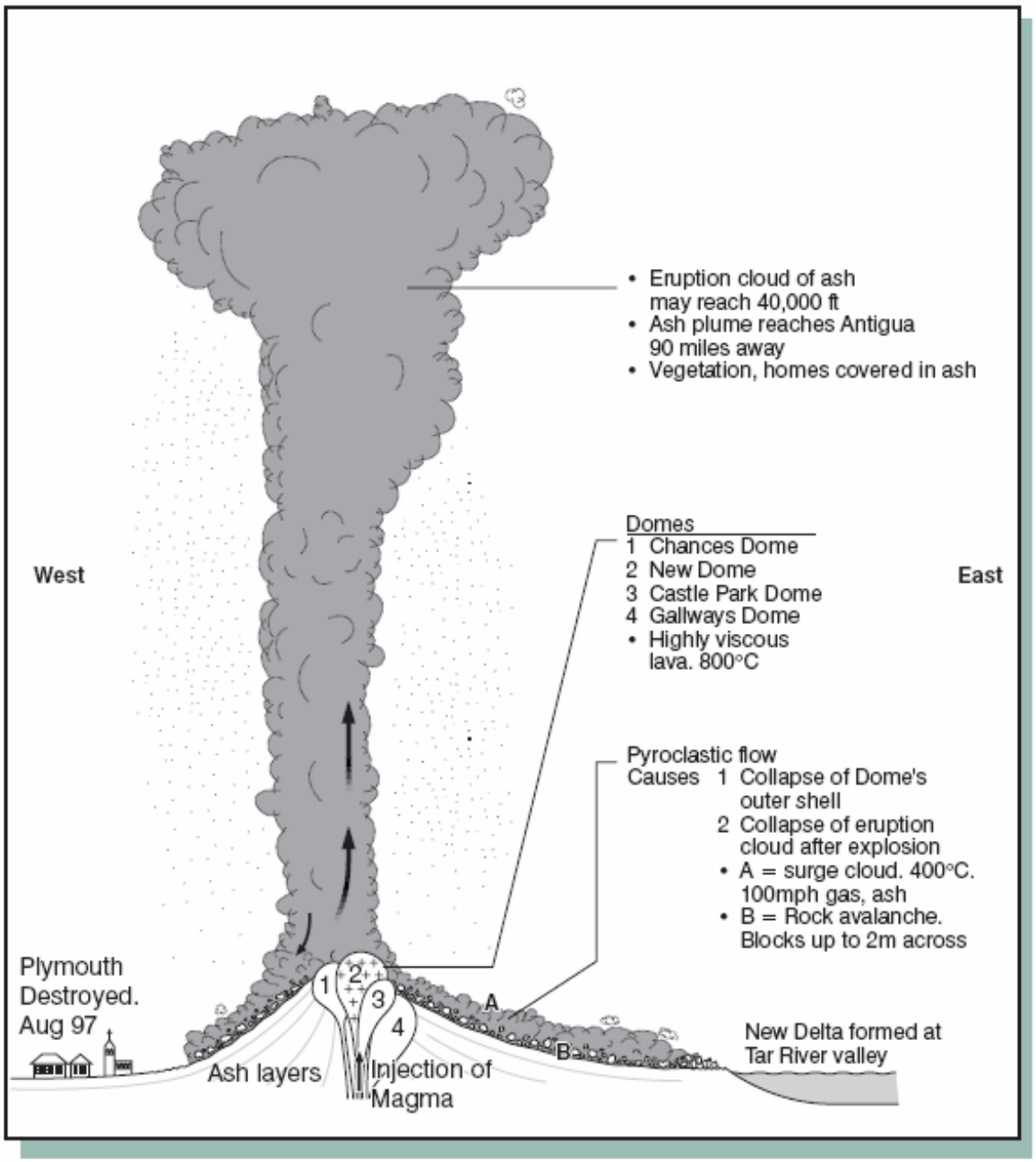