YISHUN JUNIOR COLLEGE
JC2 PRELIMINARY EXAMINATION 2008

GEOGRAPHY **8812/01**
Higher 1 **22/08/2008, Friday**
0800-1100hrs

PAPER 1 3 HOURS

Insert

YISHUN JUNIOR COLLEGE YISHUN JUNIOR COLLEGE YISHUN JUNIOR COLLEGE YISHUN JUNIOR COLLEGE YISHUN JUNIOR COLLEGE
YISHUN JUNIOR COLLEGE YISHUN JUNIOR COLLEGE YISHUN JUNIOR COLLEGE YISHUN JUNIOR COLLEGE YISHUN JUNIOR COLLEGE
YISHUN JUNIOR COLLEGE YISHUN JUNIOR COLLEGE YISHUN JUNIOR COLLEGE YISHUN JUNIOR COLLEGE
YISHUN JUNIOR COLLEGE YISHUN JUNIOR COLLEGE YISHUN JUNIOR COLLEGE YISHUN JUNIOR COLLEGE
YISHUN JUNIOR COLLEGE YISHUN JUNIOR COLLEGE YISHUN JUNIOR COLLEGE YISHUN JUNIOR COLLEGE
YISHUN JUNIOR COLLEGE YISHUN JUNIOR COLLEGE YISHUN JUNIOR COLLEGE YISHUN JUNIOR COLLEGE
YISHUN JUNIOR COLLEGE YISHUN JUNIOR COLLEGE YISHUN JUNIOR COLLEGE YISHUN JUNIOR COLLEGE
YISHUN JUNIOR COLLEGE YISHUN JUNIOR COLLEGE YISHUN JUNIOR COLLEGE YISHUN JUNIOR COLLEGE
YISHUN JUNIOR COLLEGE YISHUN JUNIOR COLLEGE YISHUN JUNIOR COLLEGE YISHUN JUNIOR COLLEGE
YISHUN JUNIOR COLLEGE YISHUN JUNIOR COLLEGE YISHUN JUNIOR COLLEGE YISHUN JUNIOR COLLEGE
YISHUN JUNIOR COLLEGE YISHUN JUNIOR COLLEGE YISHUN JUNIOR COLLEGE YISHUN JUNIOR COLLEGE
YISHUN JUNIOR COLLEGE YISHUN JUNIOR COLLEGE YISHUN JUNIOR COLLEGE YISHUN JUNIOR COLLEGE

INSTRUCTIONS TO CANDIDATES

This insert contains all the Figures referred to in the questions.

This document consists of **7** printed pages.

Fig. 1 for Question 1

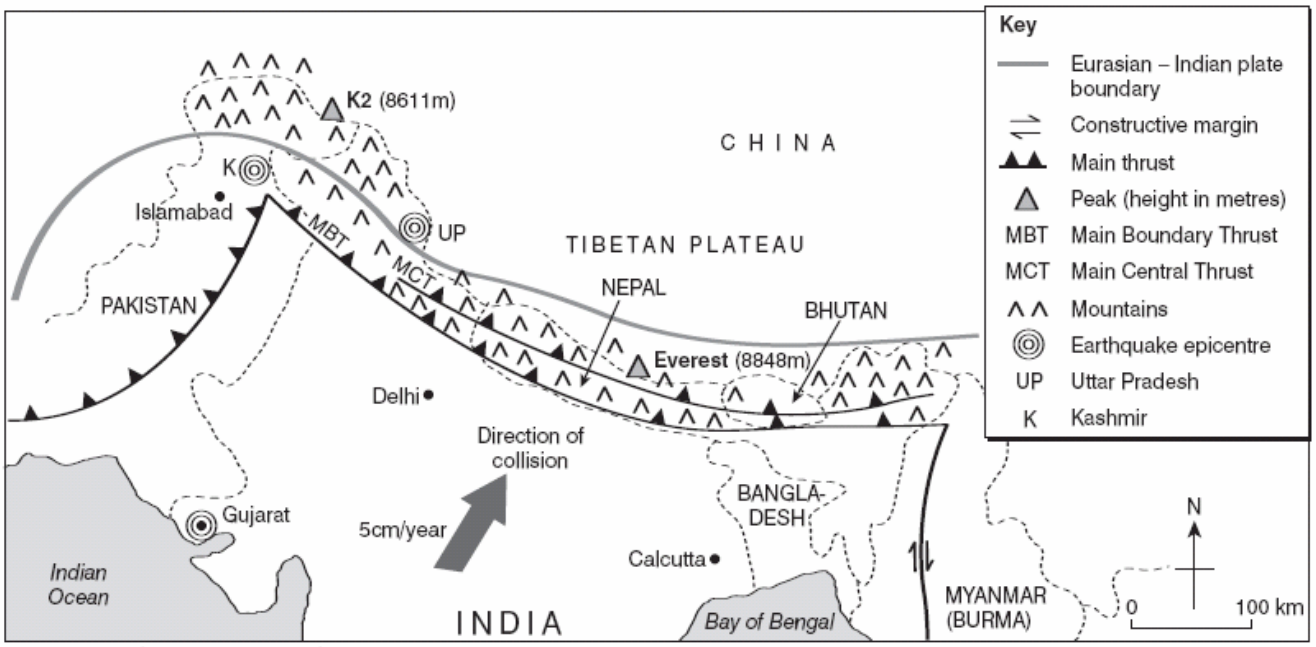

Location of the Himalayas

Source: compiled from 'Mountain Building': Block 4 : Open University 2001

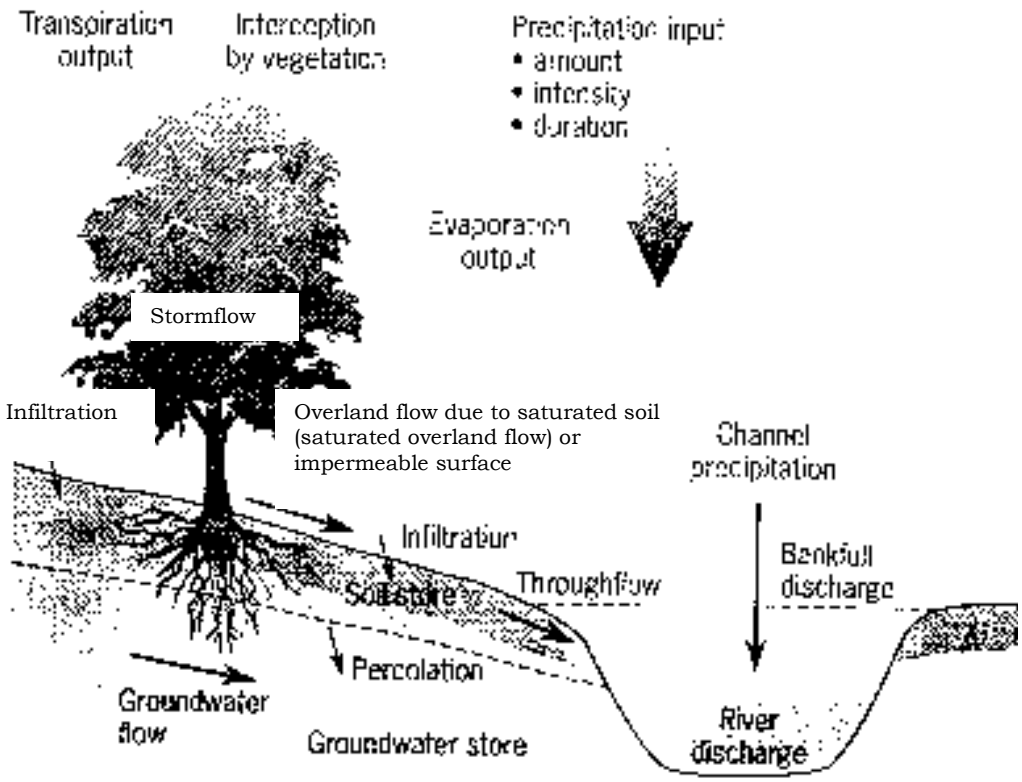

Fig. 2 for Question 2

Water stores and flows in a drainage basin

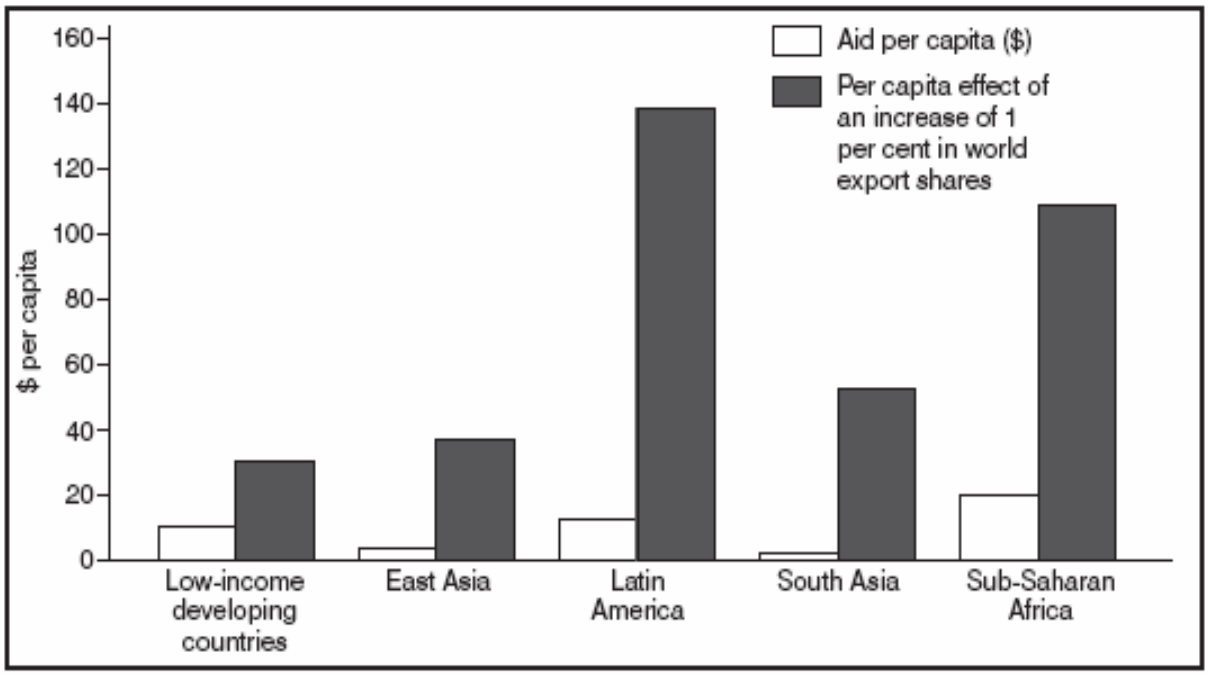

Fig. 3A for Question 3

Trade and aid – the impact on per capita income of a 1 per cent increase in world export market shares for selected regions

Source: Oxfam 'Make Trade Fair'

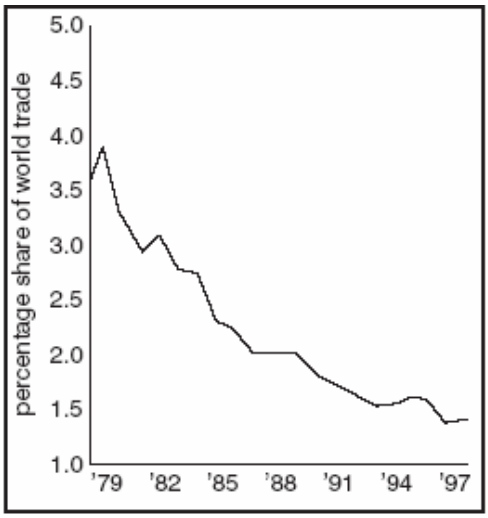

Fig. 3B for Question 3

Africa's share of world trade

Source: Oxfam 'Make Trade Fair'

Photograph A for Question 4

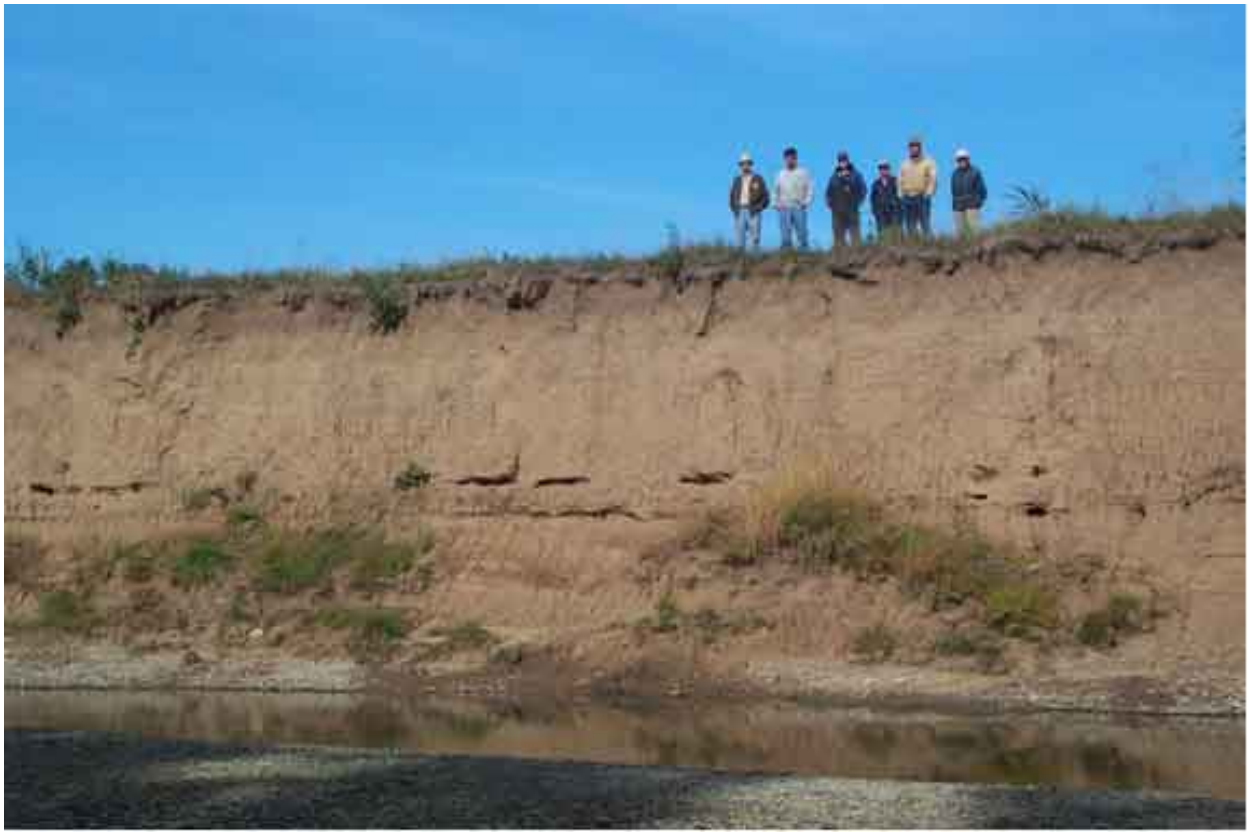

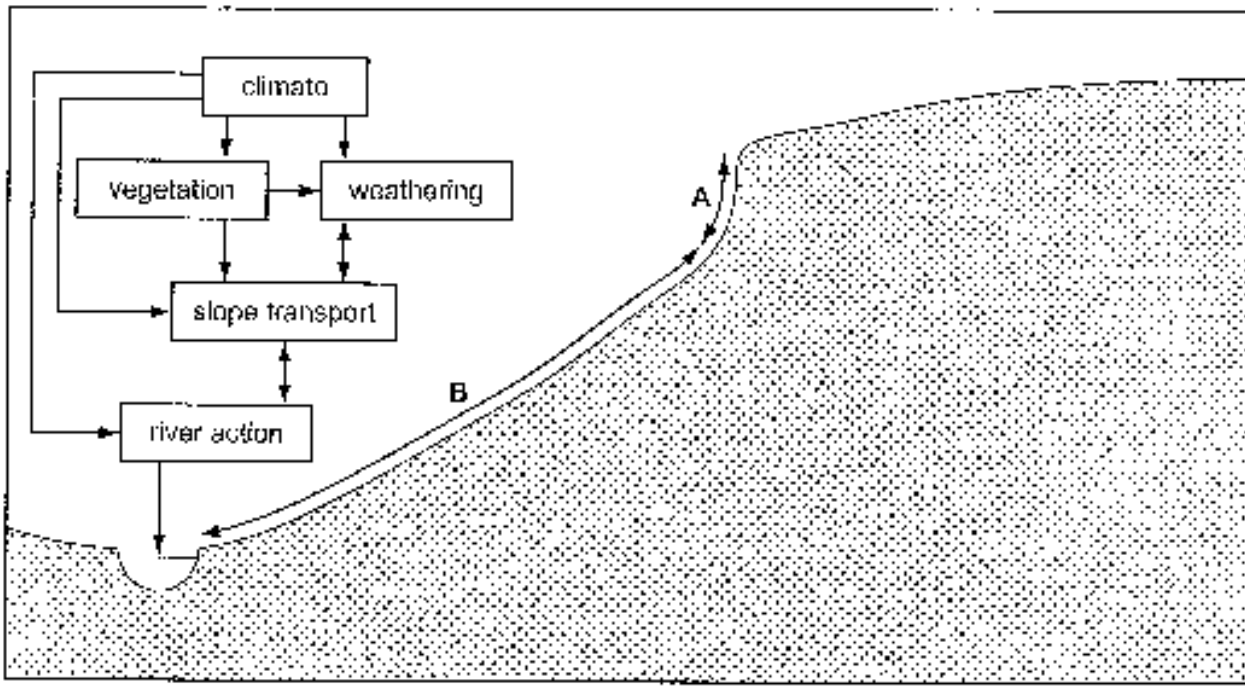

Fig. 4 for Question 4

Factors affecting processes operating on a slope

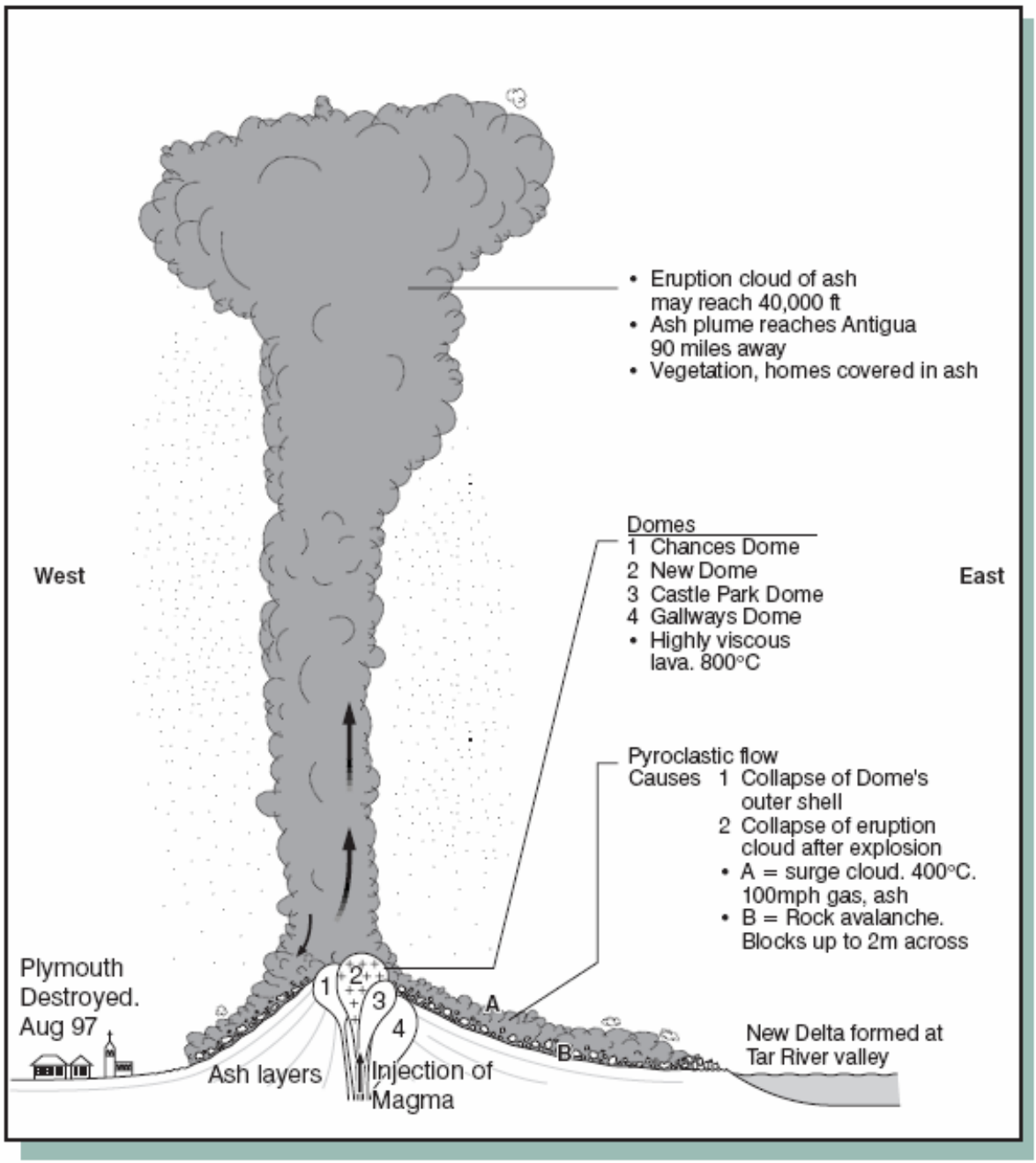

Fig. 5 for Question 5 EITHER (a)

Effects of the Soufriere Hills volcanic eruption in Montserrat