PIONEER JC

PRELIMINARY EXAMINATION 2013

GEOGRAPHY **9730/02**

Higher 2

INSERT 1 **3 hours**

READ THESE INSTRUCTIONS FIRST

This Insert contains all the Figures referred to in the questions

This document consists of **6** printed pages and **1** blank page.

Fig.1 for Question 1

Imports and Exports of North America

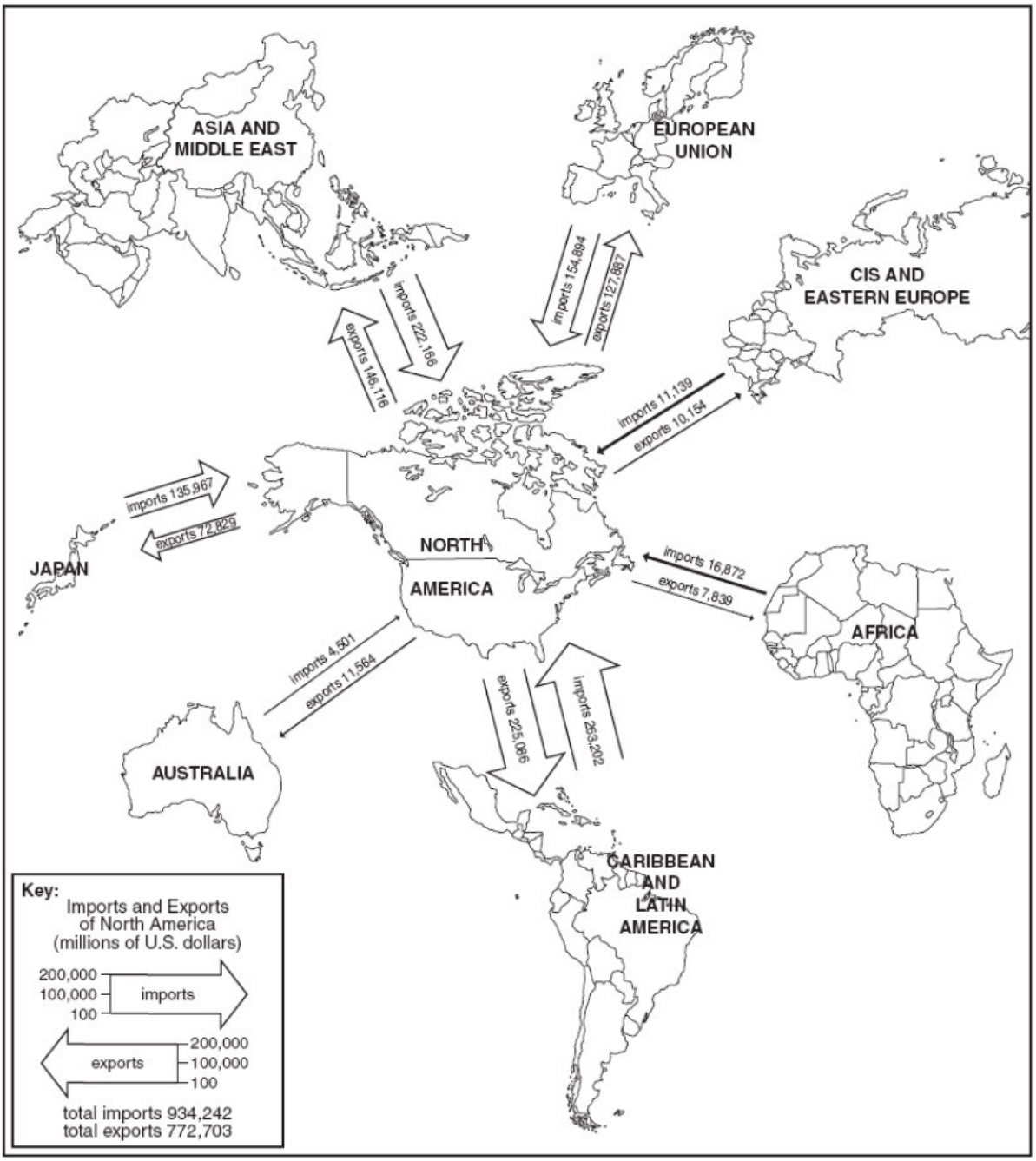

Fig. 2A for Question 2

Global Variations in number of elderly aged 60 or over, 2013

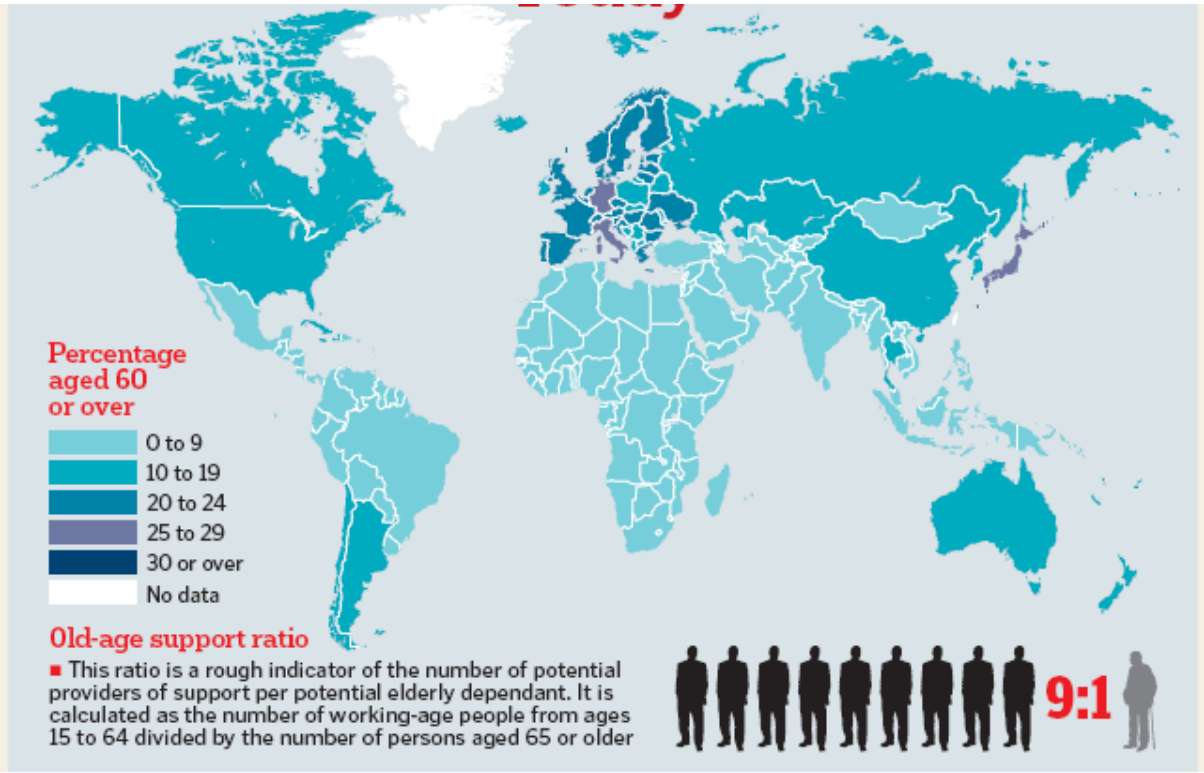

Fig. 2B for Question 2

Global Variations in number of elderly aged 60 or over, 2050

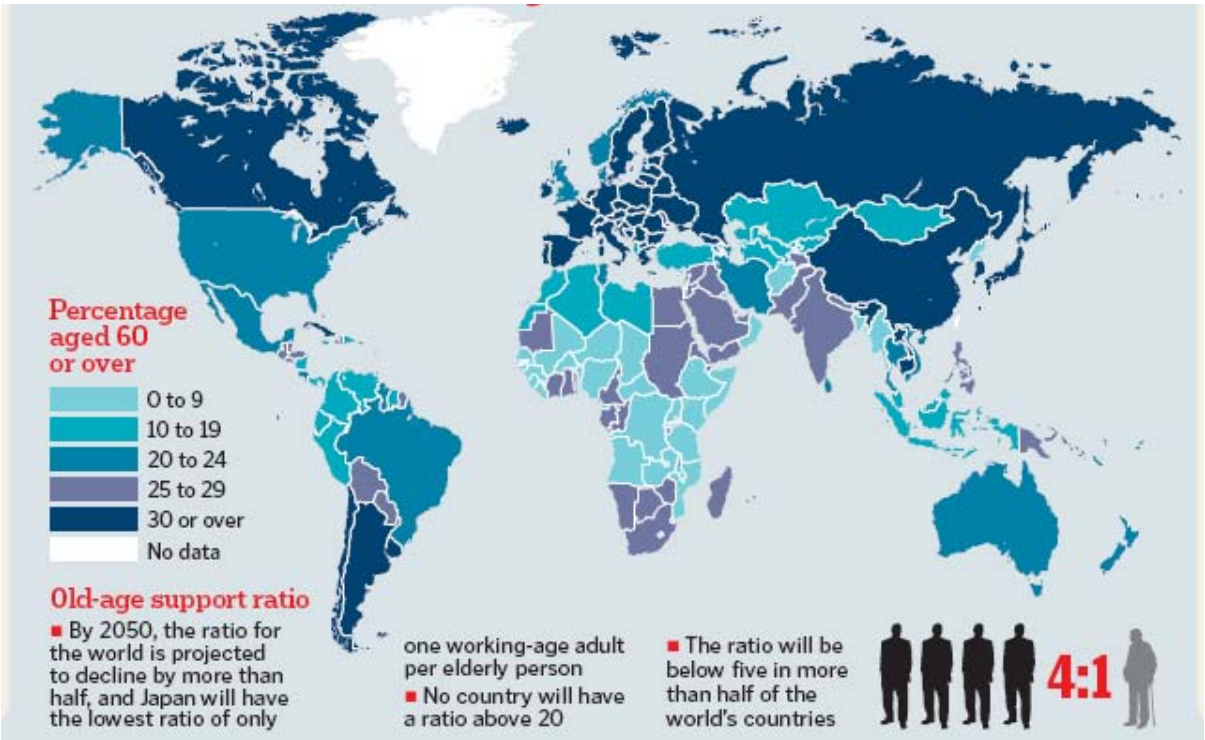

Fig. 3A for Question 3
Location of favelas in Brazil

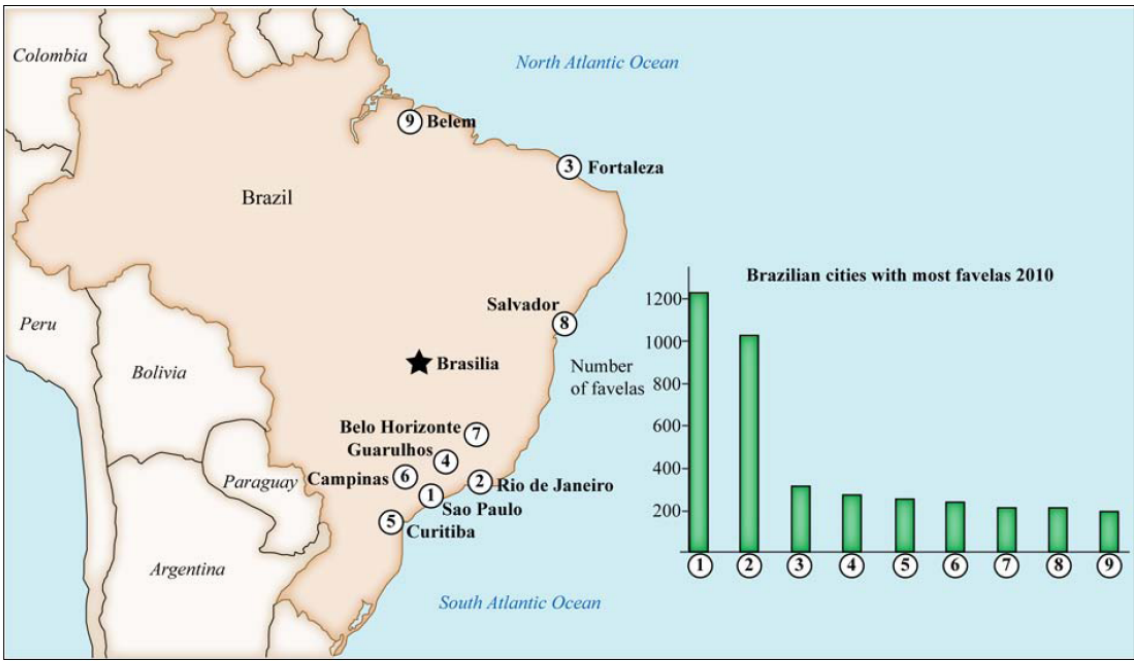

Fig. 3B for Question 3
Average profile of favelas in Brazil

Services in favelas		People in favelas
Access to sanitation	67.3%	Overall 11½ million Brazilians
Access to water	88.3%	around 35% in Rio
Access to electricity	95.7%	% non-whites 70%
Access to garbage collection	95.4%	Illiteracy over 10%

Fig. 3C for Question 3
Map showing favelas in Rio de Janerio

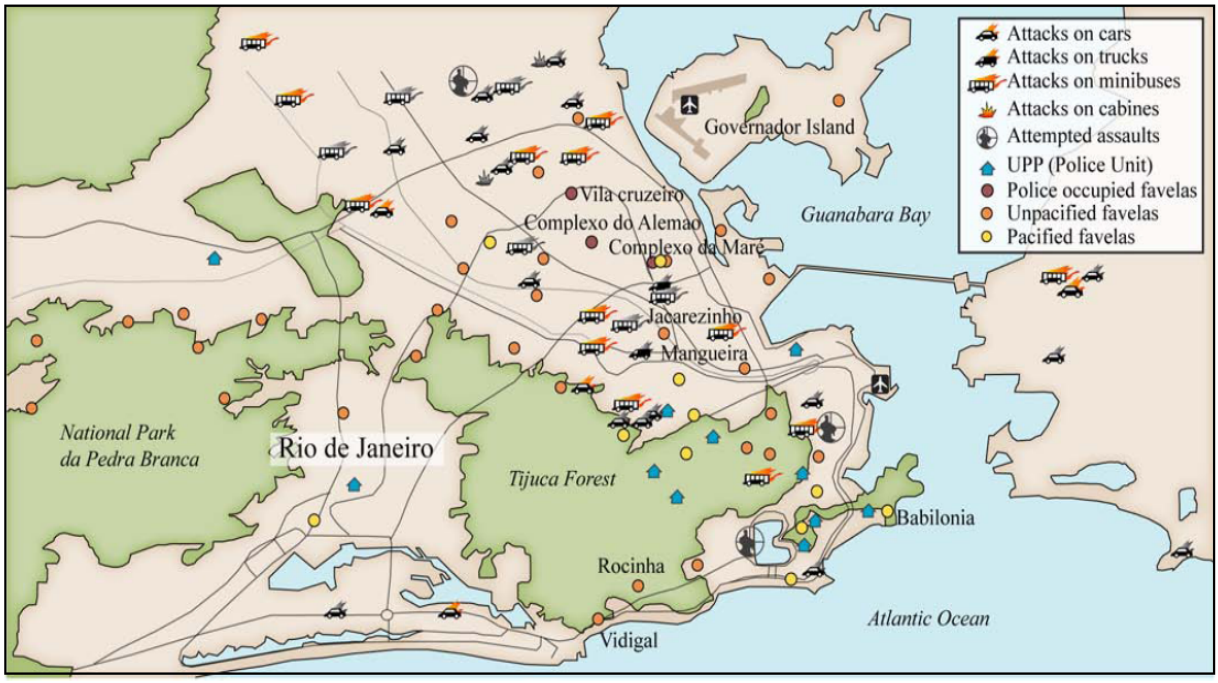

Fig. 4A for Question 4

Location of Milton Keynes

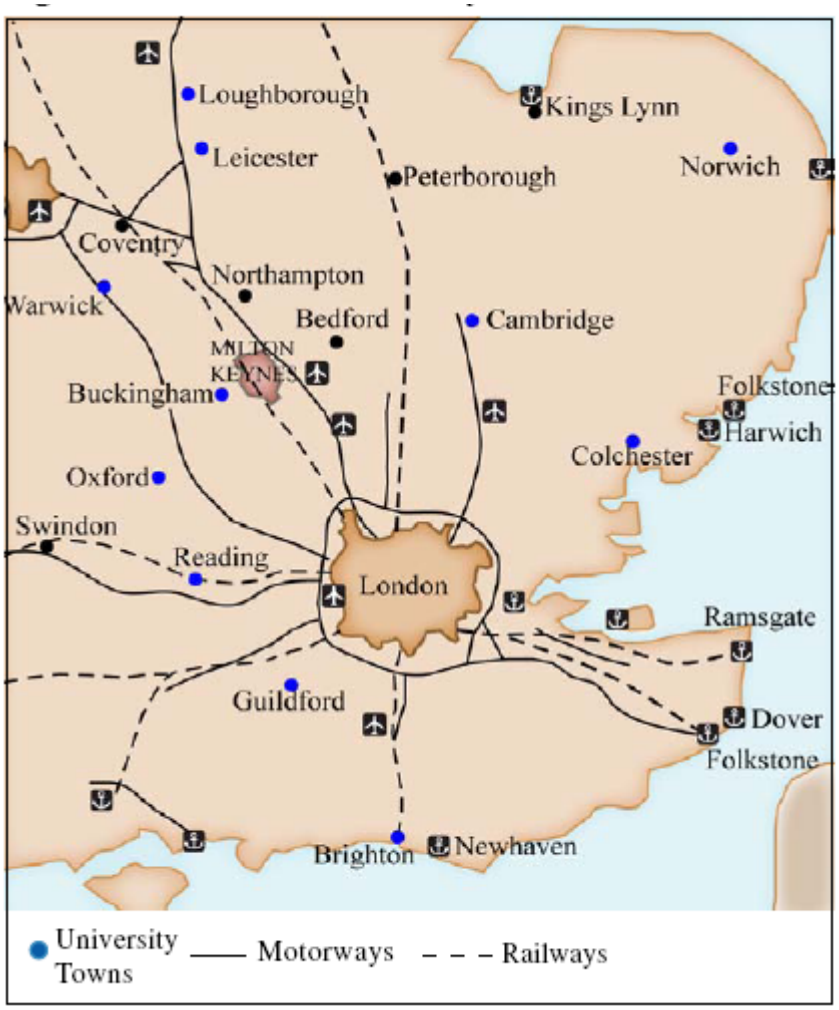

Fig. 4B for Question 4

Population Pyramid for Milton Keynes in comparison to England and Wales

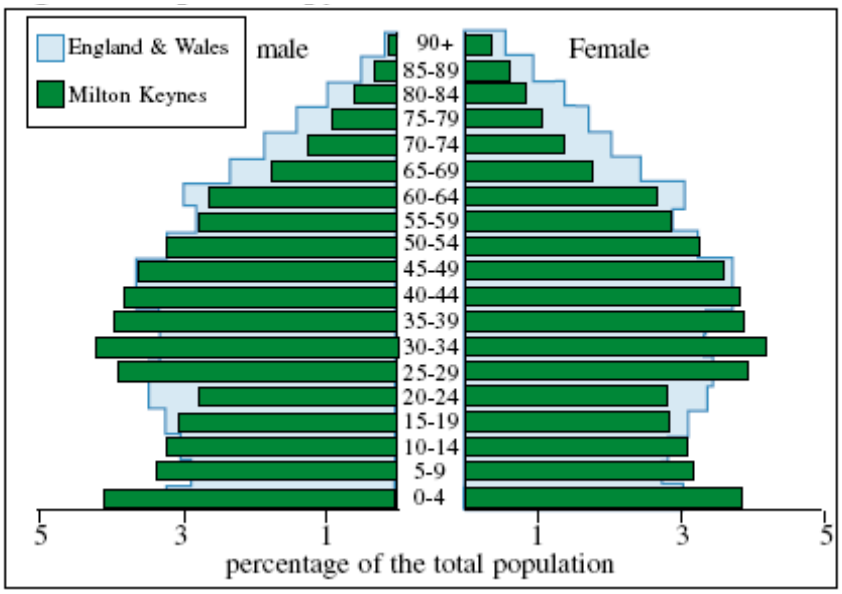

BLANK