Name	Reg. No	Class

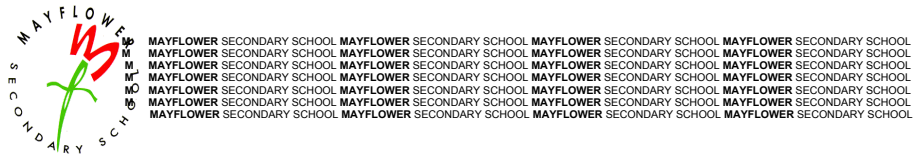

4E

HUMANITIES **2260/02**

Paper 2 Geography

INSERT

1 HOUR 45 MINUTES

READ THESE INSTRUCTIONS FIRST

This Insert contains additional resources referred to in the questions.

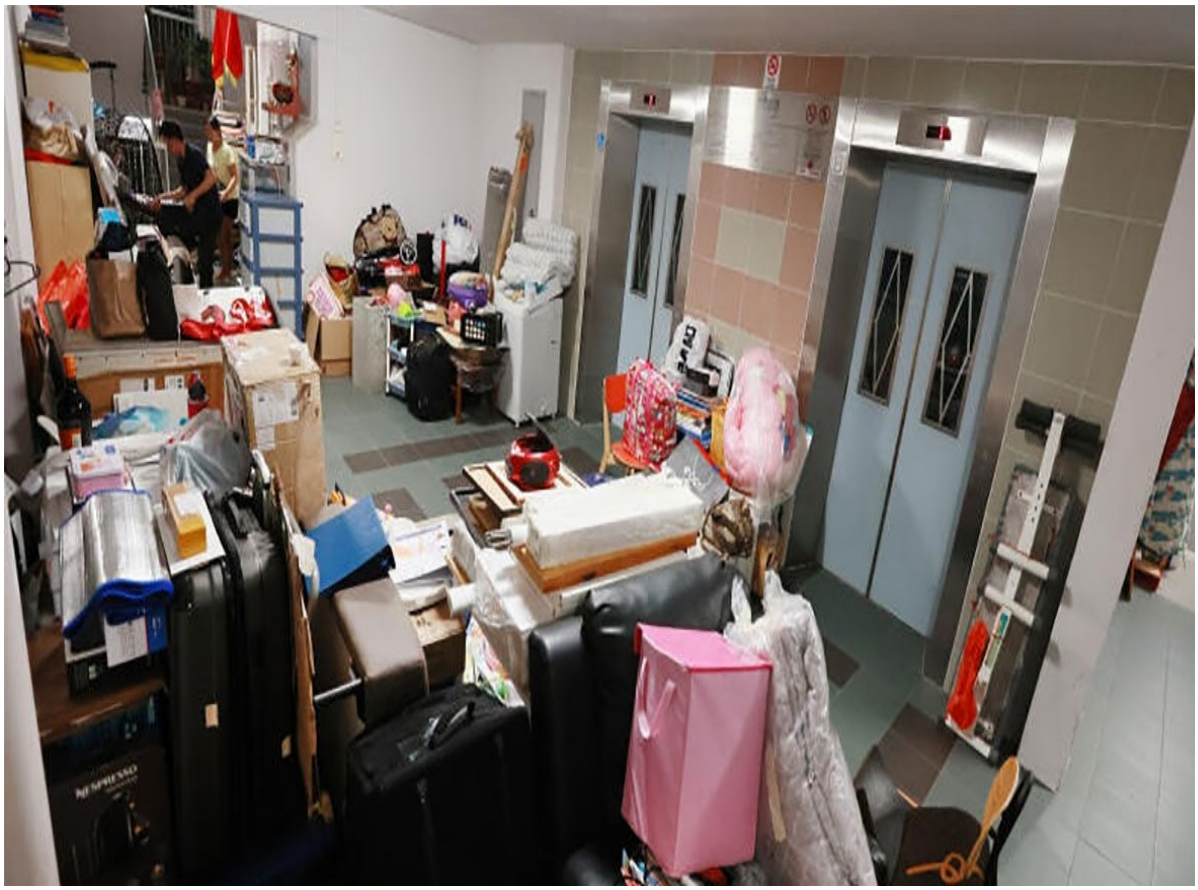

Fig.1.1 for Question 1.

A pile of objects stacked along a Housing Development Board (HDB) lift landing.

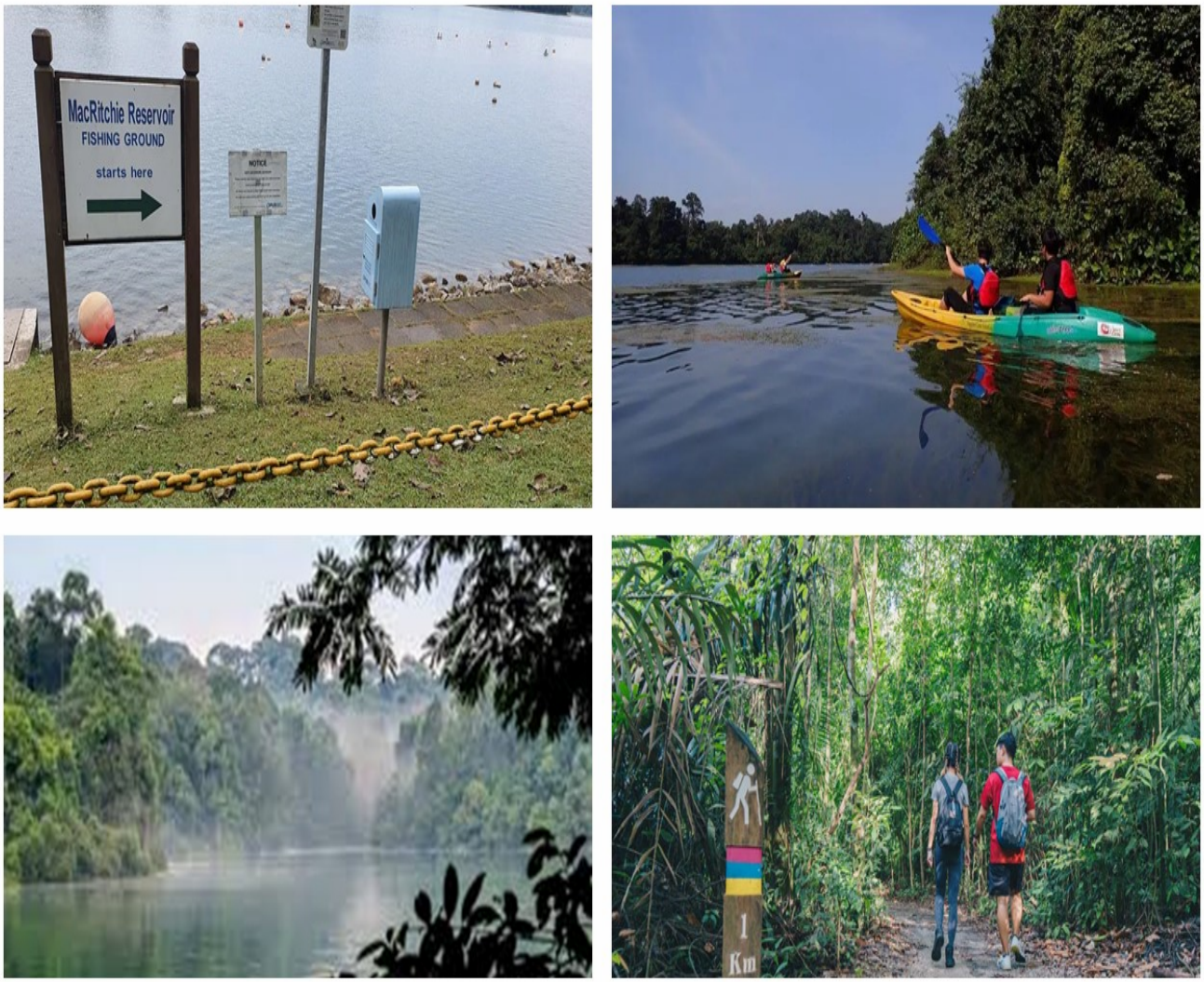

Fig.1.2 for Question 1.

Activities To Do in MacRitchie Reservoir Park.

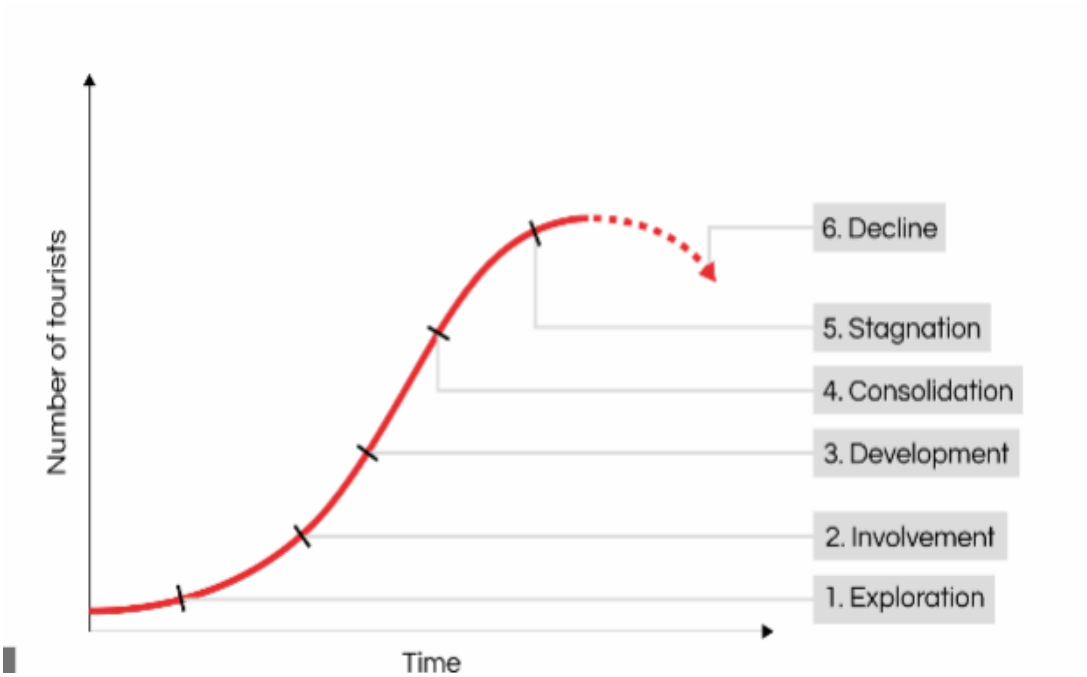

Fig.2.2 for Question 2.

Stages of Tourism Development.

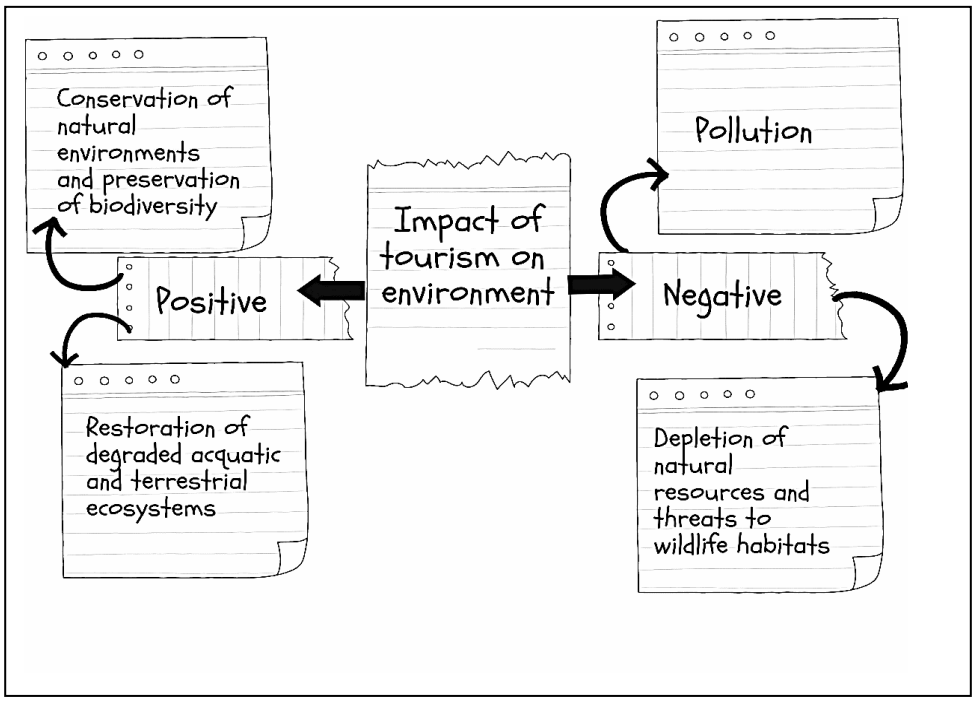

Fig.2.3 for Question 2.

Impacts of tourism on the environment.

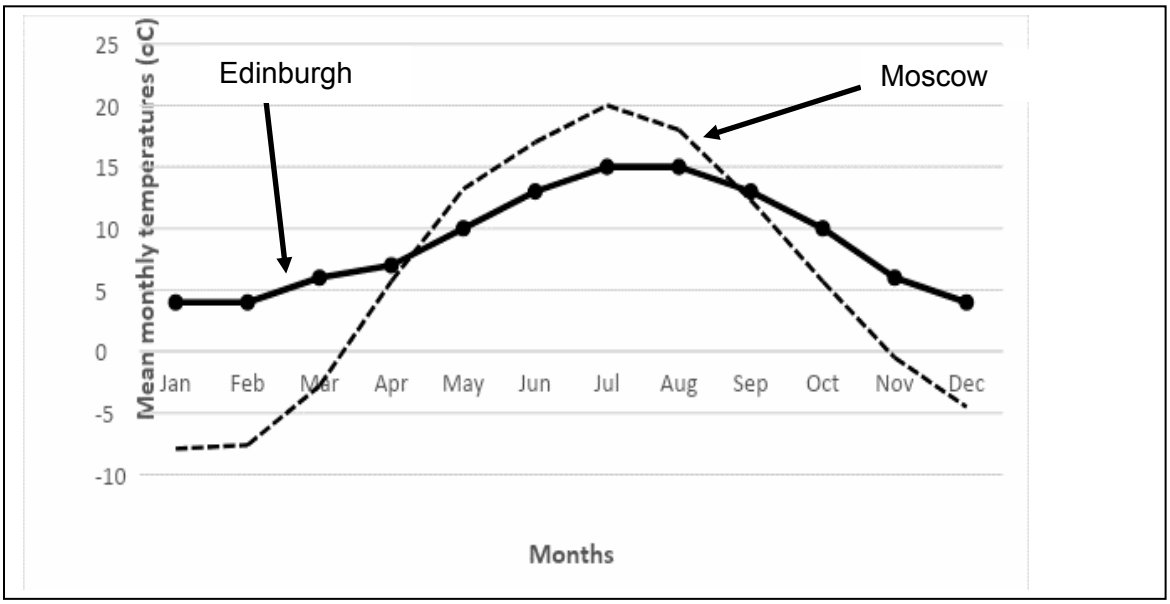

Fig. 3.2 for Question 3.

Mean monthly temperature of two cities.

Fig. 3.3 for Question 3.

Location of Edinburgh, UK and Moscow, Russia.

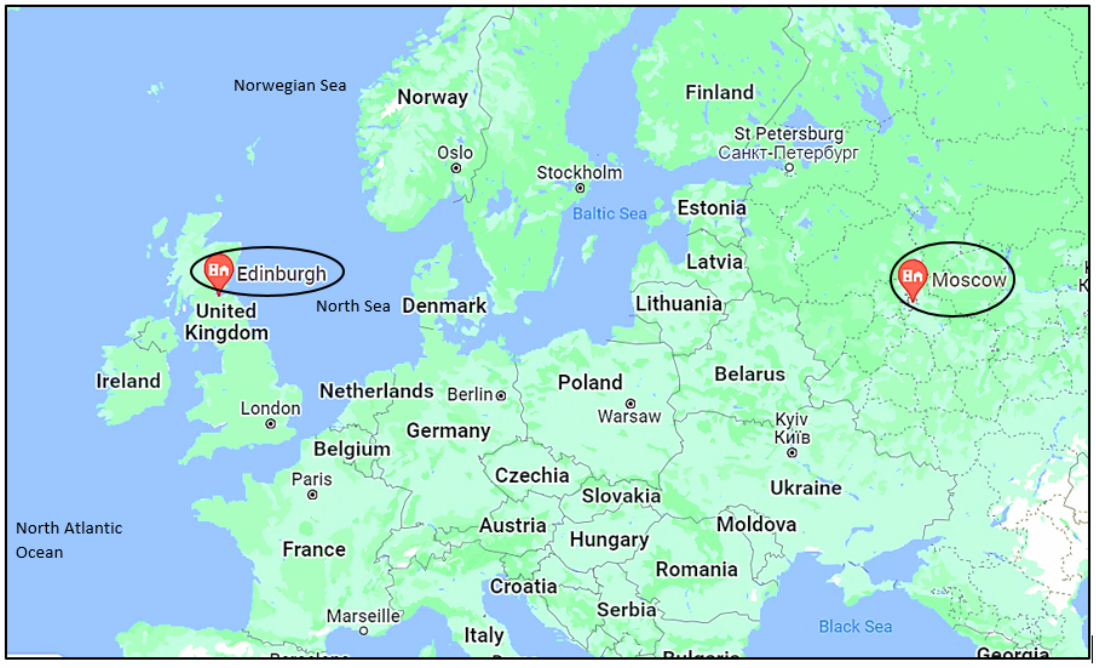

Fig. 3.4 for Question 3.

An impact on climate change.

Coral bleaching in Singapore has worsened amid high sea-surface temperatures, with about 40 per cent of reefs in the shallow waters of the Southern Islands appearing weak and white.

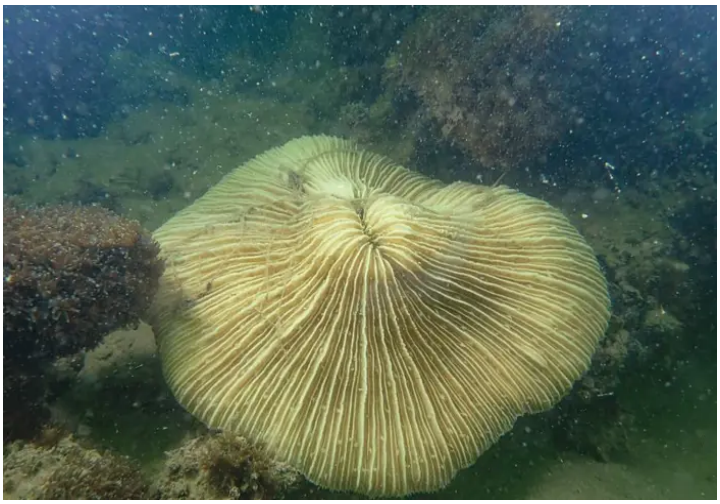

Fig. 3.5 for Question 3.

The greenhouse gas emissions by sector in Australia.

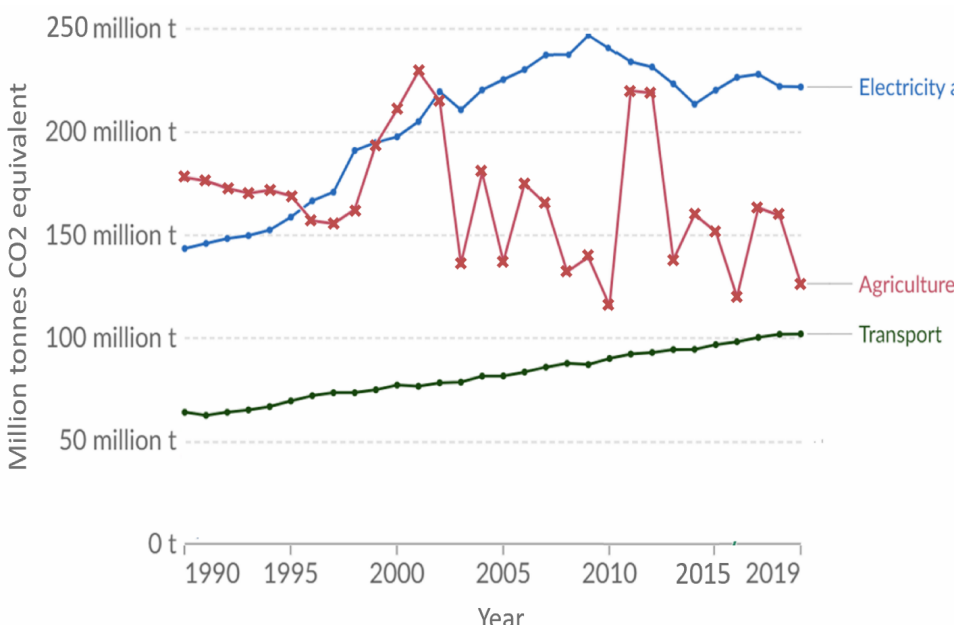

End of Insert