NANYANG JUNIOR COLLEGE

Preliminary Examination

H2 GEOGRAPHY 9730/01

Physical Geography 10 September 2008

INSERT

3 hours

READ THESE INSTRUCTIONS FIRST

This Insert contains the Photograph and the Figures referred to in the questions.

This document consists of 4 printed pages.

[Turn over

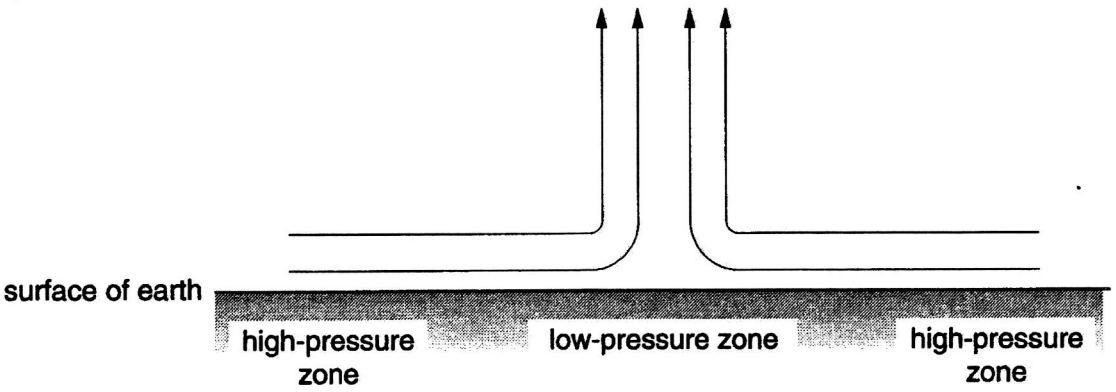

Fig. 1A for Question 2

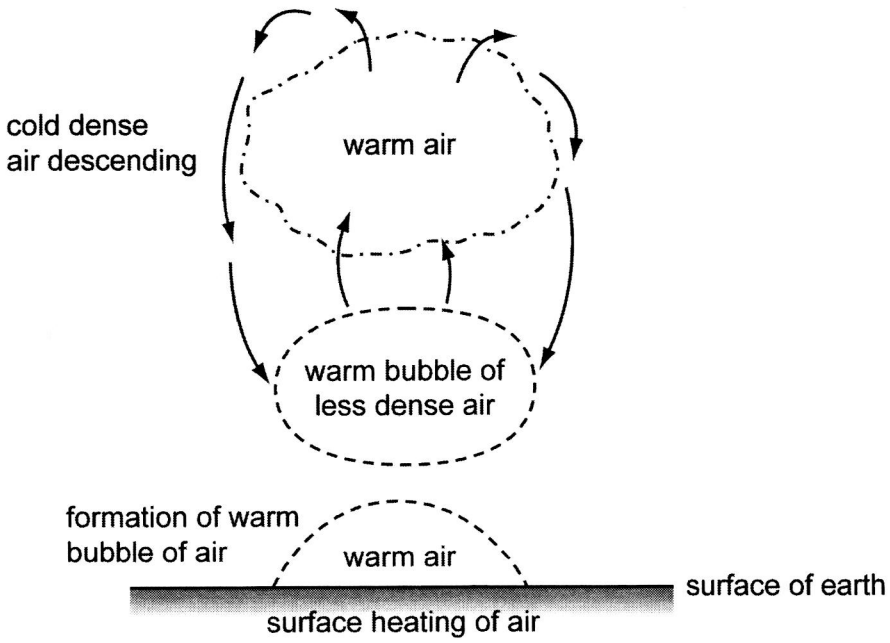

Fig. 1B for Question 2

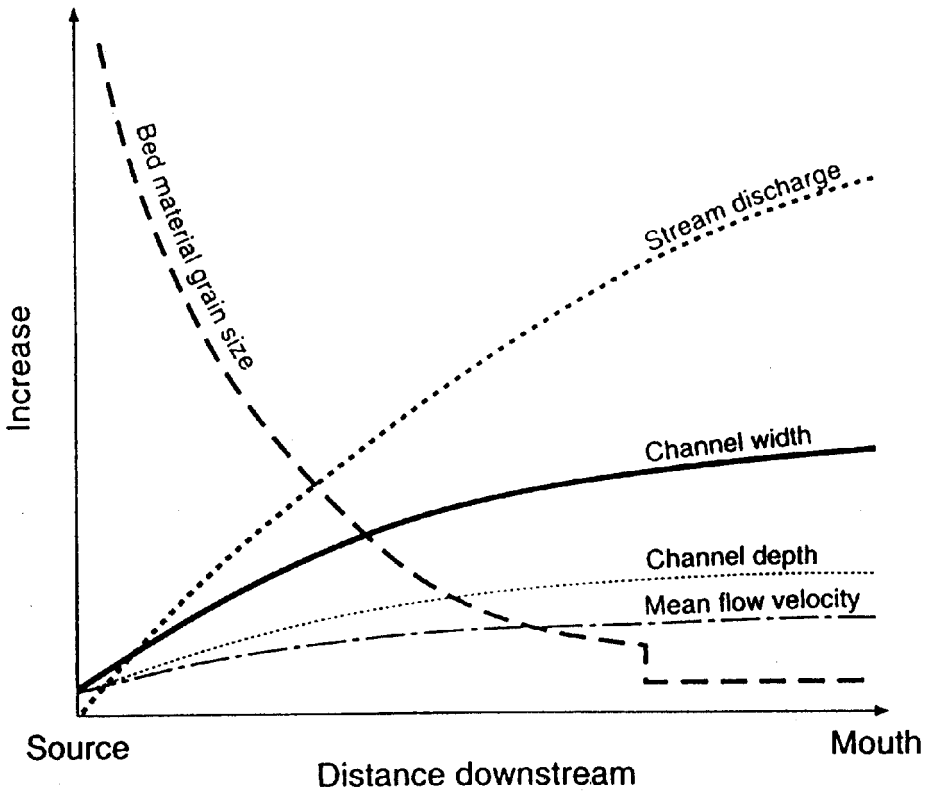

Fig. 2 for Question 3

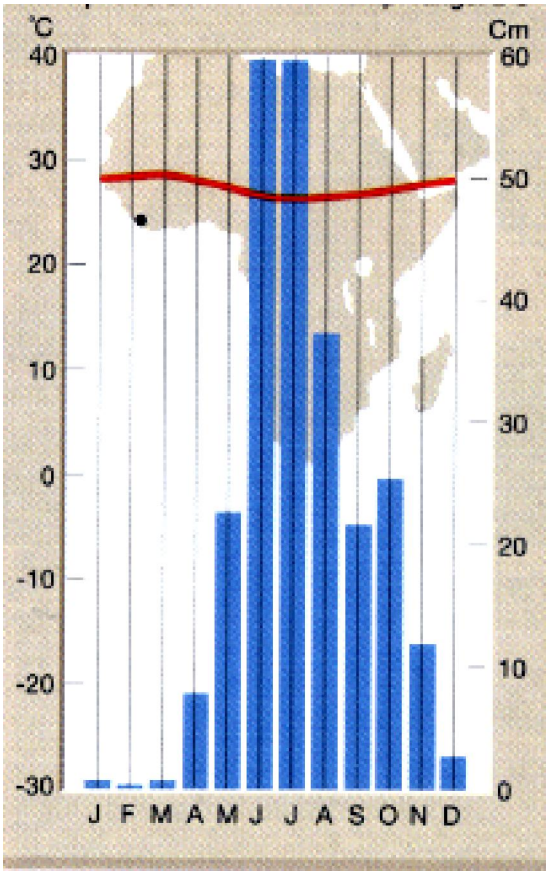

Fig. 3 for Question 4

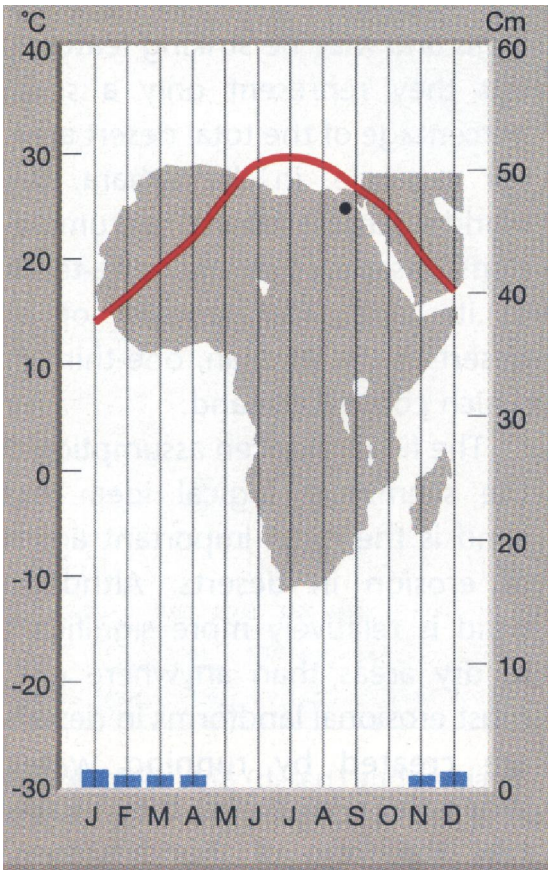

(X)

Monrovia, Liberia (6°N 10°W)
Tropical Monsoon

(Y)

Cairo, Egypt (31°N 31°E)
Sub-tropical Desert