Question 1

1 Stand

2 Boss

3 Clamp

4 Nail

5 A pair of clips

6 A pair of scissors

7 Wooden rod

8 One full sheet of graph paper labelled **PP1**

9 One strip of paper labelled **PP2**

10 One strip of paper labelled **PP3**

11 One strip of paper labelled **PP4**

12 30 cm ruler

13 Stop-watch

14 Micrometer Screw Gauge (shared)

Question 2

1 Wire mounted on a metre ruler

2 Wire mounted on a half-metre ruler

3 Resistor

4 Switch

5 Four connecting leads

6 0 – 200 mA multimeter

7 0 – 2000 mV multimeter

8 1.5 V dry cell in a holder

Question 3

1 One sealed bottle of water which is almost fully filled (labelled **A**)

2 One sealed bottle of water which is filled to about quarter-full (labelled **B**)

3 Vernier callipers

4 Half-metre rule

5 Protractor

PP1

PP2

PP2

PP3

PP3

PP4

PP4